NOME:_____

PROFESSORA:_____ DATA:_____

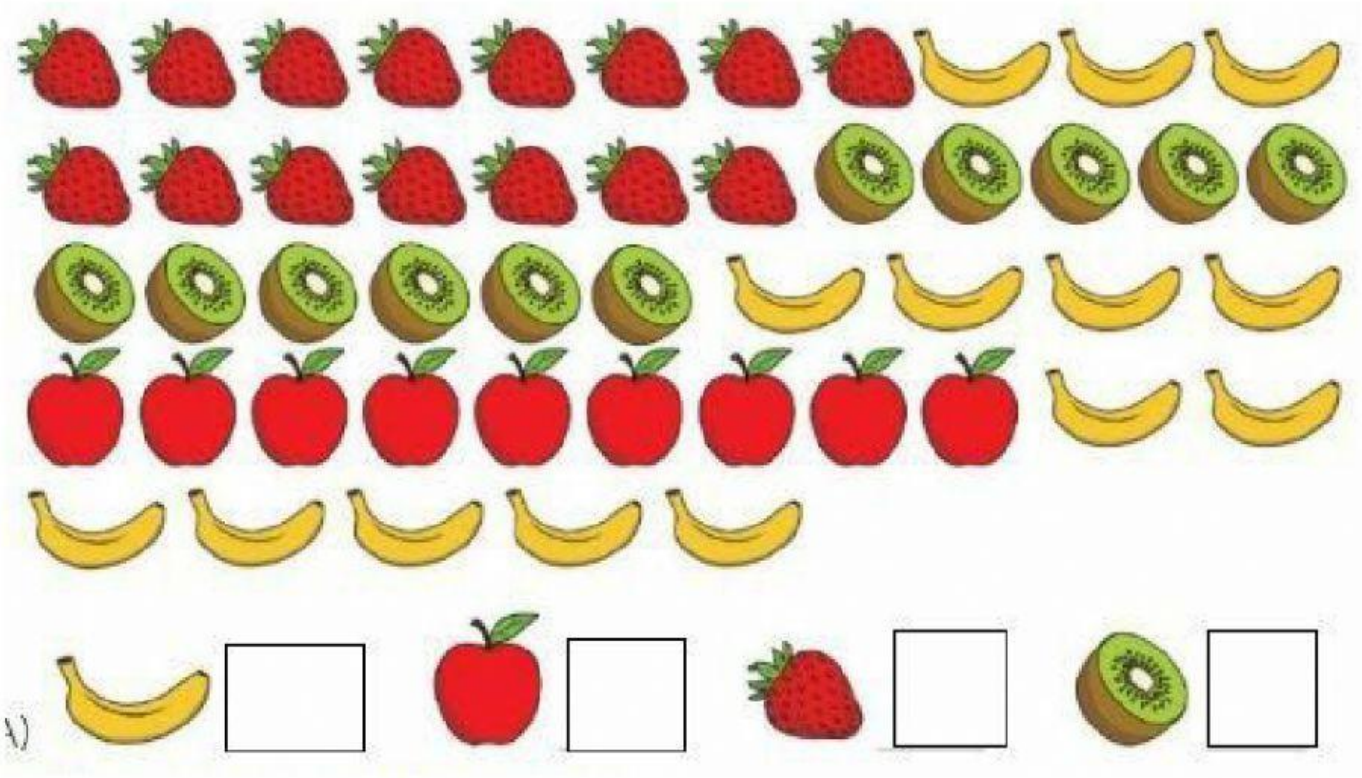

CONTE QUANTAS FRUTAS HÁ DE CADA, ESCREVA OS NUMERAIS NOS QUADRADOS INDICADOS:

ARRASTE OS NOMES DAS FRUTAS PARA RESPONDER:

- QUAL A FRUTA QUE TEM MAIOR QUANTIDADE: _____
- QUAL A FRUTA QUE TEM MENOR QUANTIDADE: _____

MORANGO | MAÇÃ | BANANA | KIWI

VAMOS FAZER AS SOMAS DOS TOMATES:

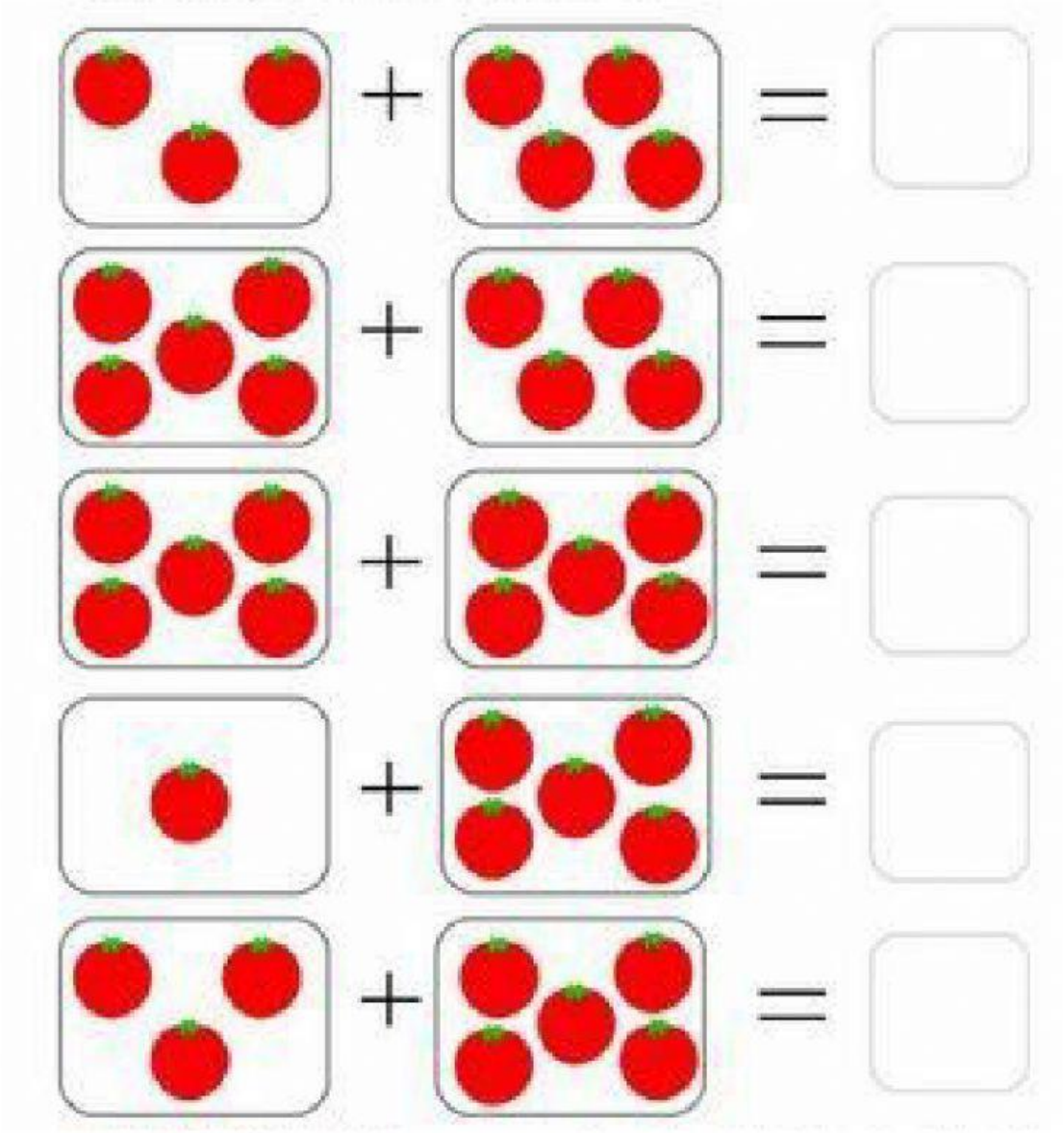

RESOLVA AS CONTAS DE ACORDO COM O PEDIDO:

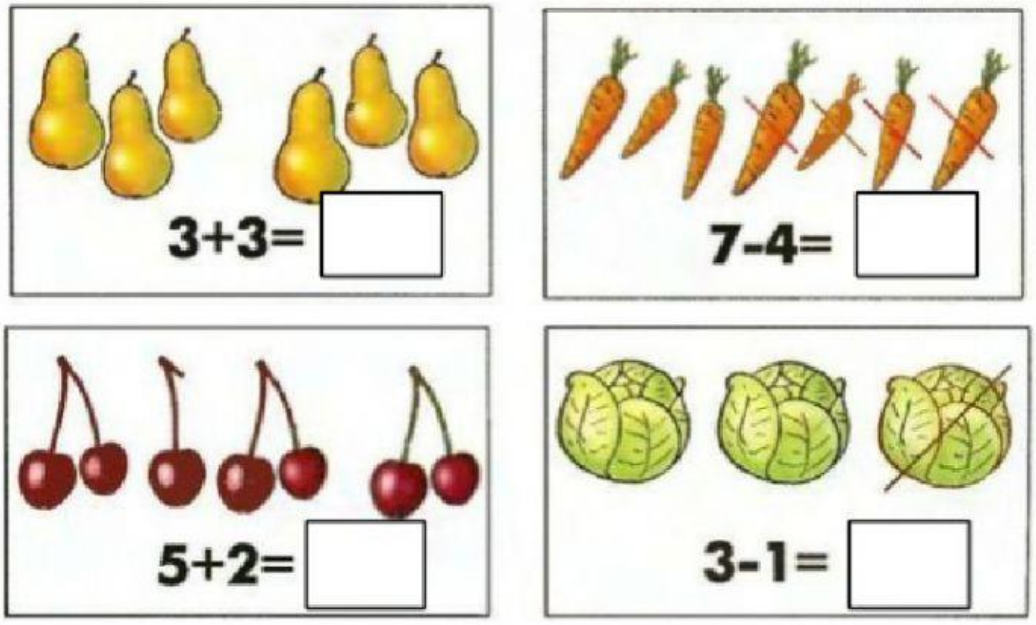