FICHA INTERACTIVA DE MATEMÁTICA.

¿CUÁNTAS DECENAS HAY EN CADA CASO?

1-

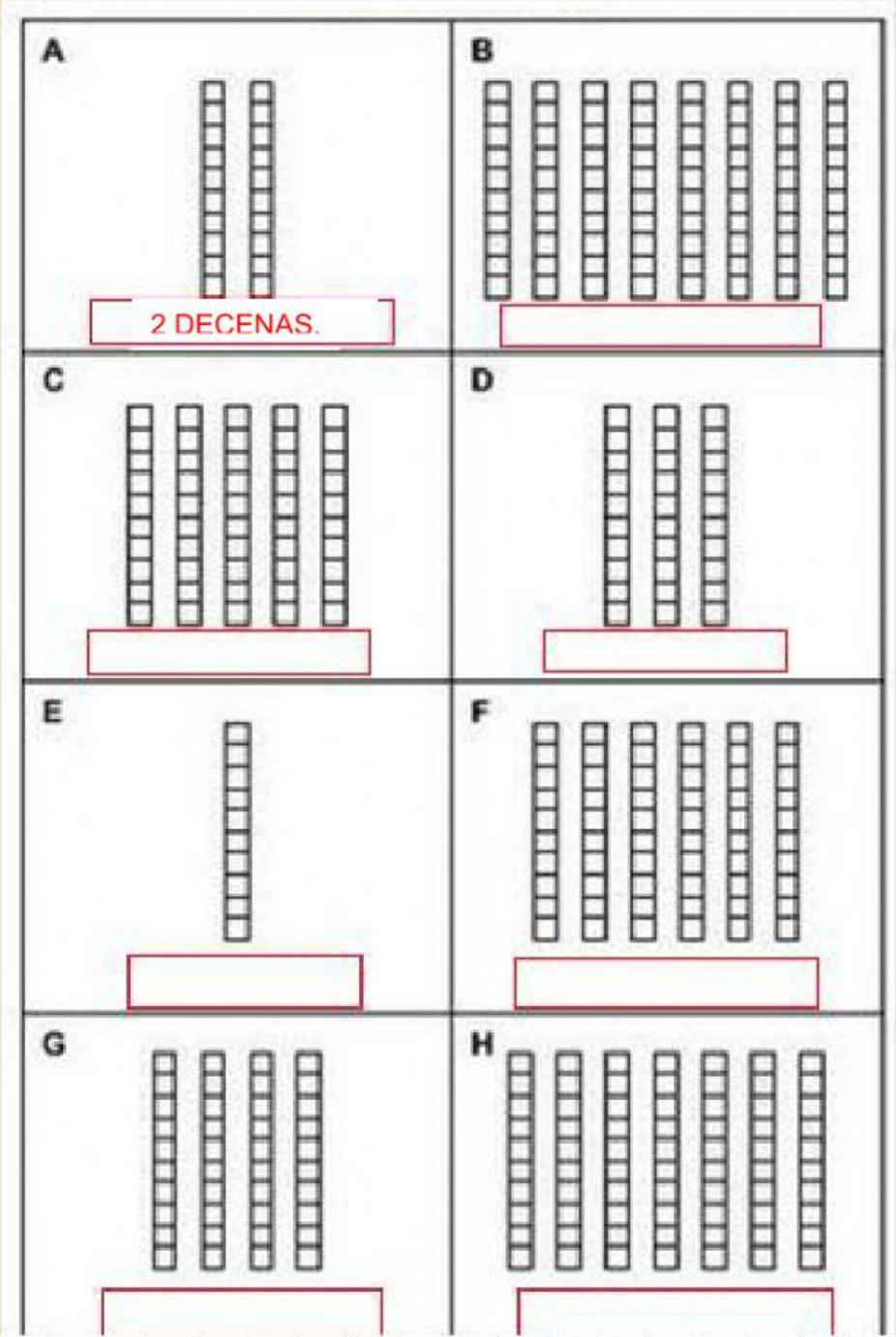

OBSERVA Y CUENTA CUÁNTAS DECENAS HAY EN CADA CASO. ESCRÍBELO CON EL TECLADO.