Soccer Maths

How many soccer balls are there in each question below.

1. 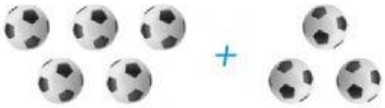 + = ___

___ + ___ = ___

2. 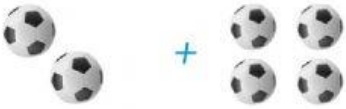 + = ___

___ + ___ = ___

3. 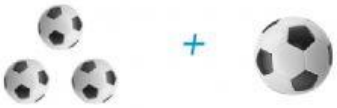 + = ___

___ + ___ = ___

4. 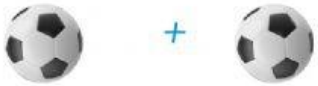 + = ___

___ + ___ = ___

5. 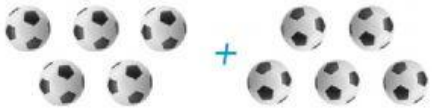 + = ___

___ + ___ = ___

6. 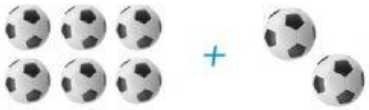 + = ___

___ + ___ = ___

7. 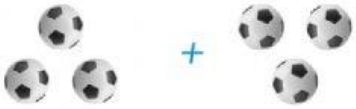 + = ___

___ + ___ = ___

8. 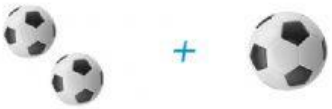 + = ___

___ + ___ = ___

9. 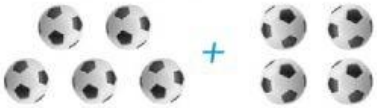 + = ___

___ + ___ = ___

10. 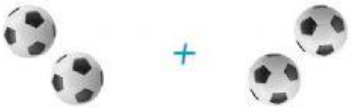 + = ___

___ + ___ = ___

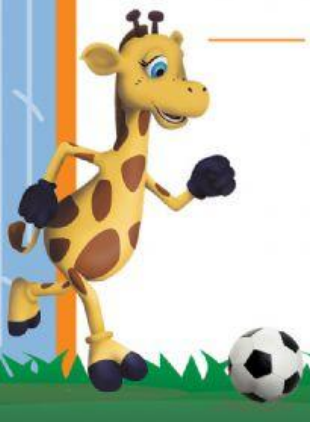

ACMNA014 / MA1-5NA - Uses a range of strategies to count collections involving one digit numbers.