What time is it?

Match the digital clock time to the analog clock time

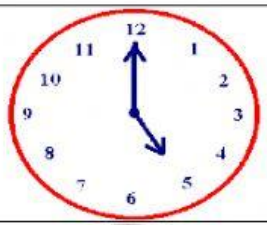	5:00	7:00	10:00
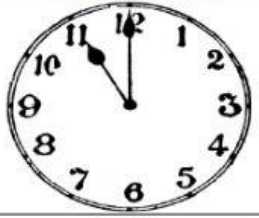	6:00	8:00	11:00
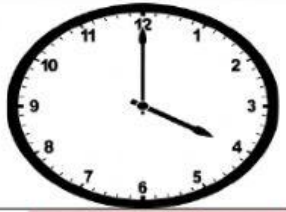	4:00	3:00	1:00
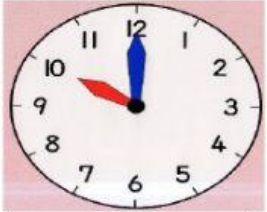	9:00	10:00	5:00
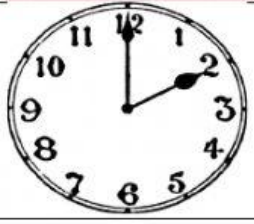	12:00	1:00	2:00