FRACCIONES

Escribe la fracción que corresponda:

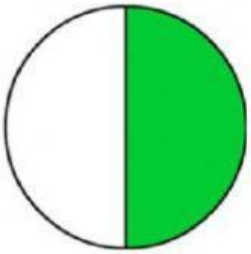

$\frac{1}{2}$

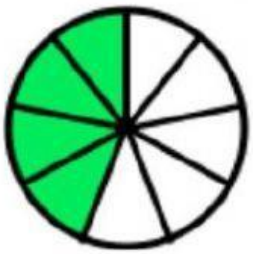

_____

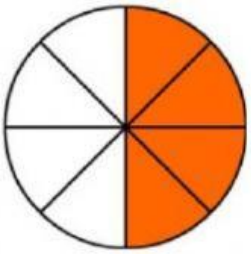

_____

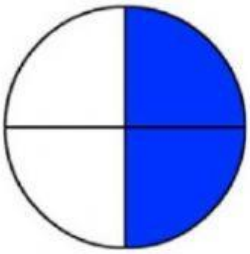

_____

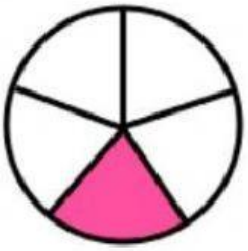

_____

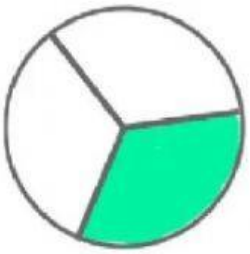

_____

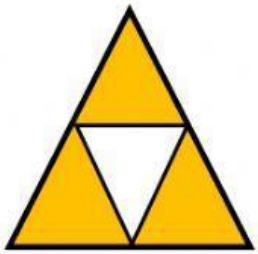

_____

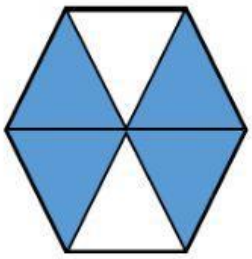

_____

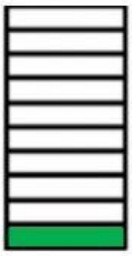

_____

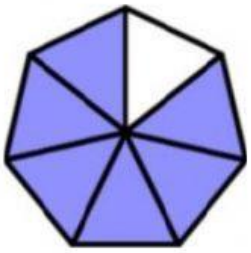

_____