Tables and Data

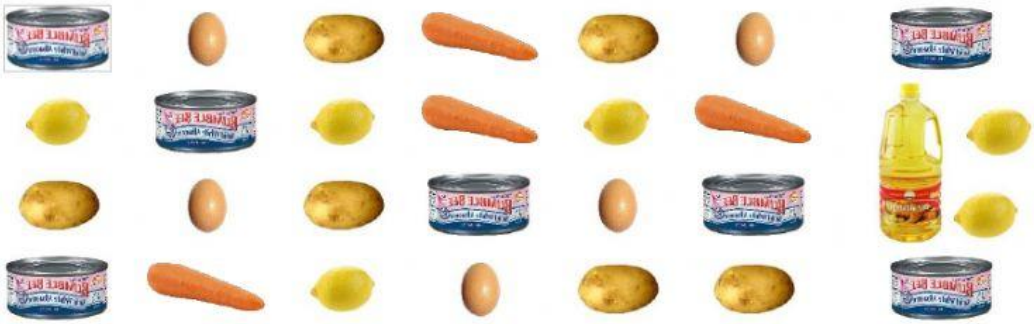

Osmar's mom is organizing her kitchen and needs to know how many of each product she has. Let's help her to put the data in the table.

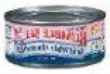	
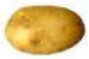	
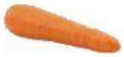	
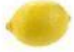	
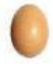	
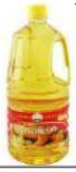	

1. **What product is there more of?** 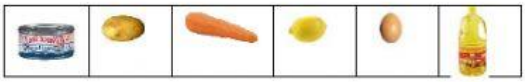
2. **What product is there less of?** 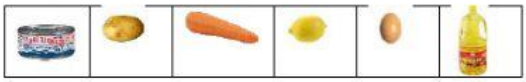
3. **How many products are there in all?** ☐