Equal Groups **Name: _____**

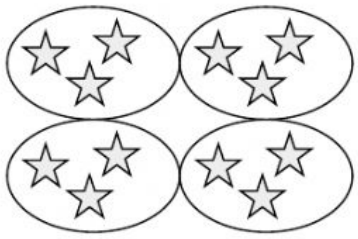

How many circles?	How many stars in each circle?
4	3
How many stars altogether? 4x3=12	

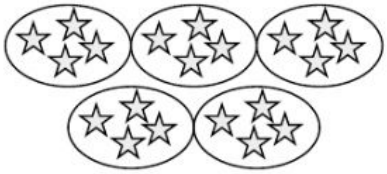

How many circles?	How many stars in each circle?
How many stars altogether?	

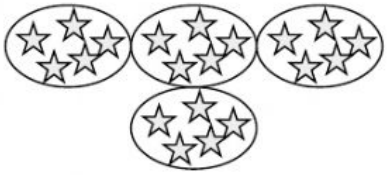

How many circles?	How many stars in each circle?
How many stars altogether?	

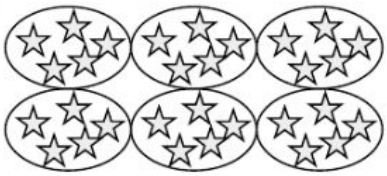

How many circles?	How many stars in each circle?
How many stars altogether?	

LIVEWORKSHEETS