Magnetic and Non-Magnetic

According to the object choose the correct face.

Object	Magnetic	Non-Magnetic
paper clip		
building brick		
ruler		
coin		
nail		
scissors		

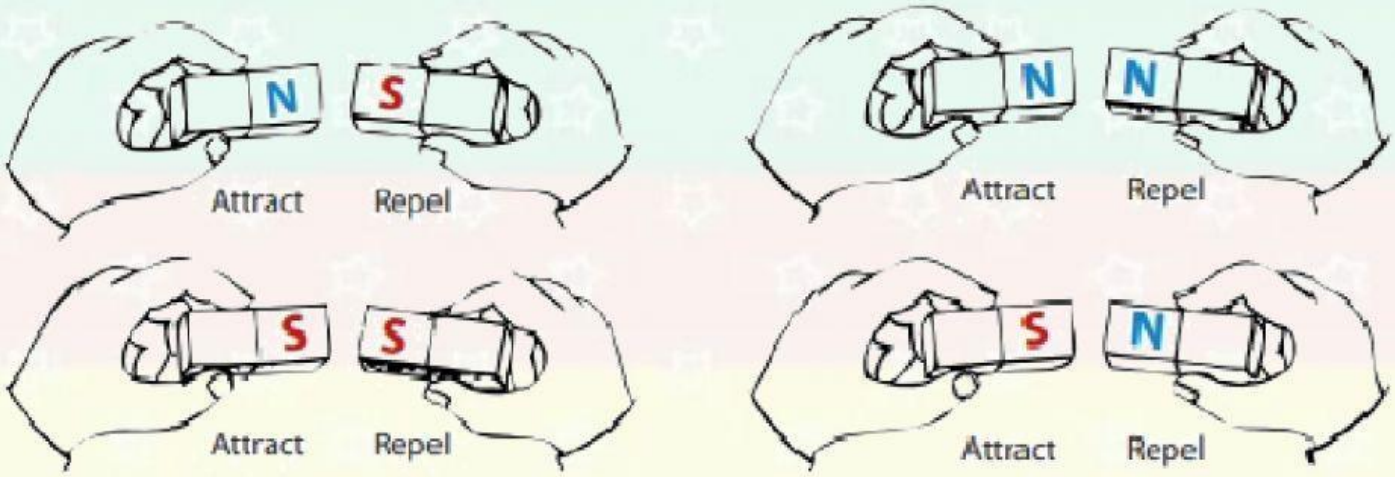

Look at each pair of magnets and select the correct answer.