Flat Shapes

How many sides and corners does each shape have?

Count the number of sides and the number of corners each shape has. Write it next to each shape.

Shape	No. of Sides	No. of Corners
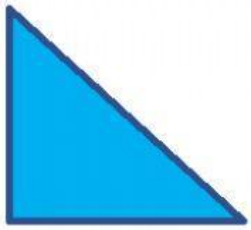 Triangle		
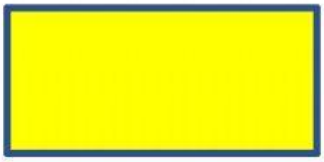 rectangle		
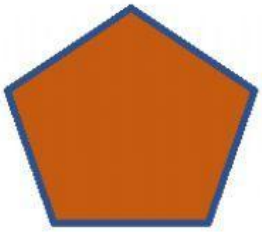 Pentagon		
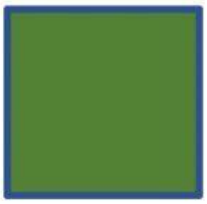 square		
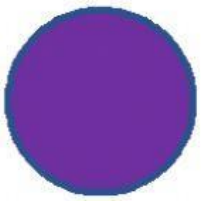 circle		