PAKISTAN INTERNATIONAL SCHOOL JEDDAH – (English Section)
First Term 2020 – 2021

| Subject | Type of Sheet | |
|---|---|---|
| Mathematics | Enrichment Sheet | |
| Name: | Y 2 - | Date: |

## Q1.

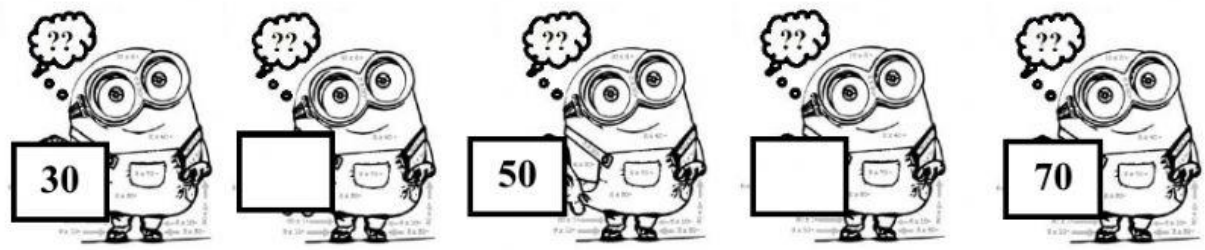

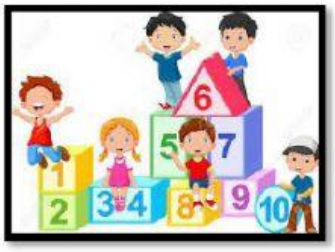

Count on in 10s and write the missing numbers.

## Q2.

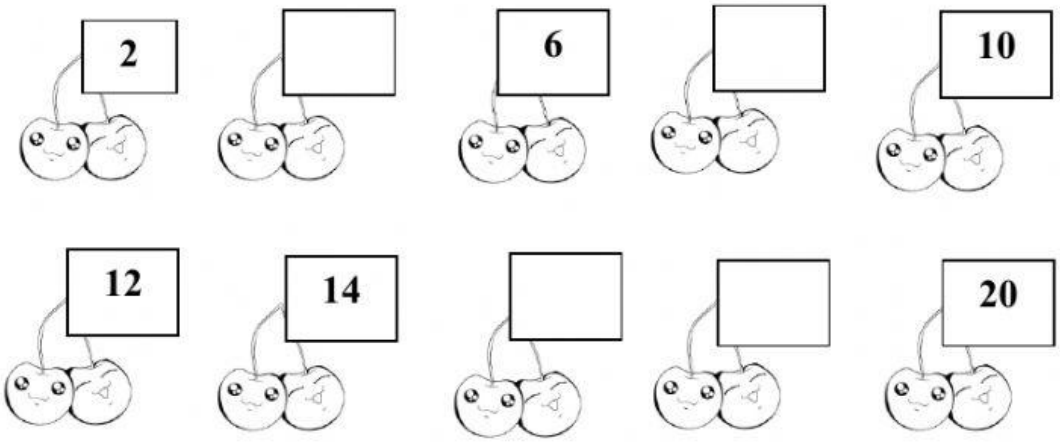

Count on in 2s to fill in the numbers.

**Q1. Find 1 more, 1 less and 10 more, 10 less.**

**a.**

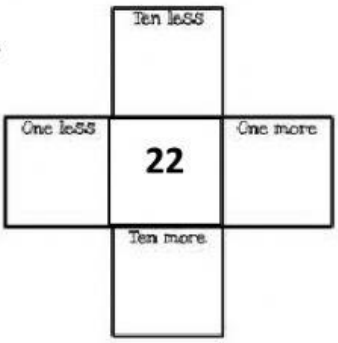


**b.**

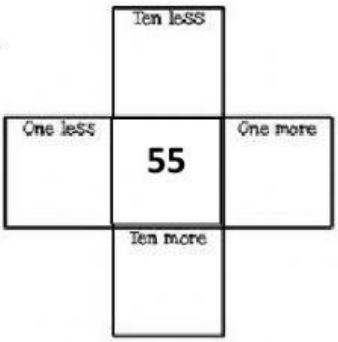


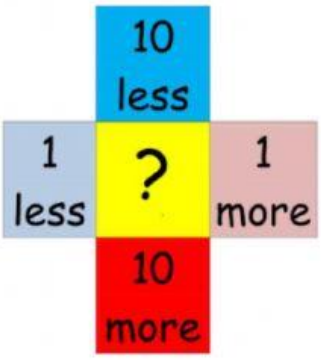


**c.**

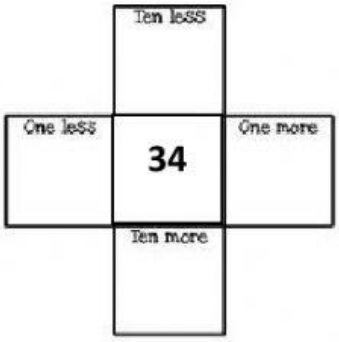


**Q2. Write the following numbers on the number line.**

**a. 73, 76, 79**

| | | | | | | | | | | |
|---|---|---|---|---|---|---|---|---|---|---|
| 70 | | | | | | | | | | 80 |

**b. 61, 68**

| | | | | | | | | | | |
|---|---|---|---|---|---|---|---|---|---|---|
| 60 | | | | | | | | | | 70 |