Let´s review!

1-

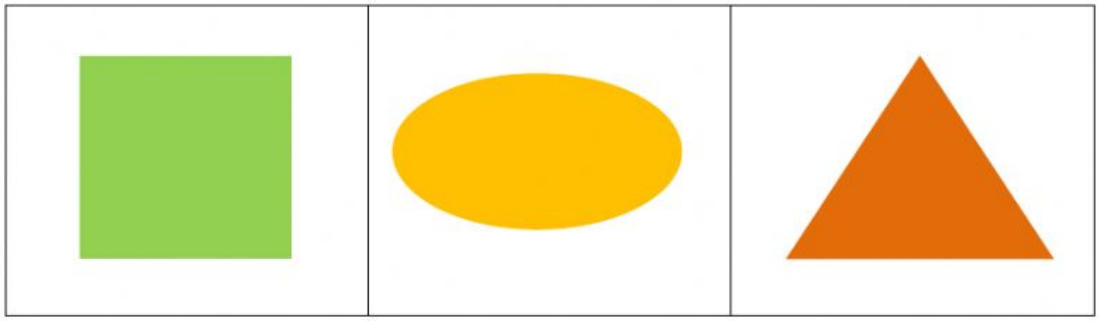

Which shape is an oval?

2-

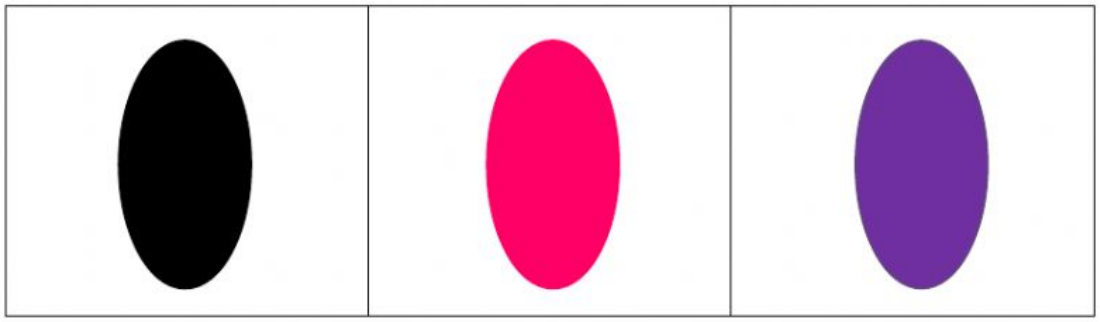

Which one is a black oval?

3-

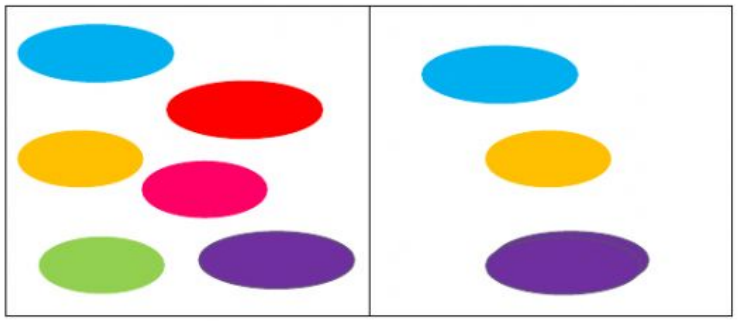

Which option has many ovals?

4-

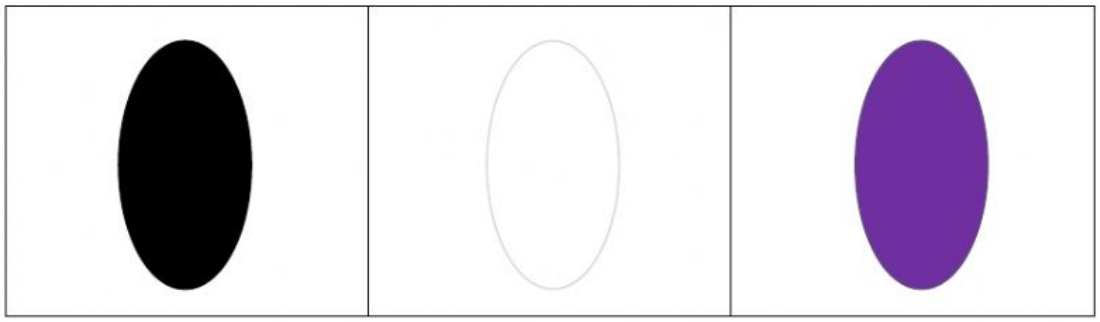

Which one is a white oval?

5-

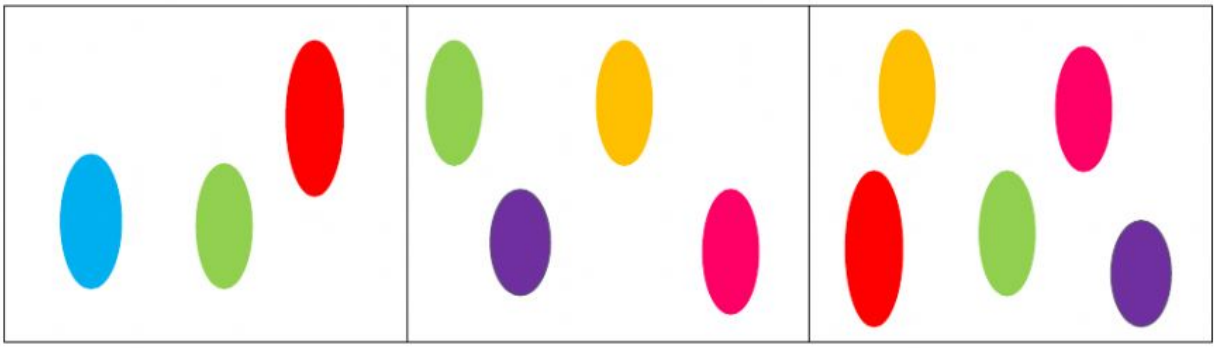

Which option has 5 ovals?

6-

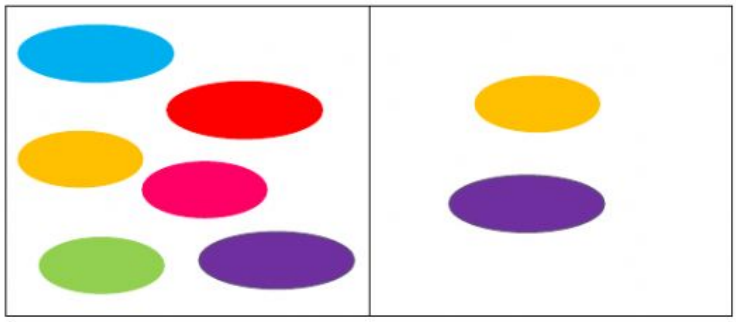

Which option has few ovals?