Maths Live Worksheet
Grade 6
Polygons
Choose the correct answer from the following:-

A	B
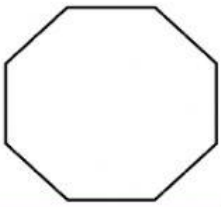	Octagon
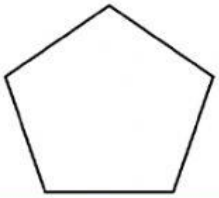	Pentagon
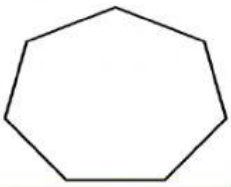	Hexagon
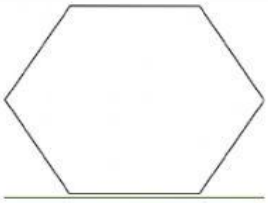	Heptagon