Addition with Objects

Directions: Count the objects to find out the total.

8	+	4	=	
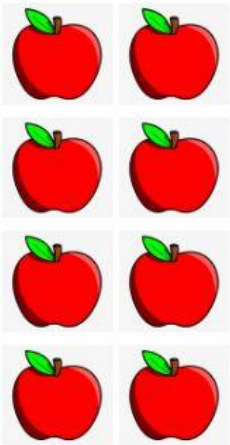		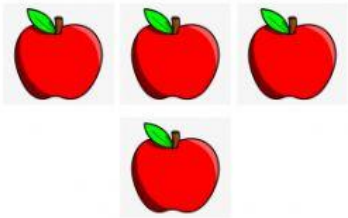		

7	+	5	=	
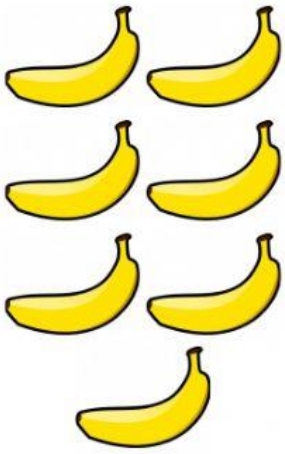		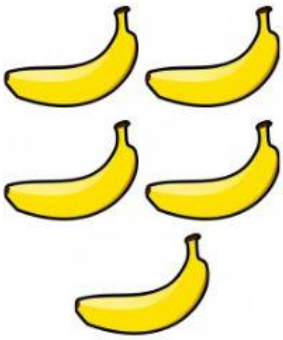		

4	+	3	=	
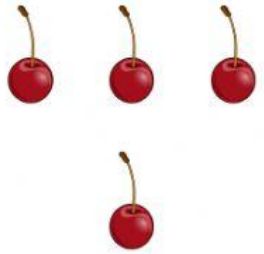		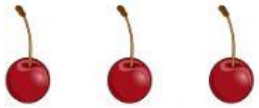		

6	+	6	=	
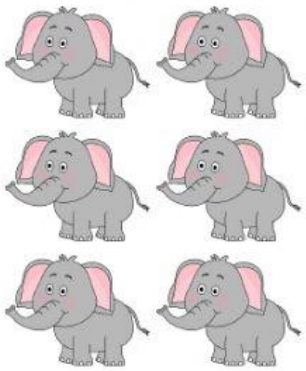		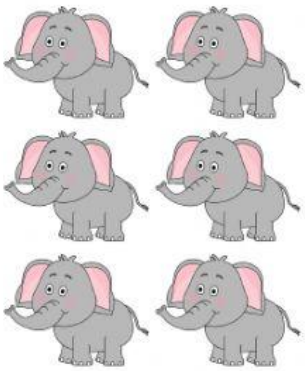		

2	+	3	=	
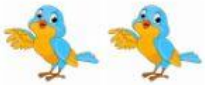		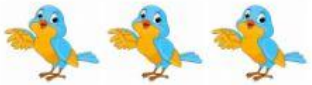		

5	+	4	=	
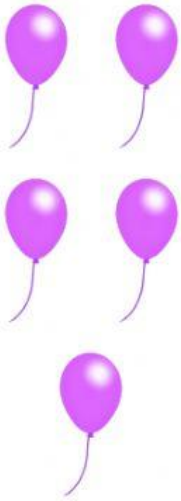		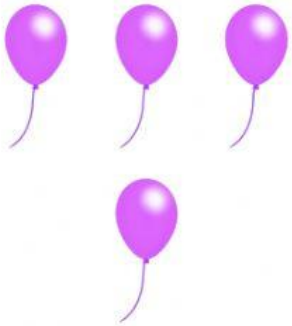		

3	+	8	=	
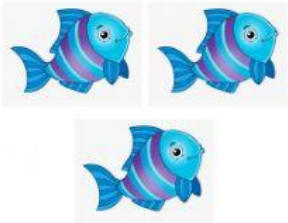		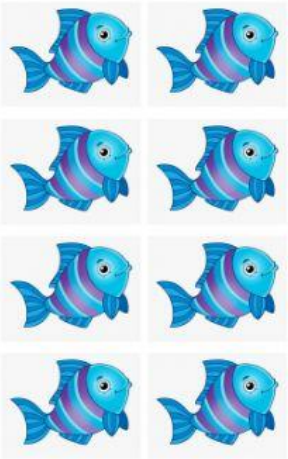		