MATHEMATICS

Watch this video first.

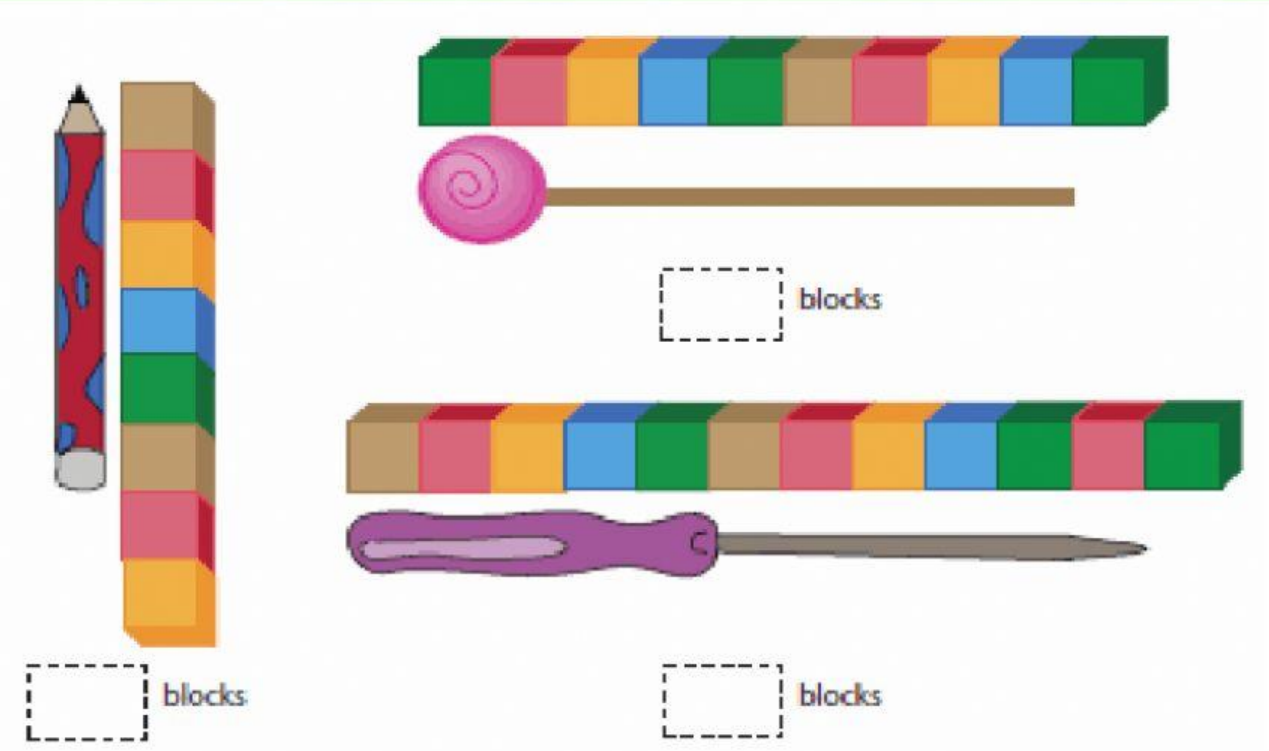

Measure each object by using the block.
Type the numbers in the block.

MATHEMATICS

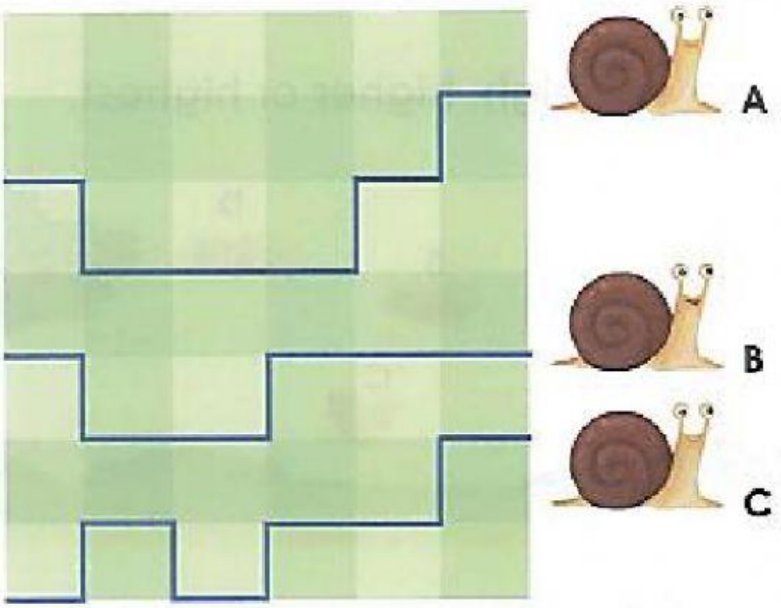

Look at the picture.

a) Which snail takes the longest path? _____

b) Which snail takes the shortest path? _____

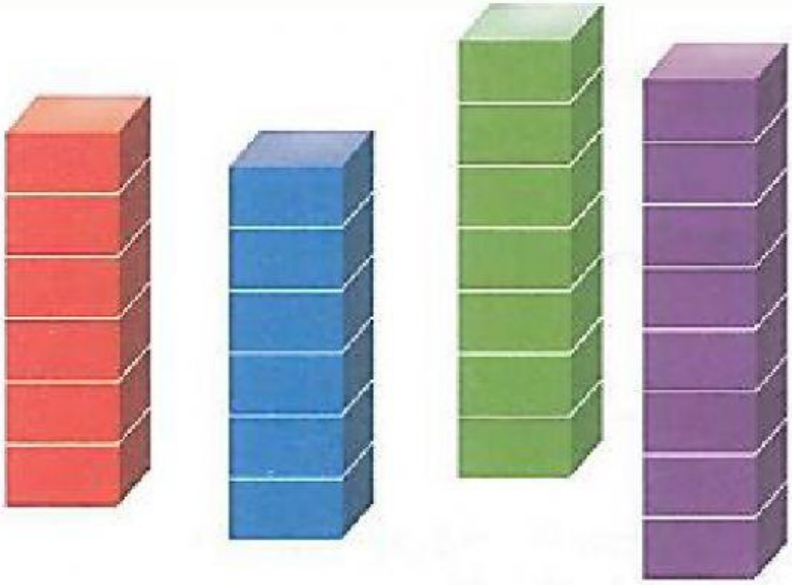

Look at the picture.

a) Which is the tallest block? _____

b) Which block is as tall as the red block? _____

MATHEMATICS

Select the longest caterpillar.

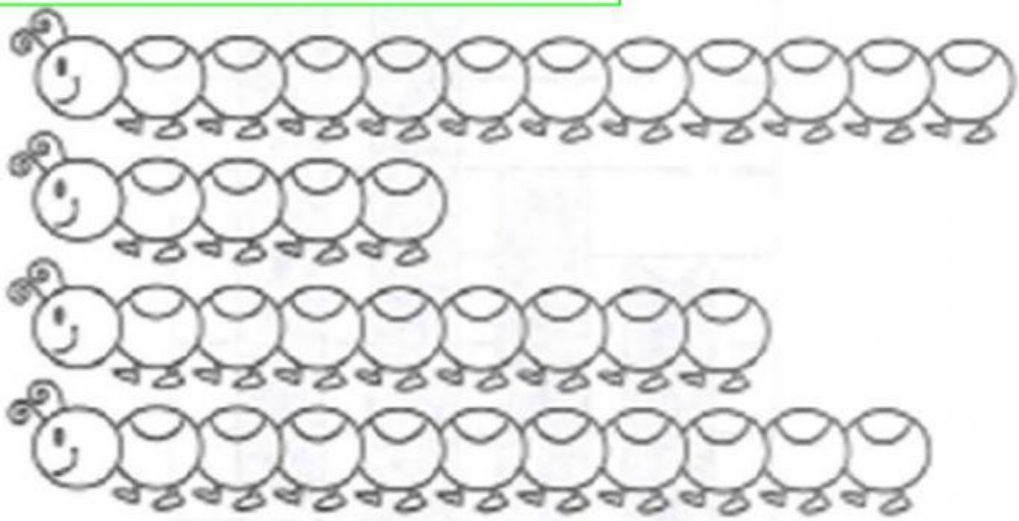

Select the tallest dinosaur.

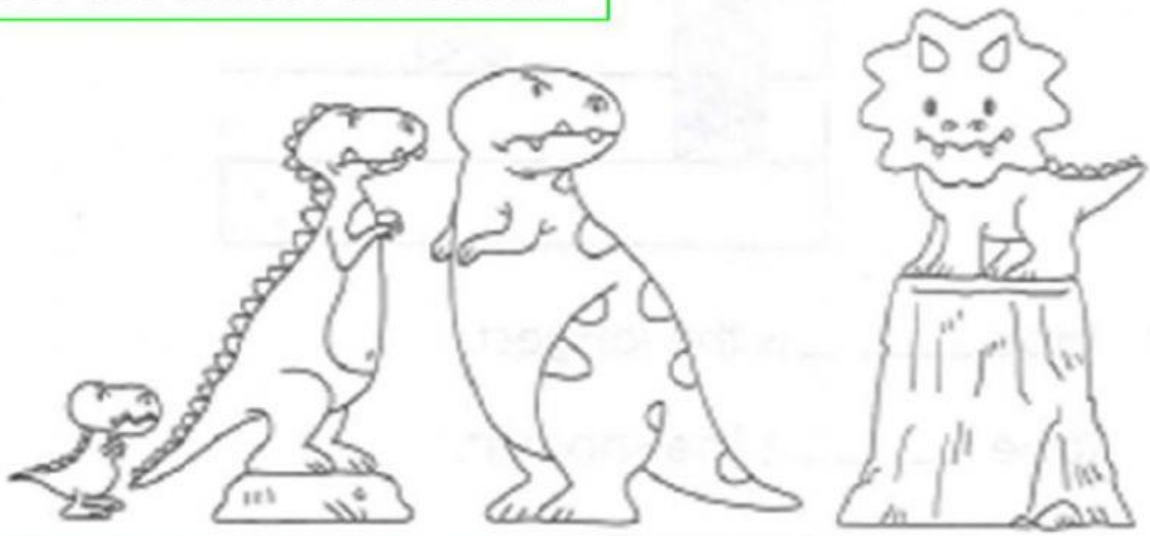

Select the shortest string of beads.

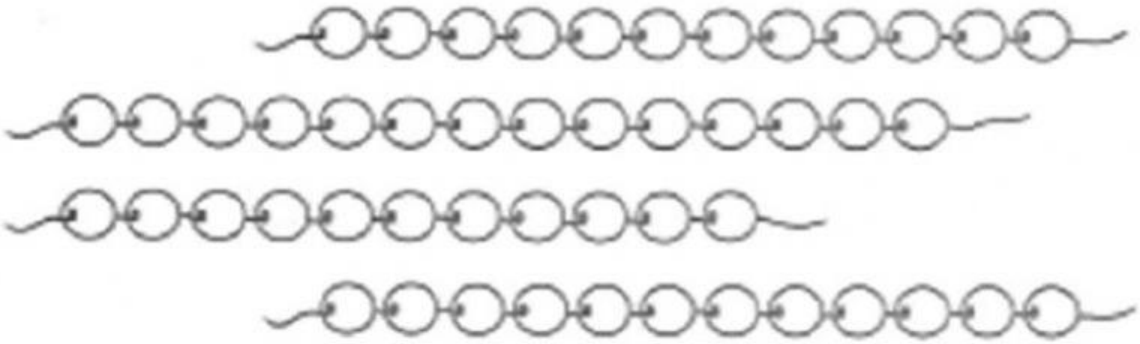