Look at this example:

- The **pig** is in bock B2
- The **sheep** is in block C1
- The **bee** is in block A1

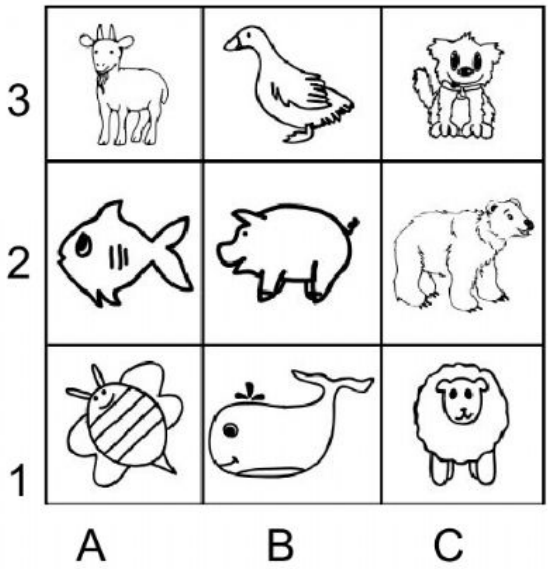

Now it's your turn! Look at the grid and complete the chart.

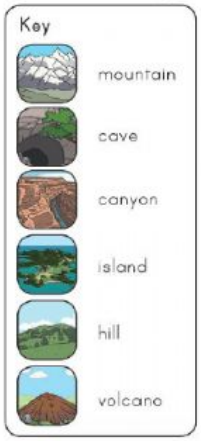

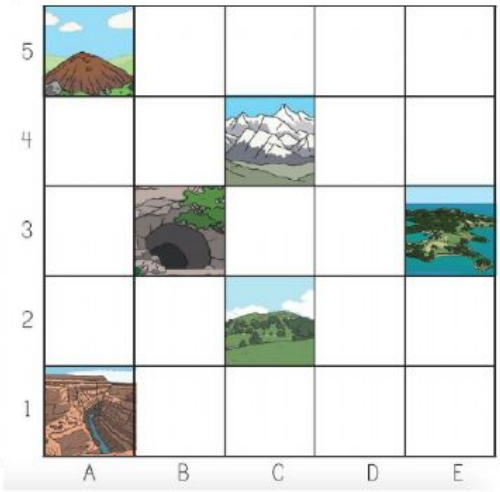

Write the location of each item:

mountains		island	
cave		hill	
canyon		volcano	