Name : _____

Class : _____

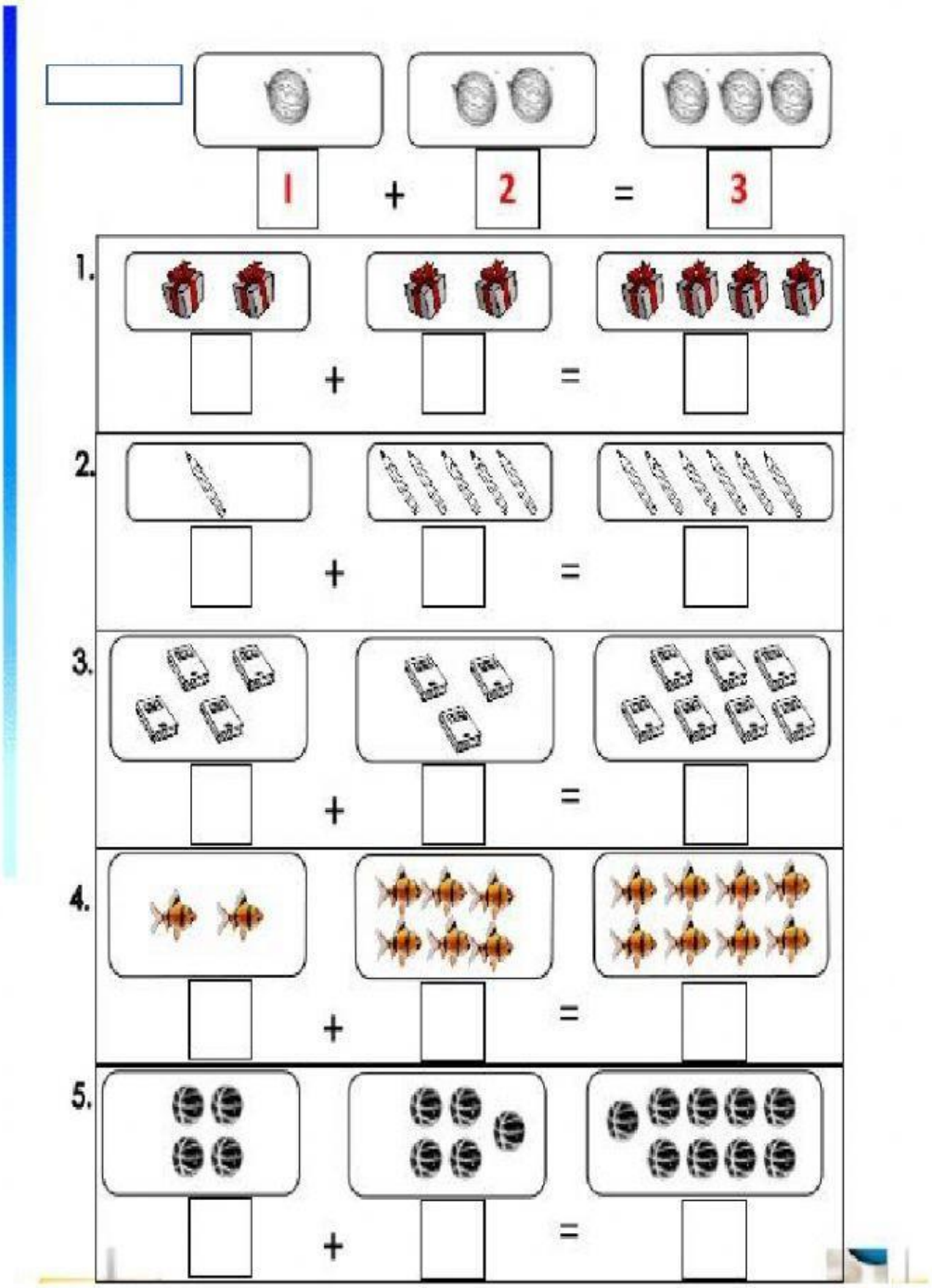

Complete the number sentences.

B. Complete the number sentences.

10

Example :

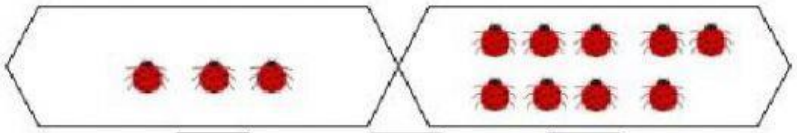

3 + 9 = 11

1.

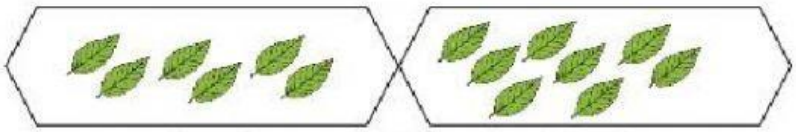

☐ + ☐ = ☐

2.

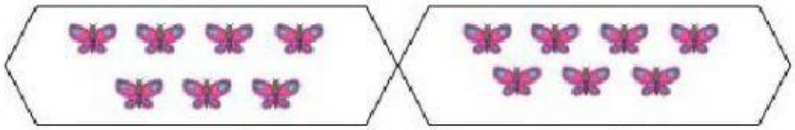

☐ + ☐ = ☐

3.

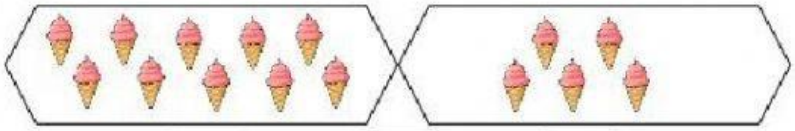

☐ + ☐ = ☐

4.

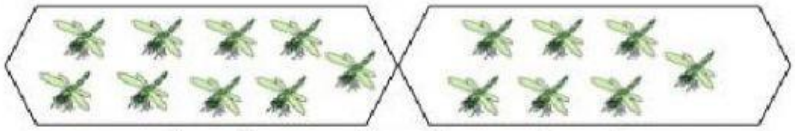

☐ + ☐ = ☐

5.

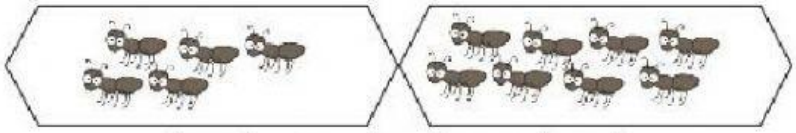

☐ + ☐ = ☐

PN . M. SUMATHY