I. Complete the table.

No.	Description	Image
1.	They are tall. They have got thick trunks, branches and leaves.	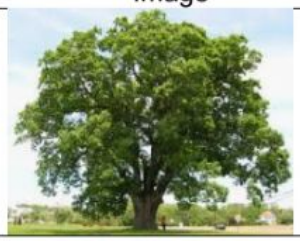
2.	Farmers grow some plants.	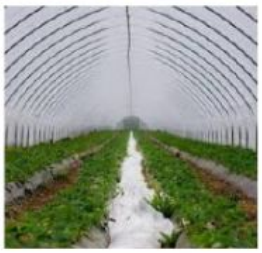
3.	It is green and bendy.	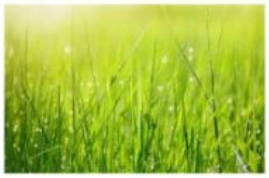
4.	Some plants grow everywhere.	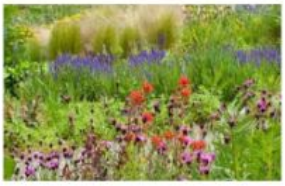
5.	We can eat some plants	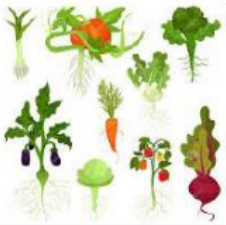

Tree	wild plants	Edible plants	Grass	Cultivated plants

II.

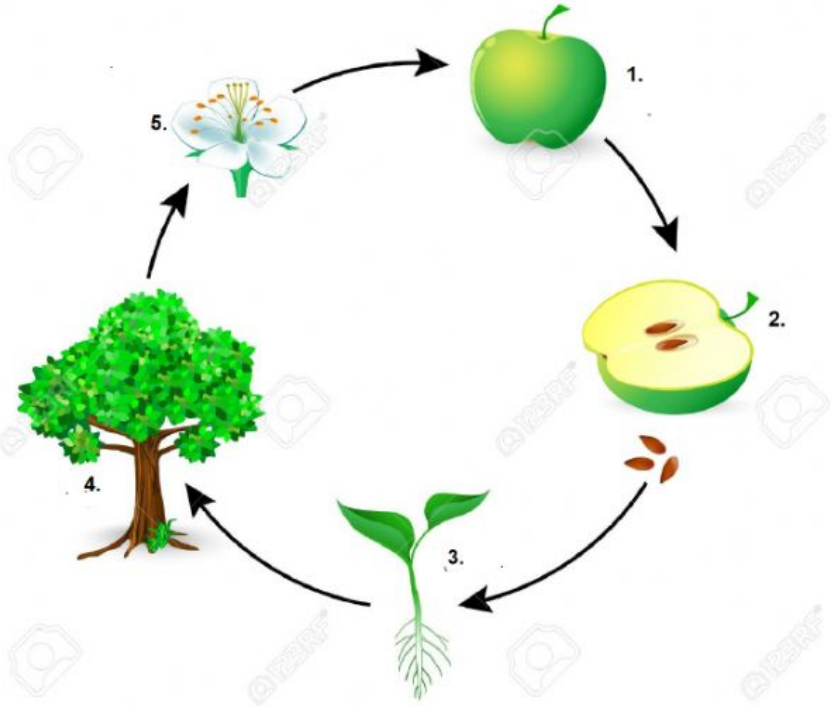

Number the Respiratory System.

Seed	Fruit	Tree	Sprout	Seeds

III. Identify the following images.

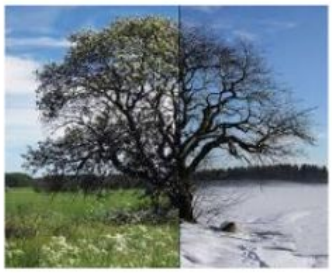

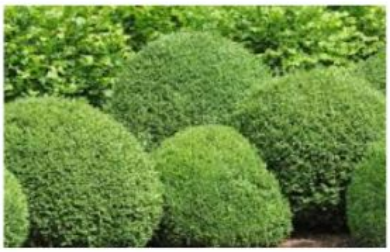

1.	2.

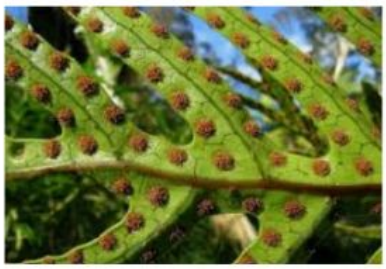

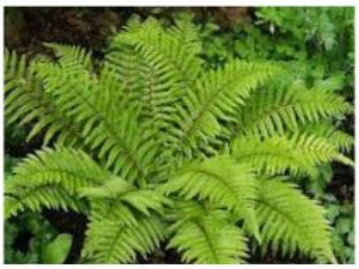

3.	4.

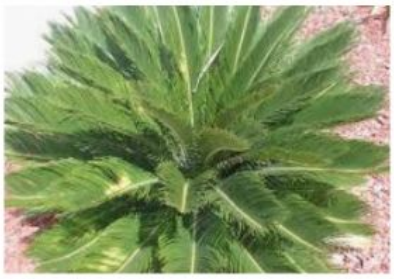

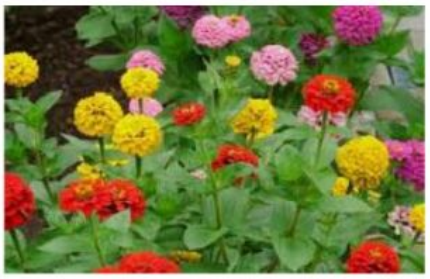

5.	6.