The Savvy School

Makli Campus Thatta

ONLINE WORKSHEET

Class / Section: KINDERGARTEN Subject: MATHS

HOW MANY SIDES

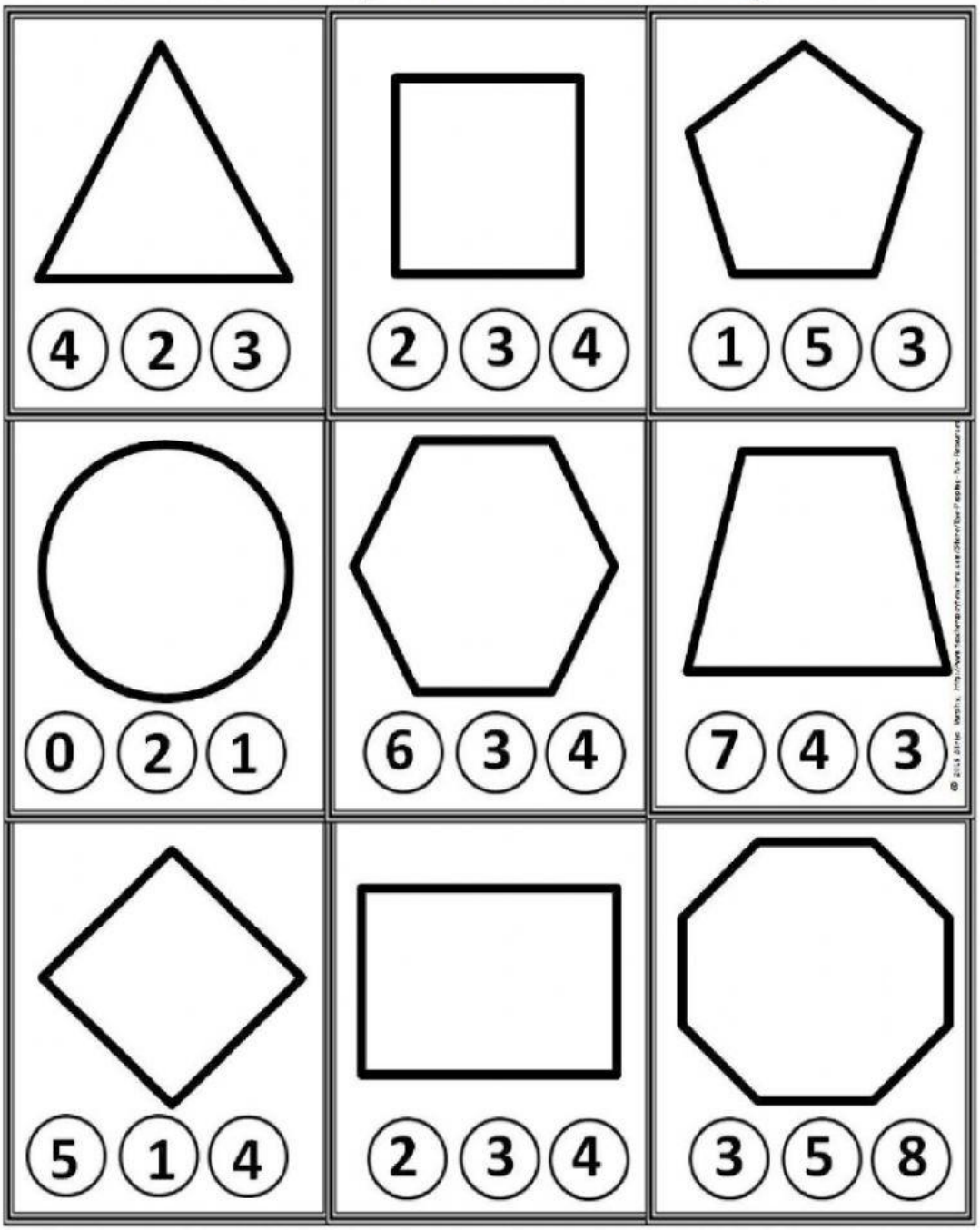

Count sides of each shape and select right answer.