Revision Sheet 2

Q1.

This sentence is correct.

10 is less than **12** ✔

Two of these sentences are correct.

Tick (✔) them.

19 is more than **36**

28 is less than **52**

50 is more than **15**

45 is less than **23**

Q2.

The numbers in the shaded squares make a sequence.

Continue the sequence by shading more squares.

1	2	3	4	5	6	7
8	9	10	11	12	13	14
15	16	17	18	19	20	21
22	23	24	25	26	27	28
29	30	31	32	33	34	35

Q3.

Draw a tick (✔) on the clock which shows half past three

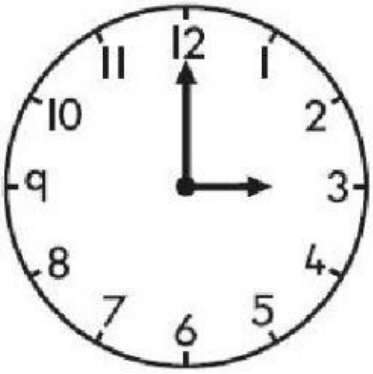

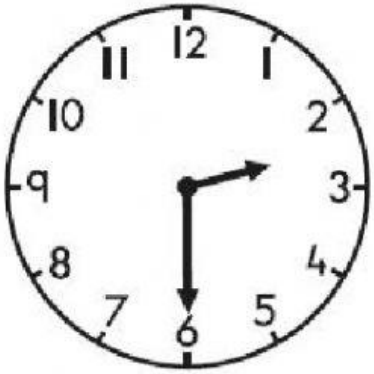

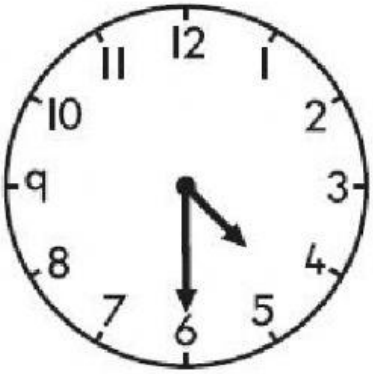

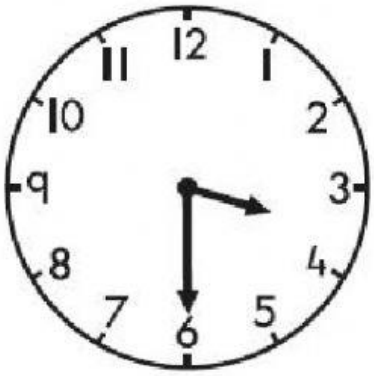

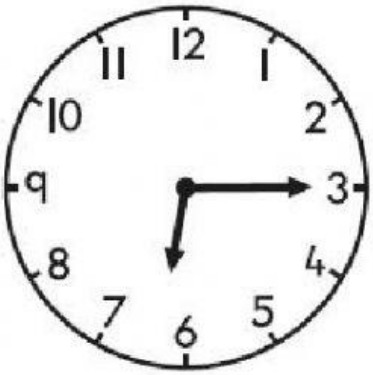

Q4.

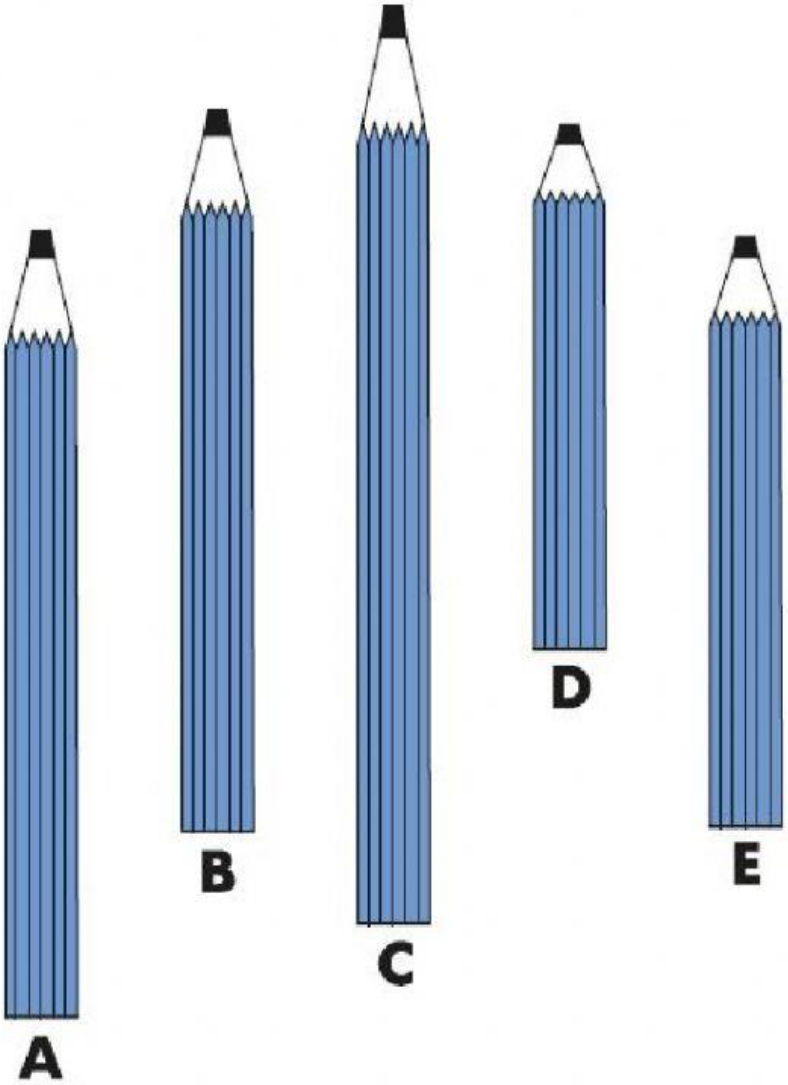

Pencil **C** is the longest pencil.

Order the rest of the pencils.

You may use a ruler.

longest				shortest
C				D

Q5.

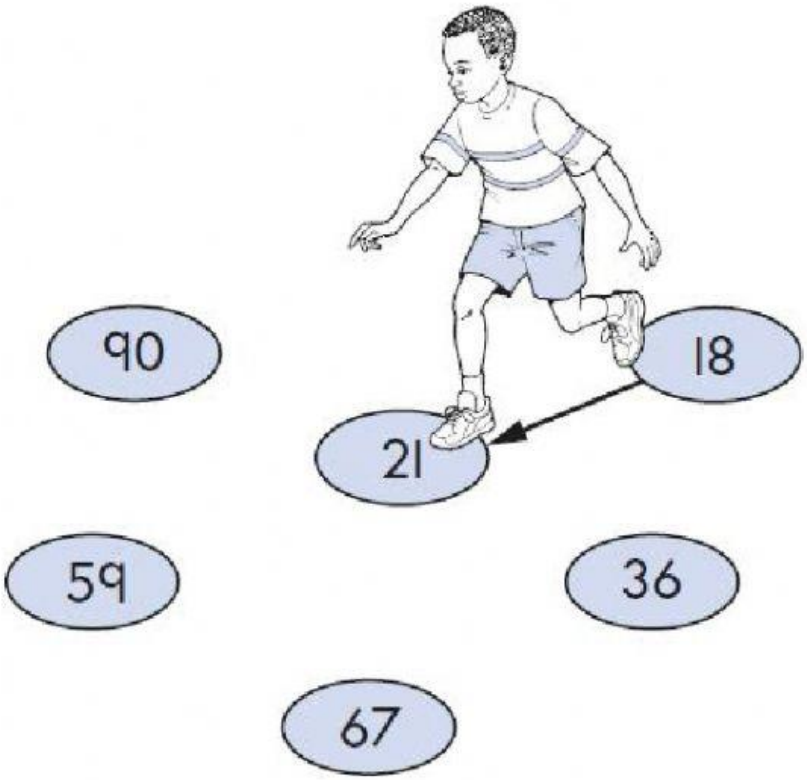

Desi walks on all the numbers from **smallest** to **largest**.

Draw arrows (⟶) to show the path he takes.

Q6.

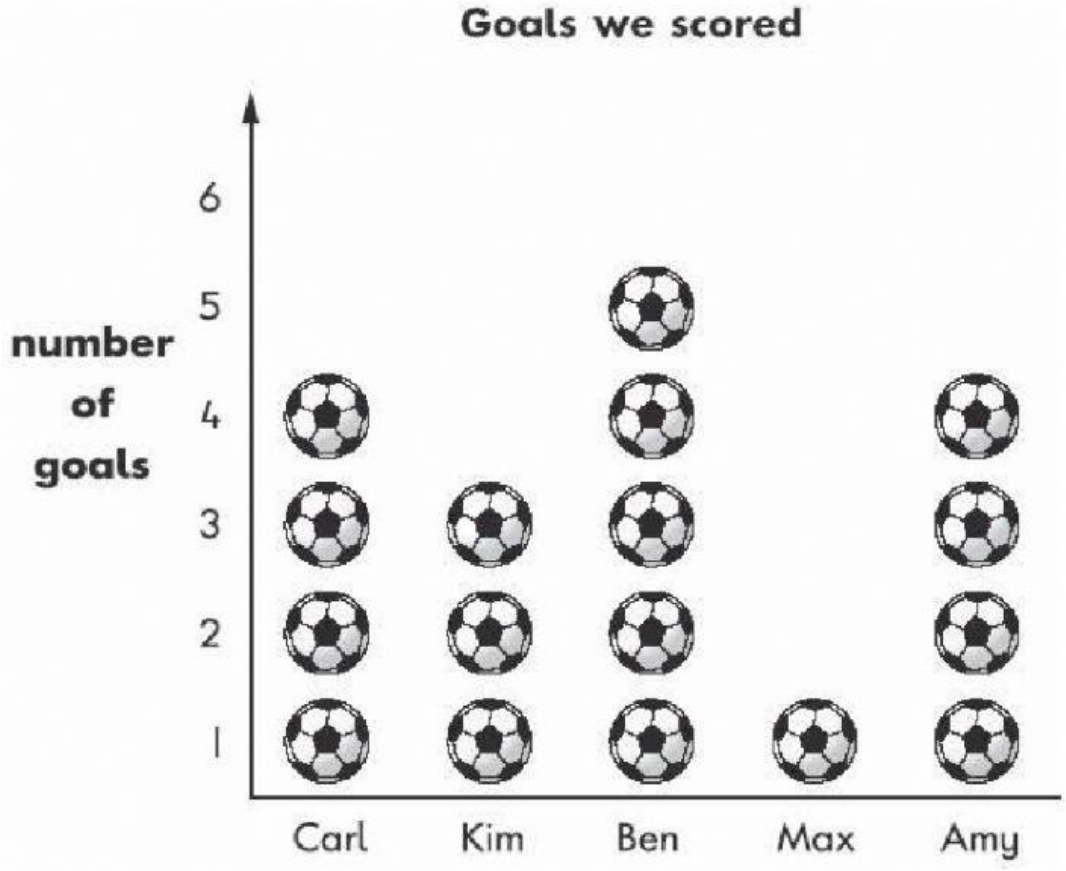

Look at the chart.

Which children scored the **same** number of goals?

	and	

Q7.

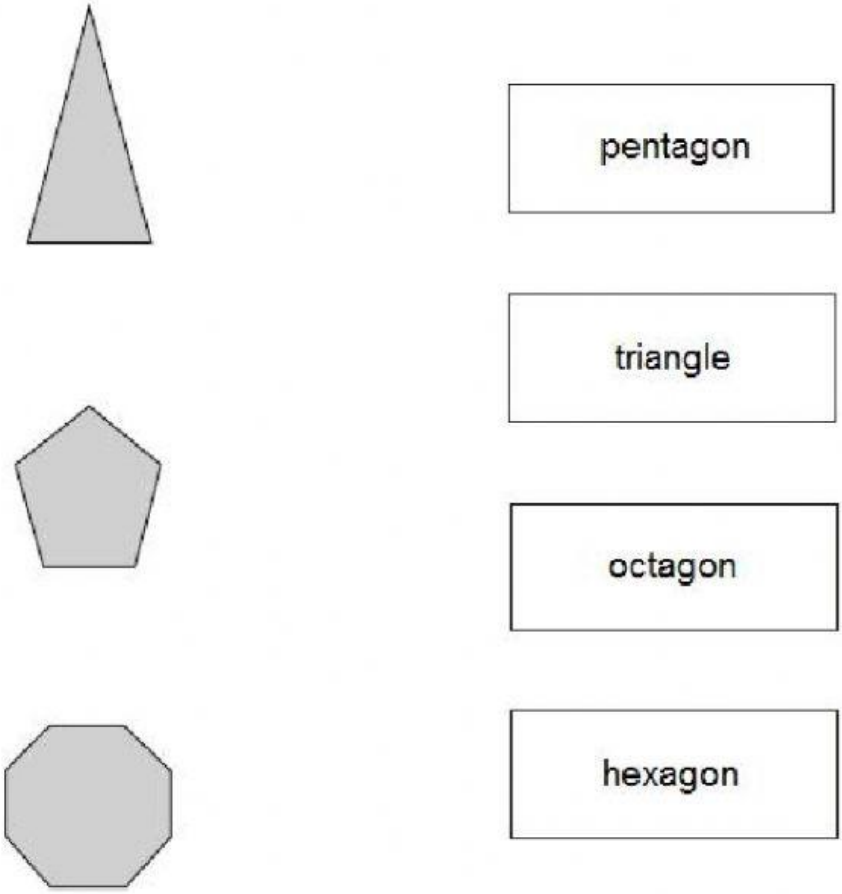

Draw lines to match the shapes to their names.

Q8.

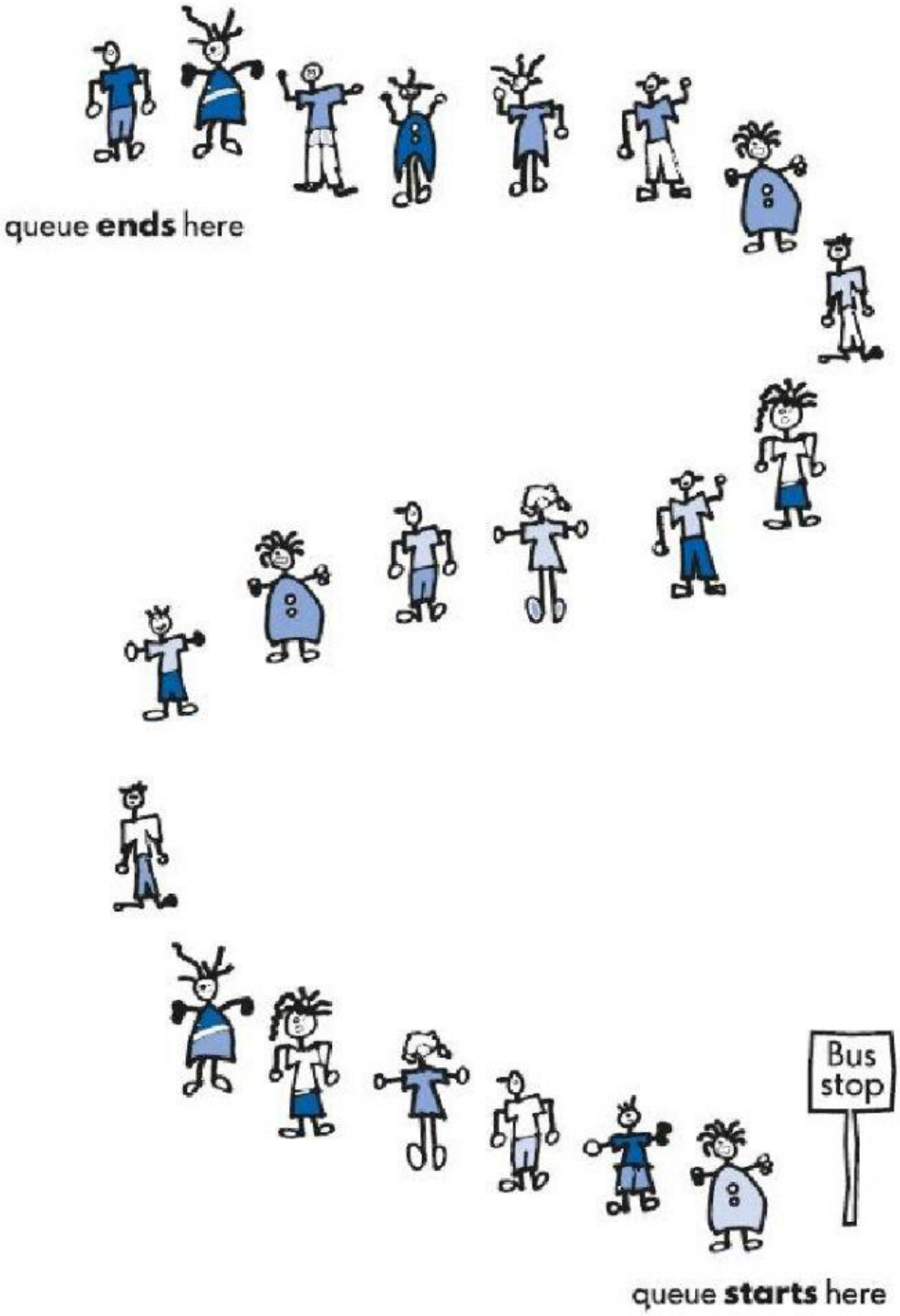

Draw a ring around the person who is **11th** in the queue.

Q9.

Tick the two sentences that are correct.

Tick **two**.

A square has sides of equal length.	☐
A square has curved sides.	☐
A square has lines of symmetry.	☐
A square has five sides.	☐

Q10.

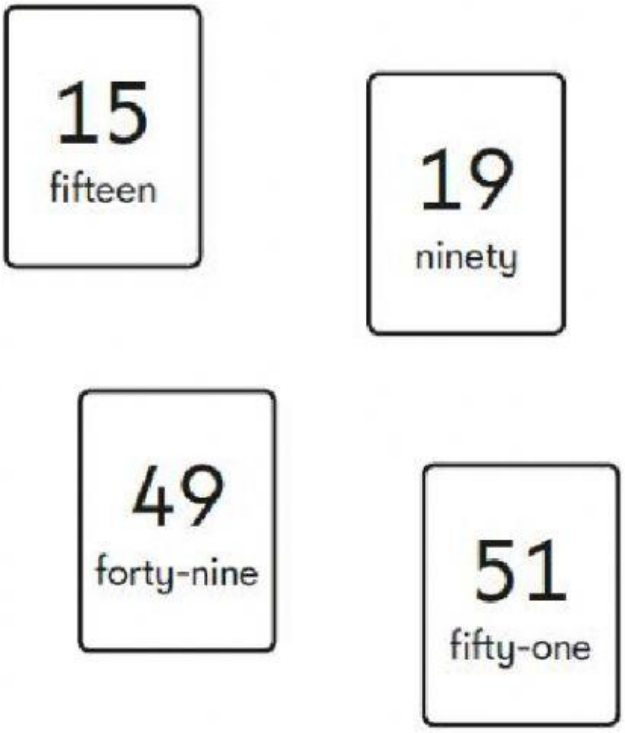

On these cards, the word should match the number.

One of these cards is wrong.

Draw a cross on the card that is wrong.