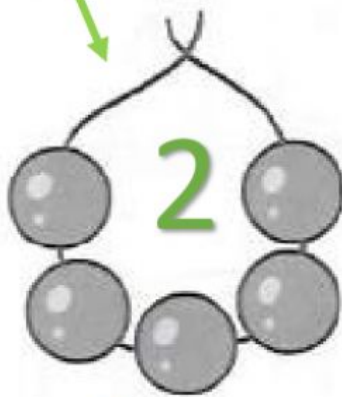
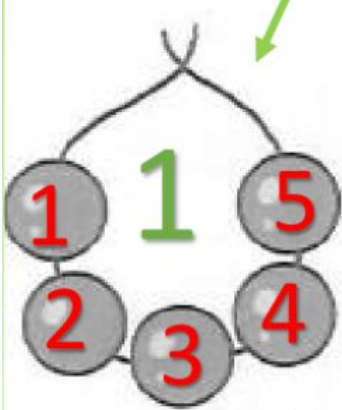


# MATHS:


Complete the MULTIPLICATION  
SUM. **FIRST** – COUNT HOW MANY  
NECKLACES THERE ARE



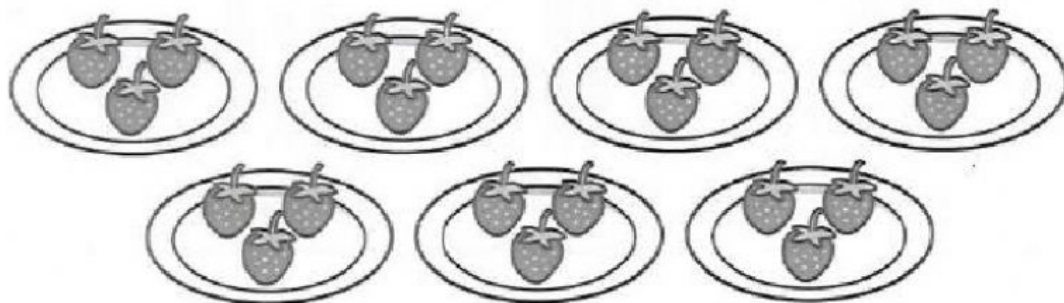
$$\boxed{\text{Green Box}} \times \boxed{\text{Red Box}} = \boxed{\phantom{000}}$$

**SECOND** – COUNT HOW MANY  
BEADS ON EACH NECKLACE


# MATHS:



$$\square \times \square = \square$$



$$\square \times \square = \square$$



$$\square \times \square = \square$$

Click Here

