Name Date

TIME CLOCK

Work out the elapsed time between the times on the two clocks.

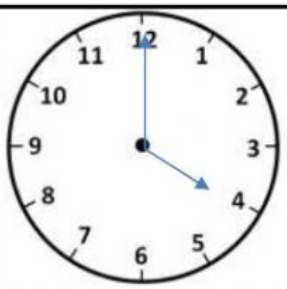
TO
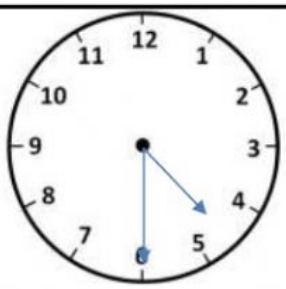
_____ minutes

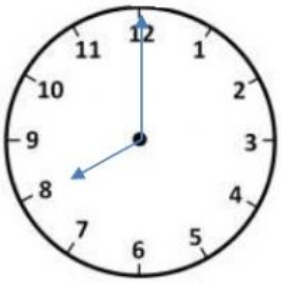
TO
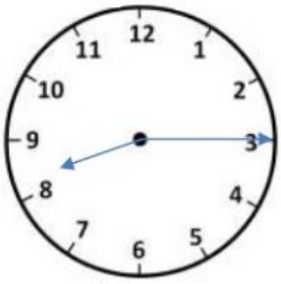
_____ minutes

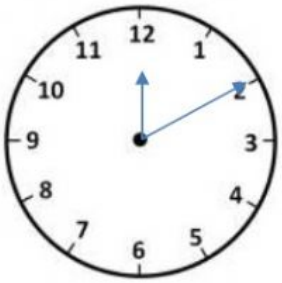
TO
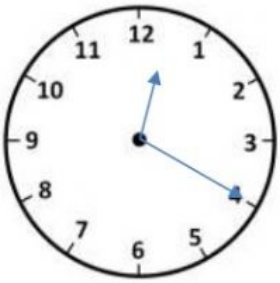
_____ minutes

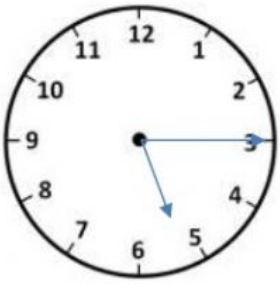
TO
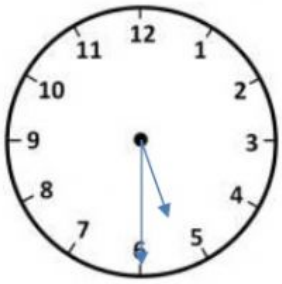
_____ minutes

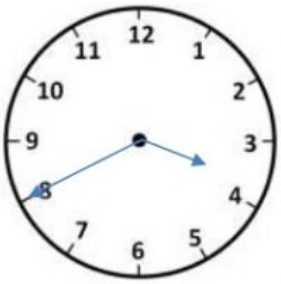
TO
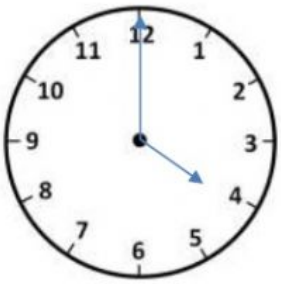
_____ minutes