Week 11 – Tuesday – Maths **

Angles

Task 1: Watch video https://www.youtube.com/watch?v=3Cma8gkhVHA

Task 2: Insert one of the symbols below into each box and decide whether each angle is acute, obtuse or a right angle. The first one has been done for you.

<	>	=

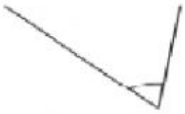		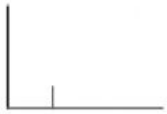
Acute	<	Right angle
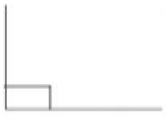		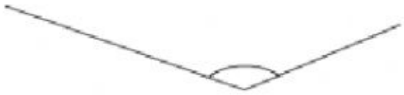
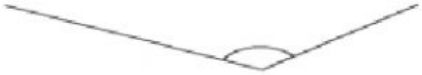		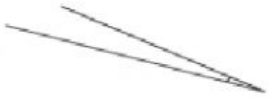
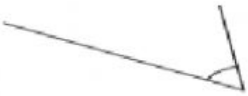		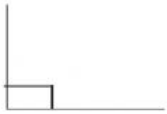

Task 3: Order these angles from smallest to largest.

a) 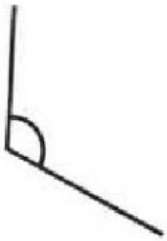

b) 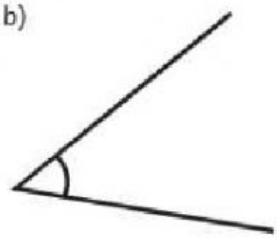

c) 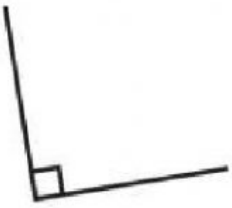

a) 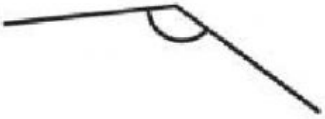

b) 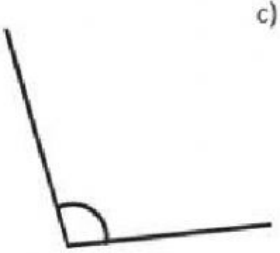

c) 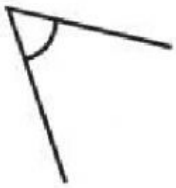
