Name: _____

Use the graph to answer the questions.

Favorite Fruits									
Apple									
Orange									
Pear									

1. Do more students like 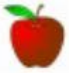 or 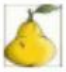 ? _____

2. Which fruit has 7 votes? _____

3. Which fruit has 6 votes? _____

4. How many students voted for 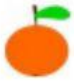 ? _____

5. There are how many more votes for 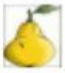 than for 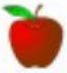 ? _____

6. There are how many more votes for 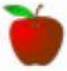 than for 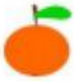 ? _____

7. There are how many more votes for 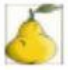 than for 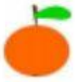 ? _____