MATHEMATICS: ODD & EVEN NUMBERS

Read the instruction carefully to answer. Read the instruction carefully to answer. Read the instruction carefully to answer.

Share the apples into two equally to know the number is odd or even.

1. 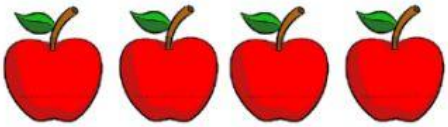

4	even number

2. 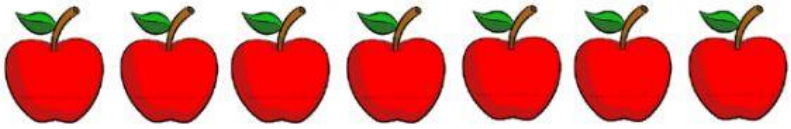

3. 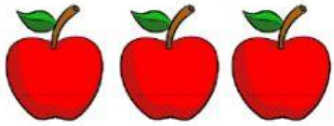

4. 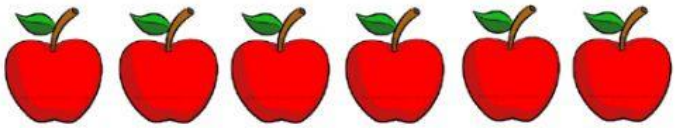

5. 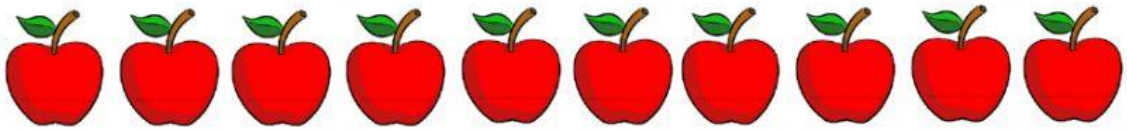

6. 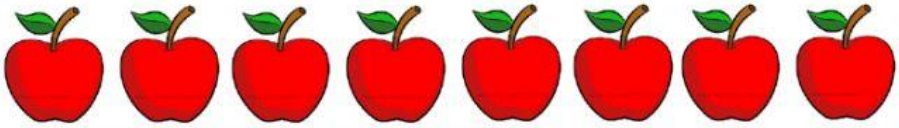

7. 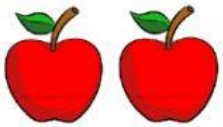

8. 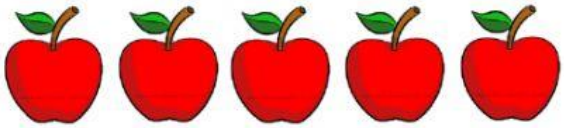

9. 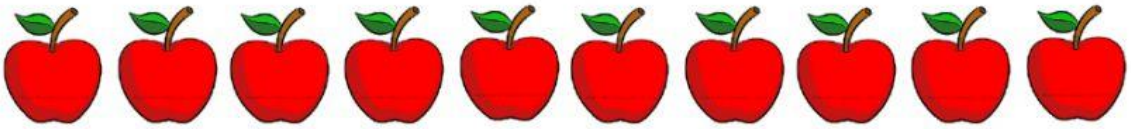

10. 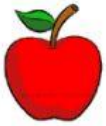

11. 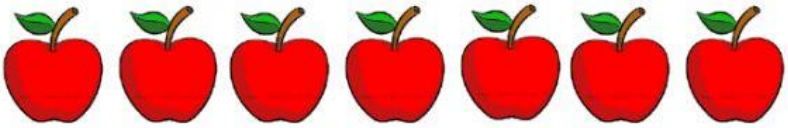

12. 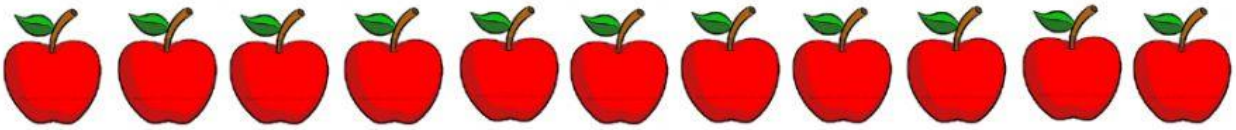