Circumference of Circles

A. Watch the videos below.

** Please include:

All units!

Do not put in any unnecessary spaces:

e.g. 55m not 55 m

Complete the worksheet below.

B. FIND THE CIRCUMFERENCE OF THE CIRCLES BELOW. PUT ALL ANSWERS CORRECTLY TO 2 DECIMAL PLACES.

1)

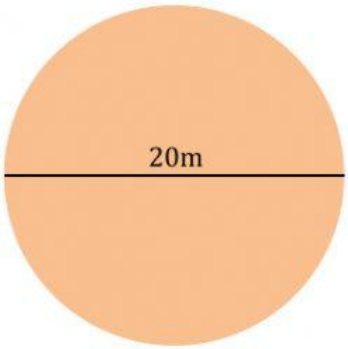

Circumference =

2)

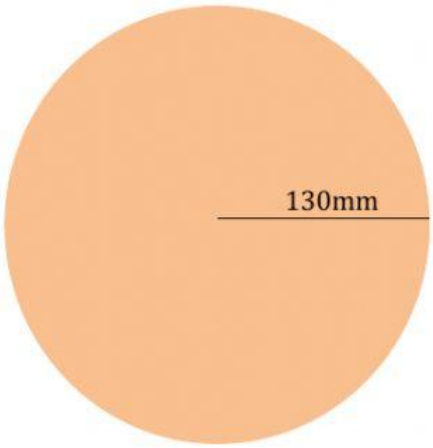

Circumference =

3)

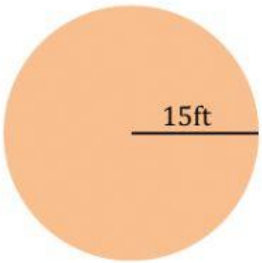

Circumference =

4)

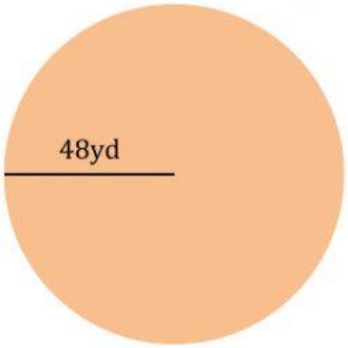

Circumference =

5)

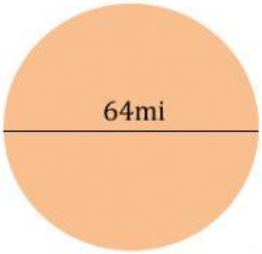

Circumference =

6)

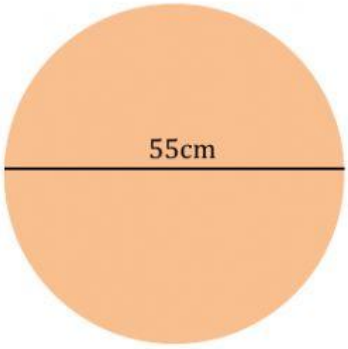

Circumference =

7)

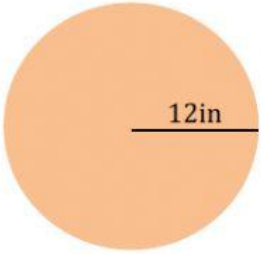

Circumference =

8)

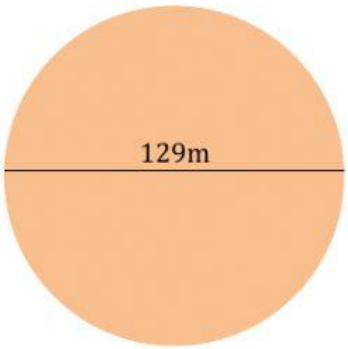

Circumference =

9)

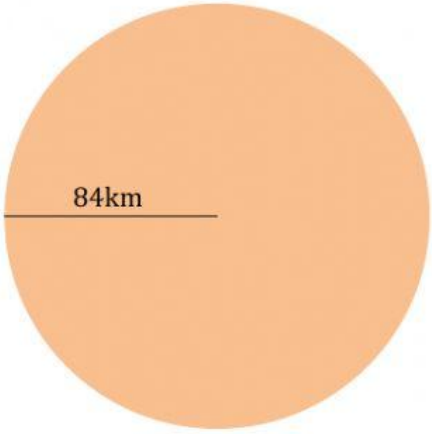

Circumference =

10)

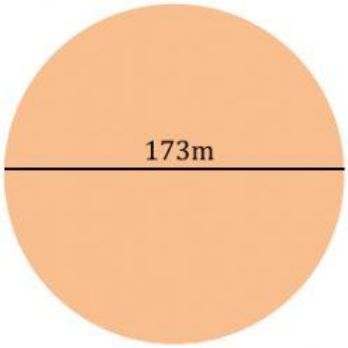

Circumference =