Let's count!

Count the objects and drag and drop the answer.

7	6	2	8	5

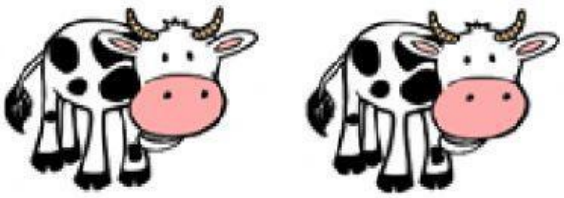

=

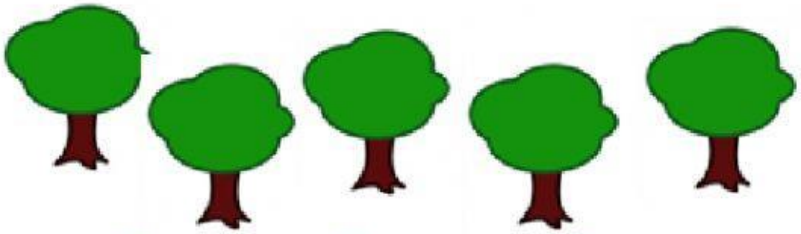

=

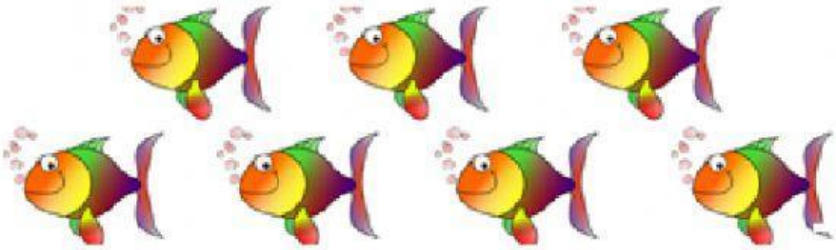

=

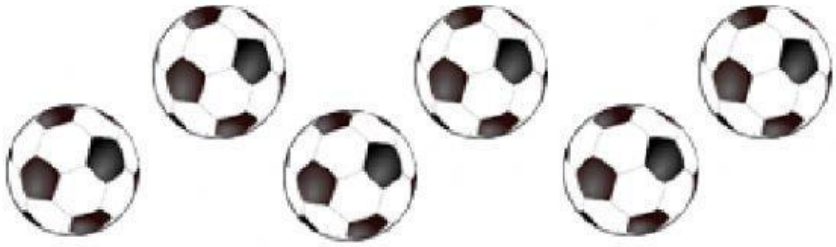

=

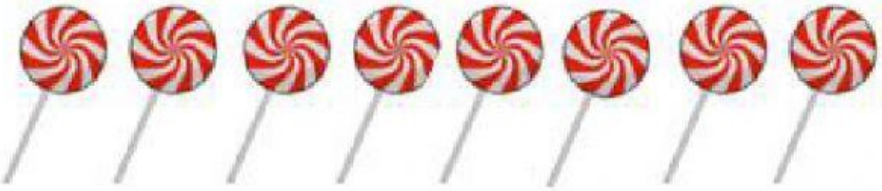

=