June 1 Exit Slip

1. Define area

_____

2.

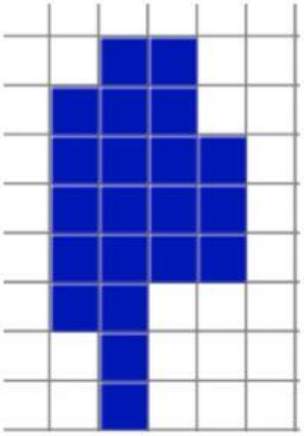

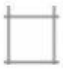

Find the area of the given regions. Make sure to write the correct unit.

= 1 square unit

Area: _____ square units

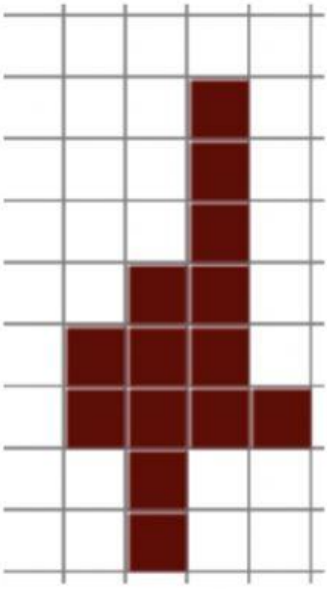

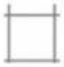

= 1 square unit

Area: _____ square units

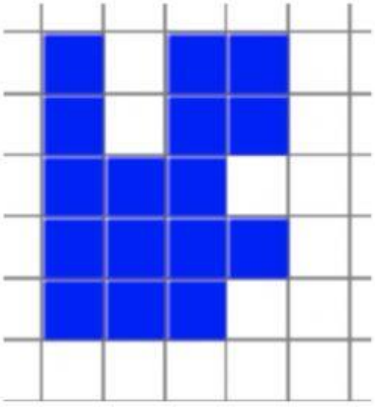

= 1 square cm

Area: _____ square _____

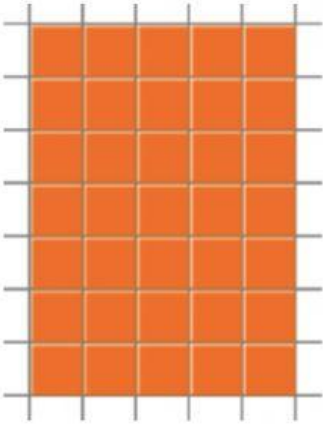

= 1 square ft

Area: _____ square _____

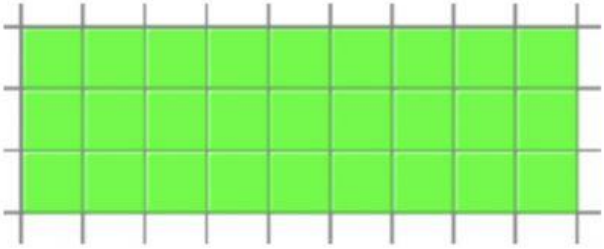

= 1 square inch

Area: _____ square _____

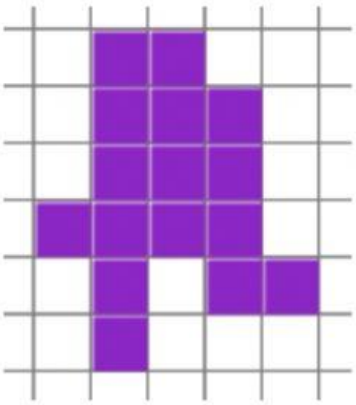

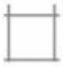 = 1 square m

Area: _____ square _____