Fill in the name, and number of faces, edges and vertices for each shape.

Name: Faces: Edges: Vertices: 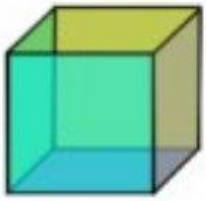 Curved surfaces	Name: Faces: Edges: Vertices: 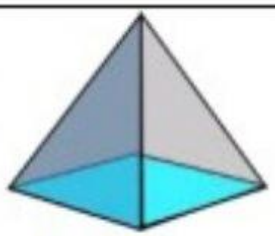 Curved surfaces
Name: Faces: Edges: Vertices: 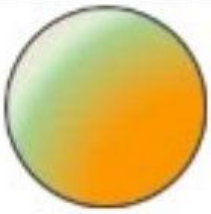 Curved surfaces	Name: Faces: Edges: Vertices: 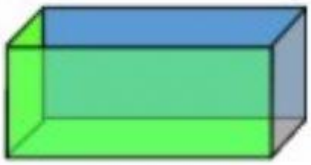 Curved surfaces
Name: Faces: Edges: Vertices: 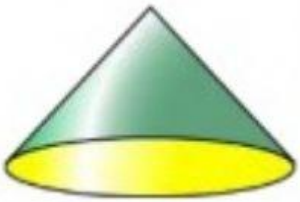 Curved surfaces	Name: Faces: Edges: Vertices: 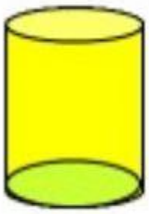 Curved surfaces

cylinder	pyramid	cuboid
cone	sphere	cube

LIVEWORKSHEETS