Maths

Count and write the number

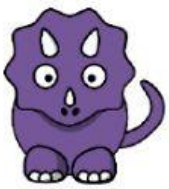

_____

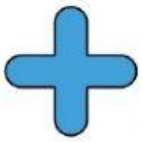

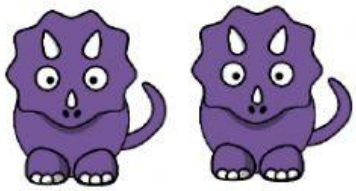

_____

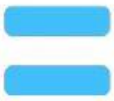

_____

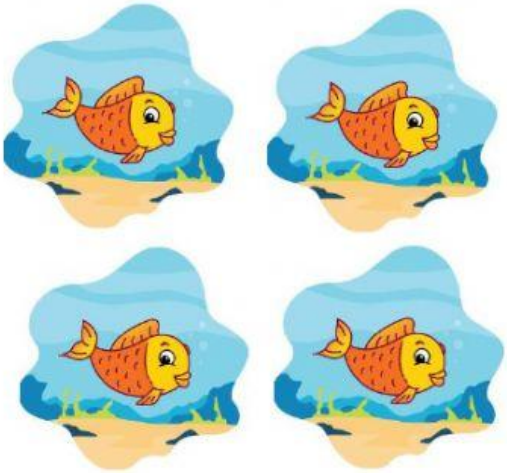

_____

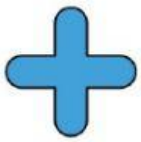

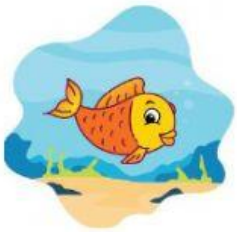

_____

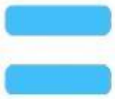

_____

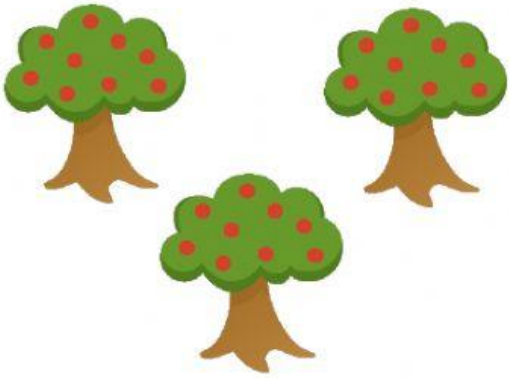

_____

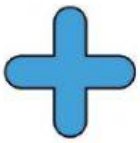

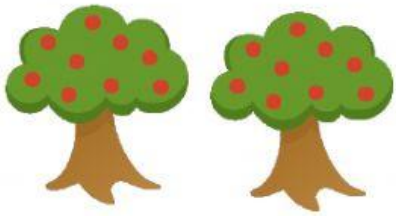

_____

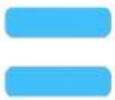

_____