Directions: Encircle the figure that shows the fraction given on the left side of the box.

Fractions	A	B	C
1. $\frac{1}{4}$	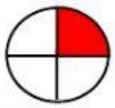	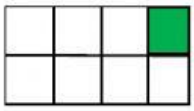	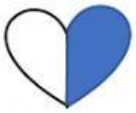
2. $\frac{1}{2}$	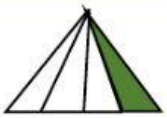	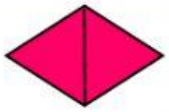	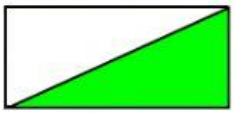
3. $\frac{1}{4}$	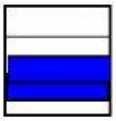	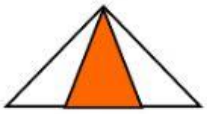	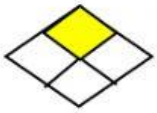
4. $\frac{1}{4}$	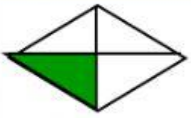	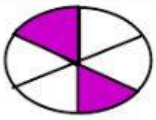	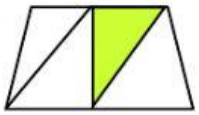
5. $\frac{1}{2}$	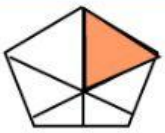	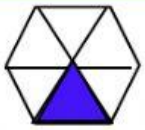	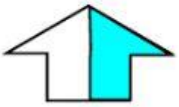

LIVEWORKSHEETS