NAME _____ DATE _____

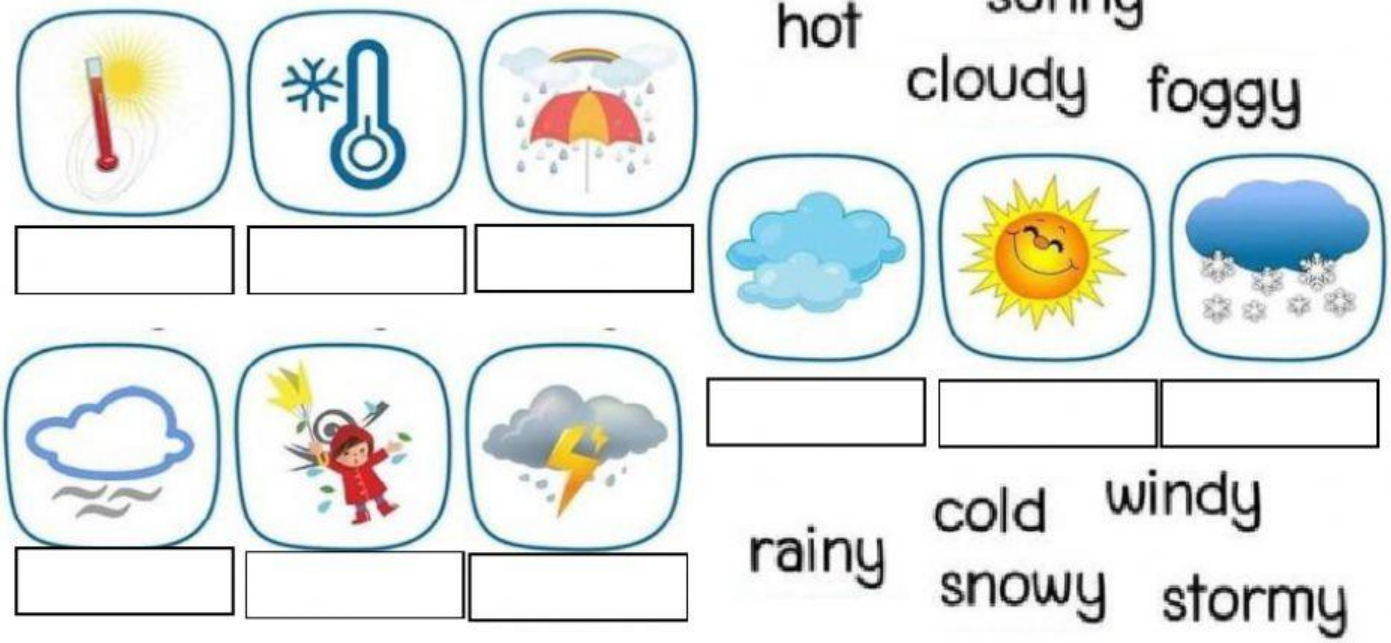

1 Drag to the correct place.

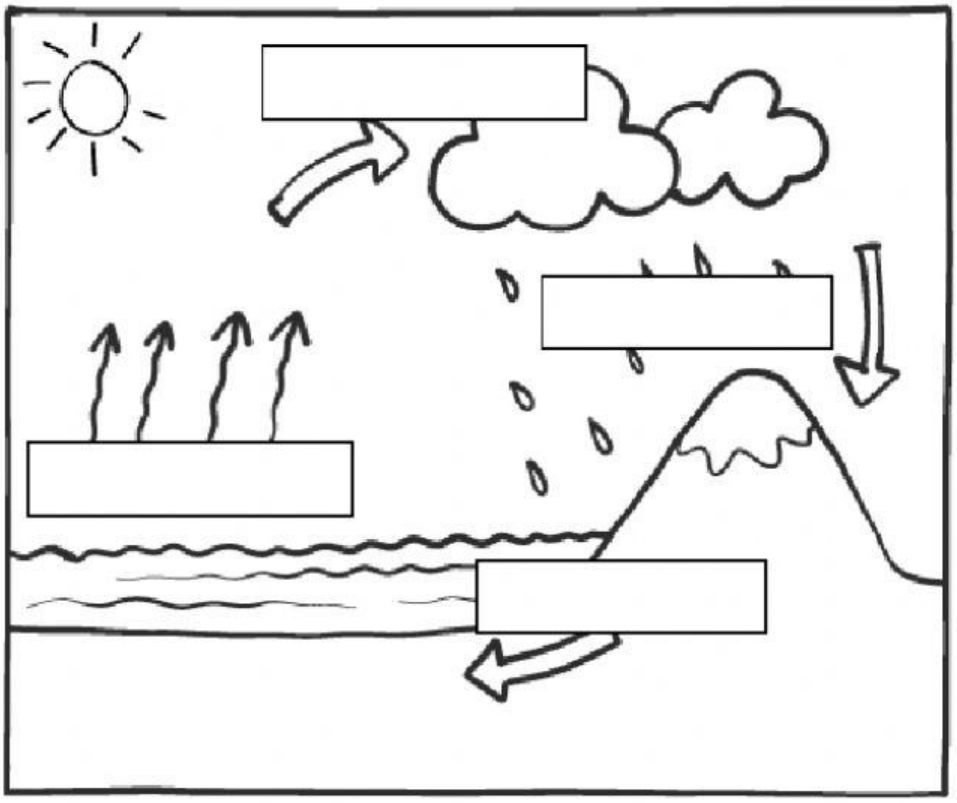

2 Label the water cycle: **collection**, **evaporation**, **precipitation** and **condensation**.

LIVEWORKSHEETS

## 3 Label the photos.

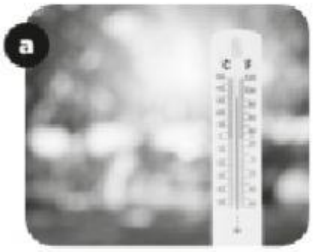

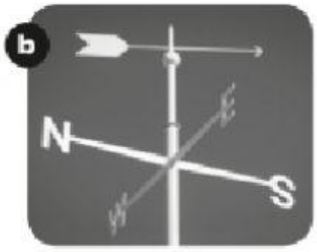

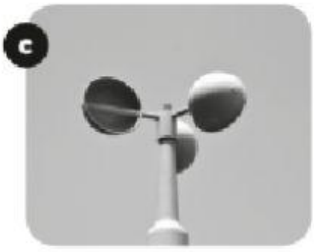

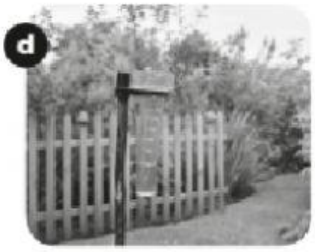

thermometer | rain guage | anemometer | weather vane

## 4 Complete the sentences.

ⓐ A ..... tells us the temperature.

ⓑ An ..... tells us the wind speed.

ⓒ A ..... tells us the amount of rainfall.

ⓓ A ..... tells us the direction of the wind.

## 5 When do we wear these? Match.

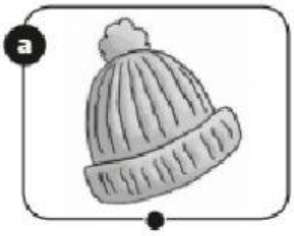
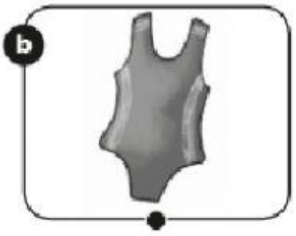
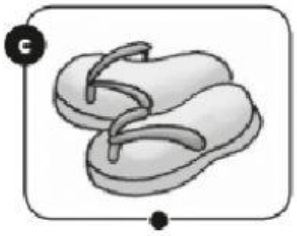

hot weather | cold weather

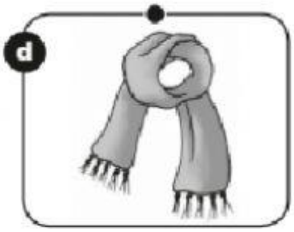
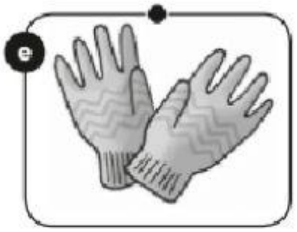
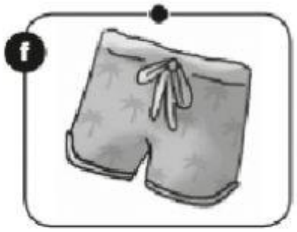

LIVEWORKSHEETS