Colegio San Miguel Arcángel
Math Department
1st Grade 2020

Compare numbers to 20

Instructions: Mark the correct answer

18	is	Greater / Smaller	than	15
11	is	Greater / Smaller	than	13
16	is	Greater / Smaller	than	14
17	is	Greater / Smaller	than	10
15	is	Greater / Smaller	than	19