Read the length of the image and choose the correct answer.

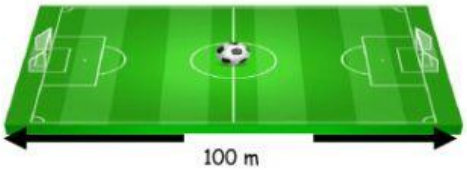

The length of the ground is

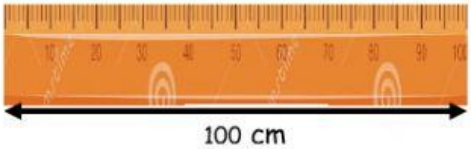

The length of the ruler is

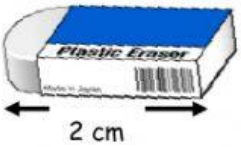

The length of an eraser is

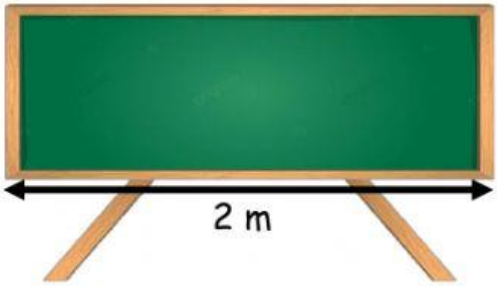

The length of the board is

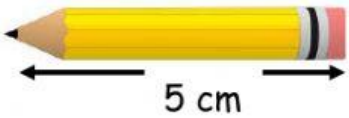

The length of the pencil is

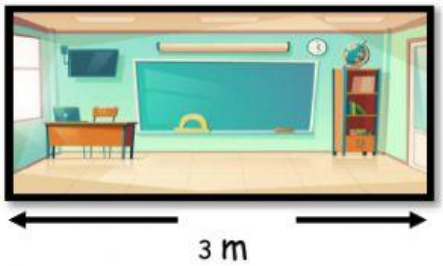

The length of the room is

LIVEWORKSHEETS