Name: _____

More or Less

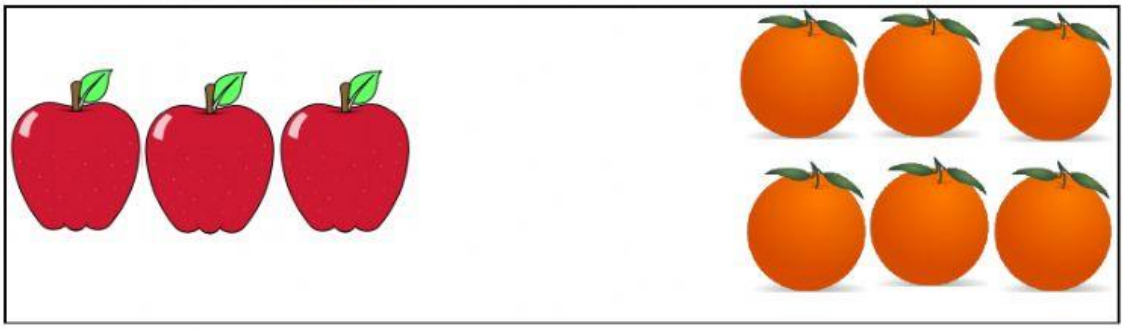

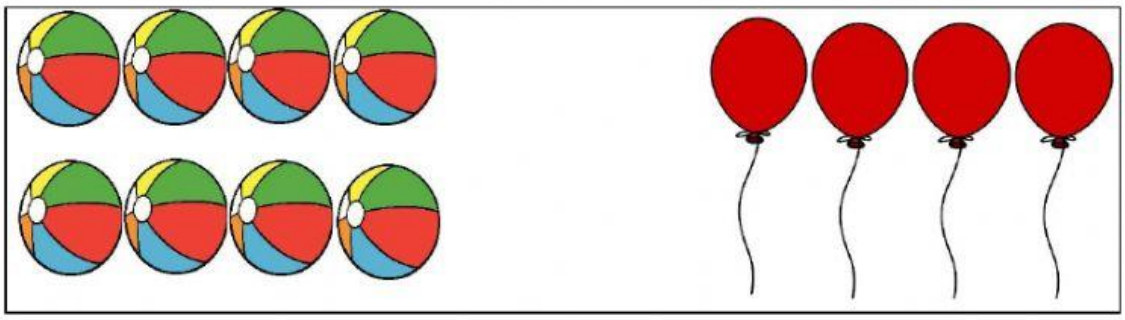

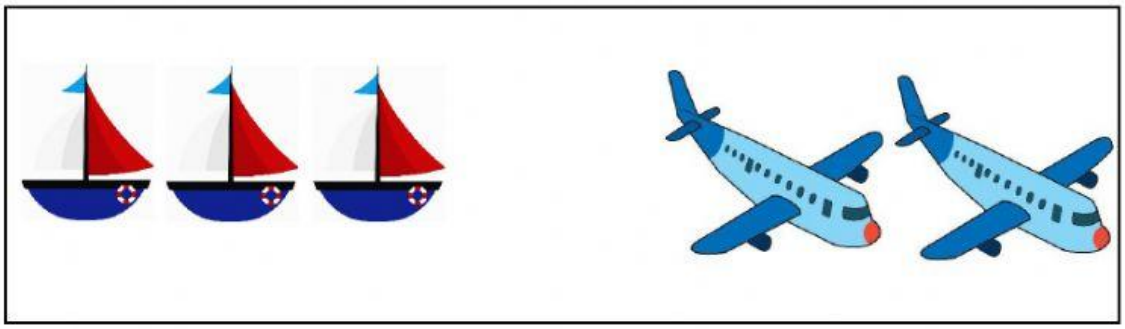

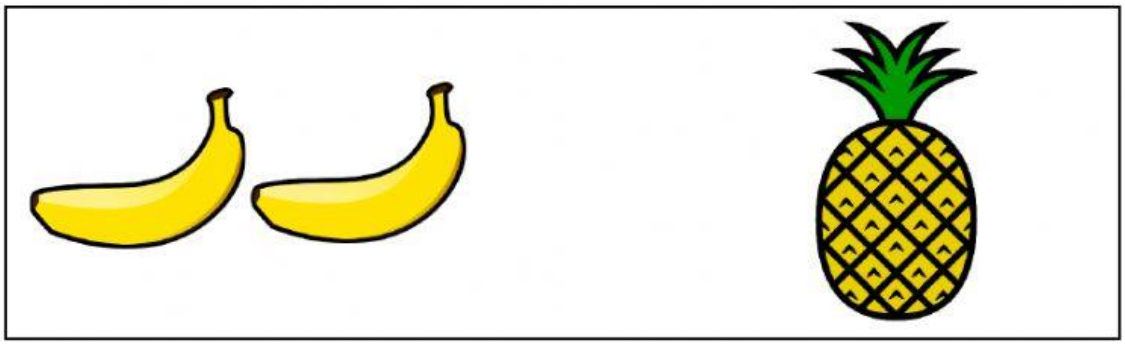

Directions: Count the objects in each box. Encircle the group that has **less.**

happy HEADStart playschool - playgym

Name: _____

More or Less

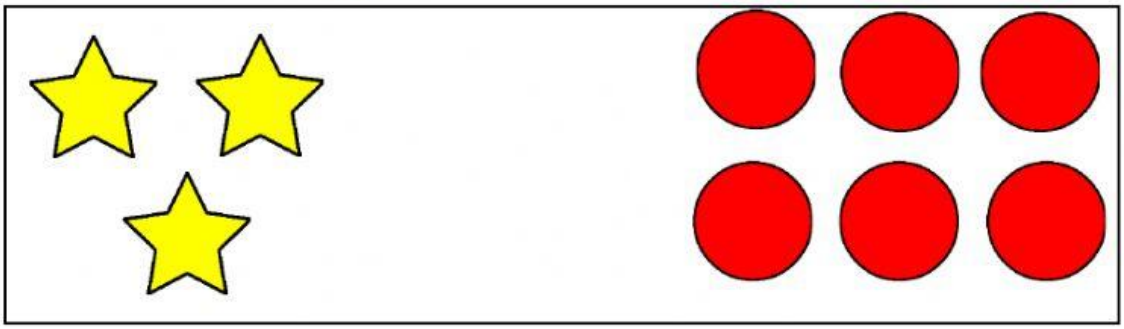

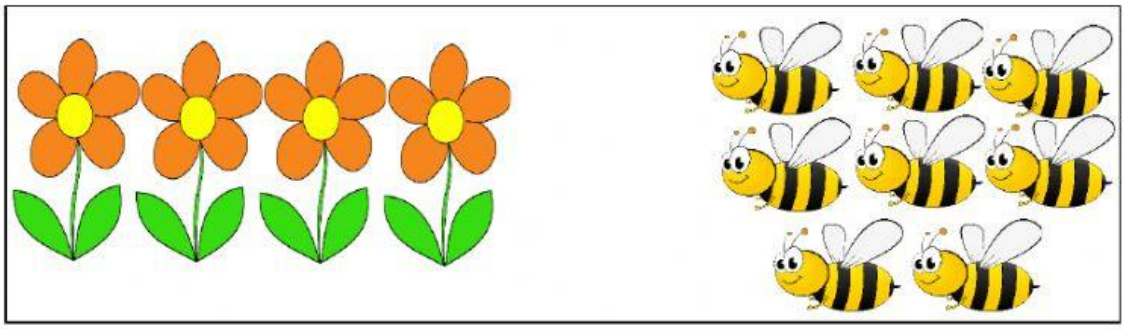

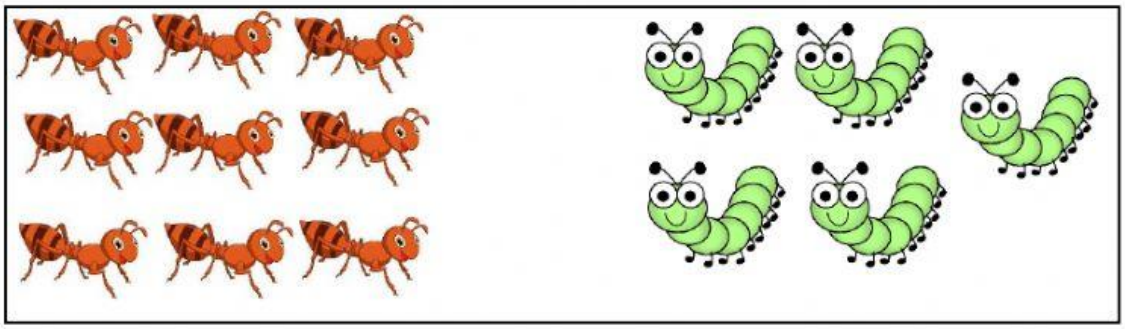

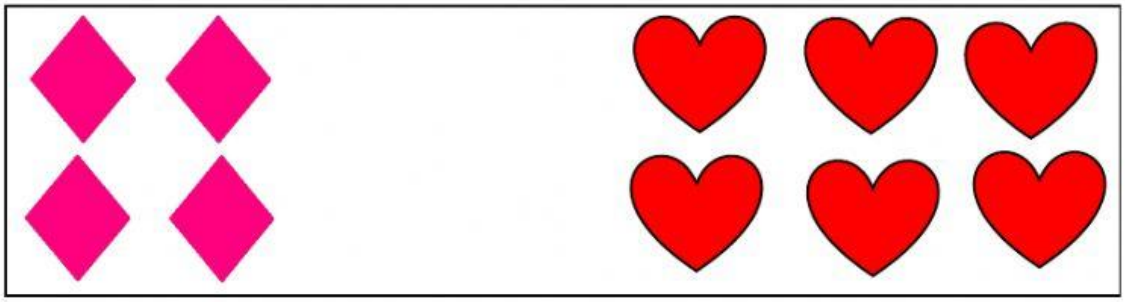

Directions: Count the objects in each box. Encircle the group that has **more.**