GRUPOS DE CUATRO ELEMENTOS Ejercicio Nro. 1

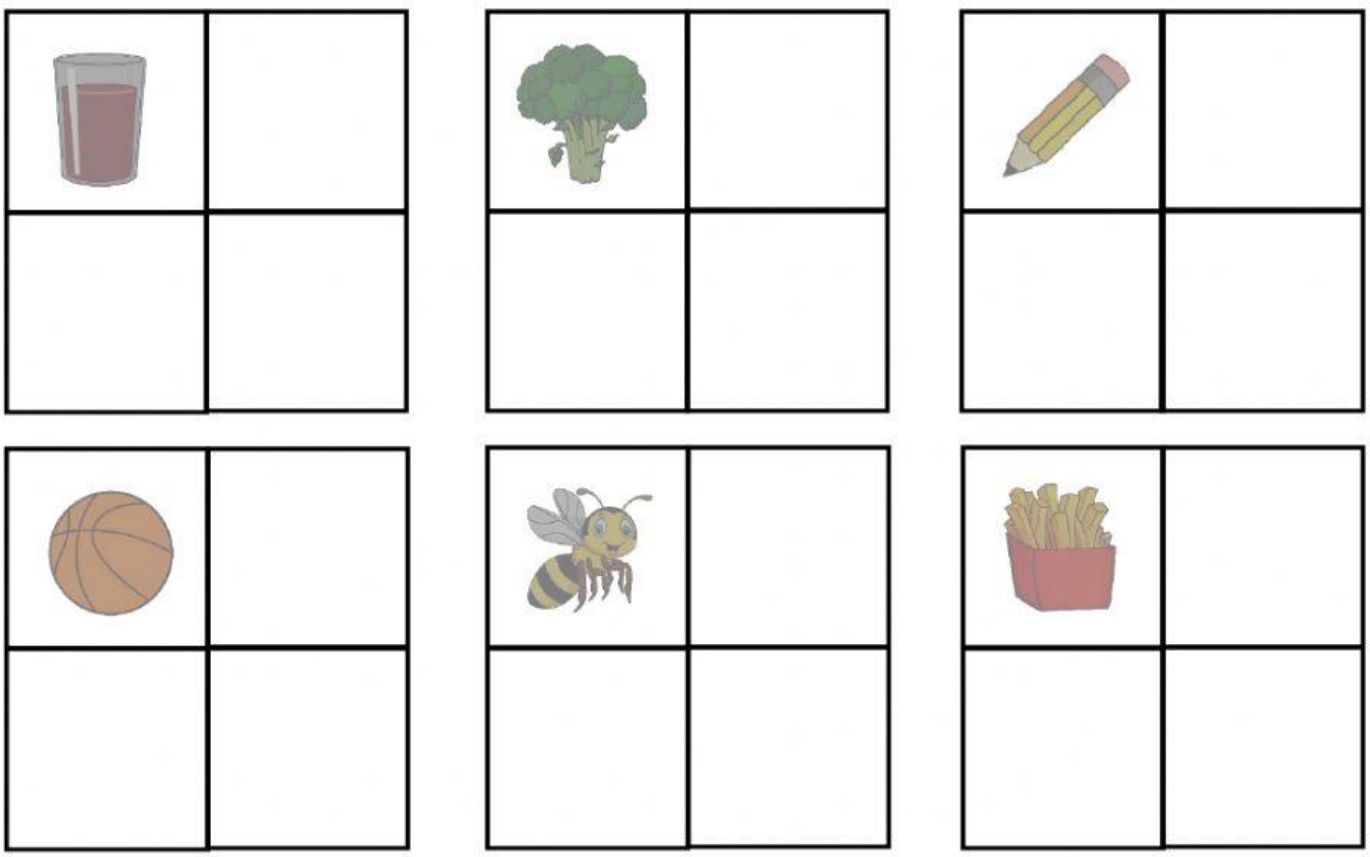

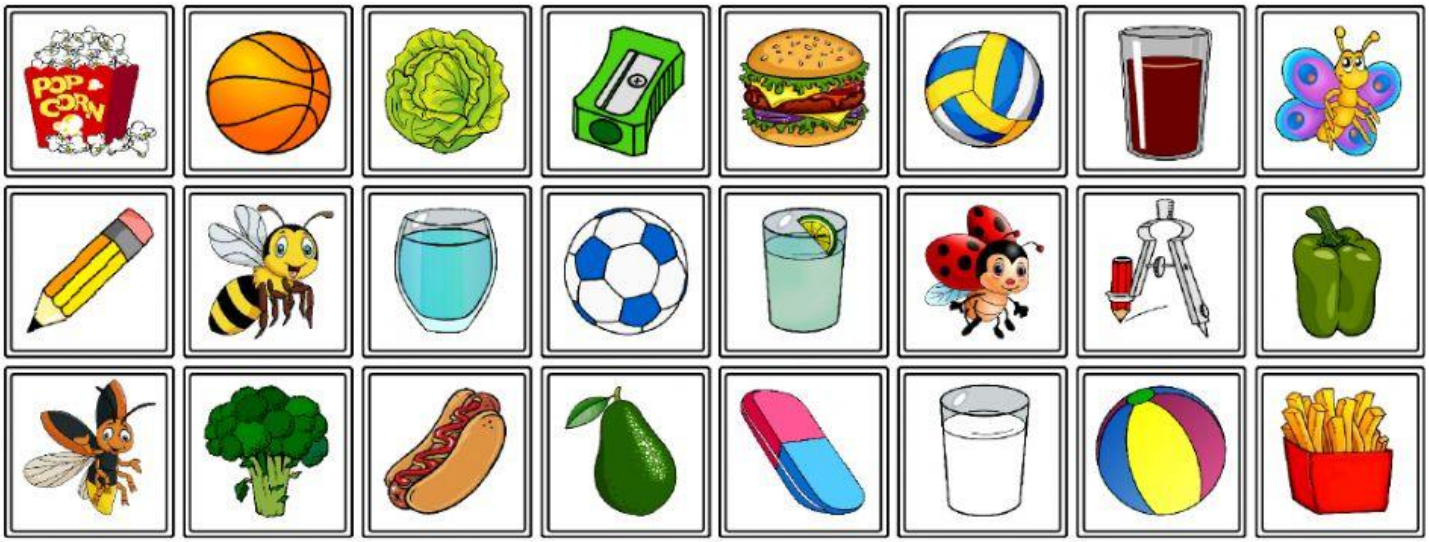

Forma grupos de cuatro elementos que pertenecen a una misma especie.

JUAN MARCA TAPIA

LIVEWORKSHEETS

GRUPOS DE CUATRO ELEMENTOS Ejercicio Nro. 2

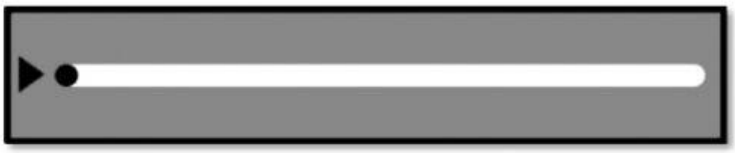

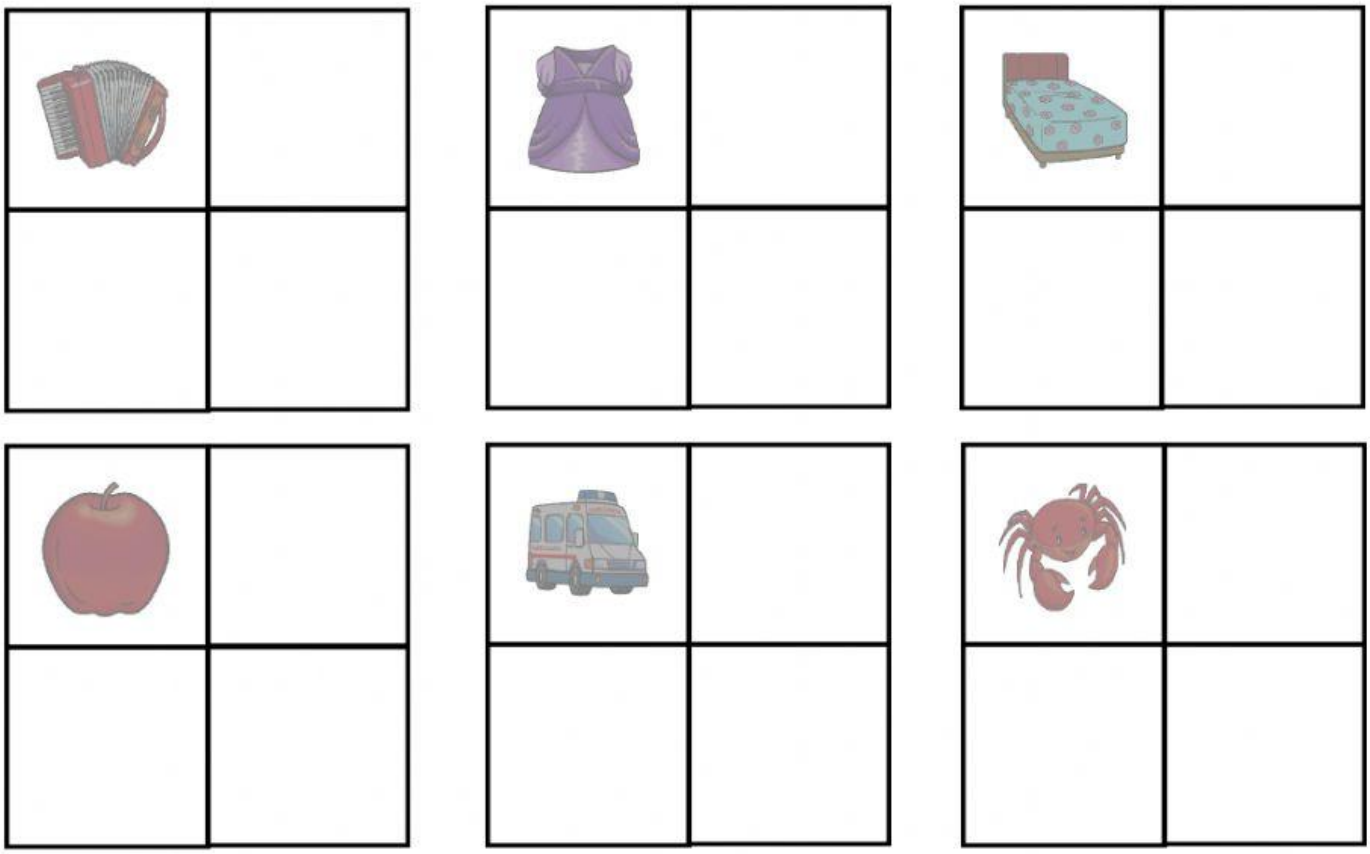

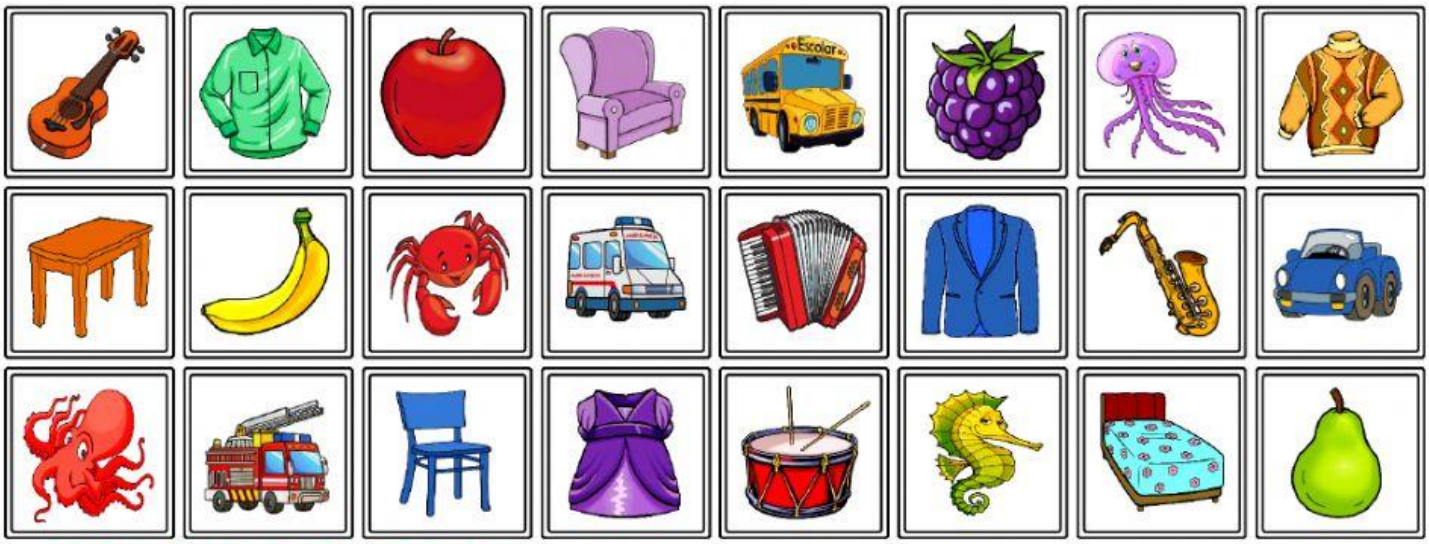

Forma grupos de cuatro elementos que pertenecen a una misma especie.

JUAN MARCA TAPIA

LIVEWORKSHEETS