MATH QUIZ

1.

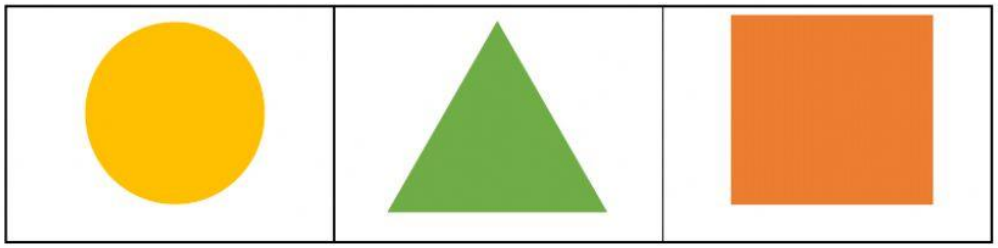

Which shape is a square?

2.

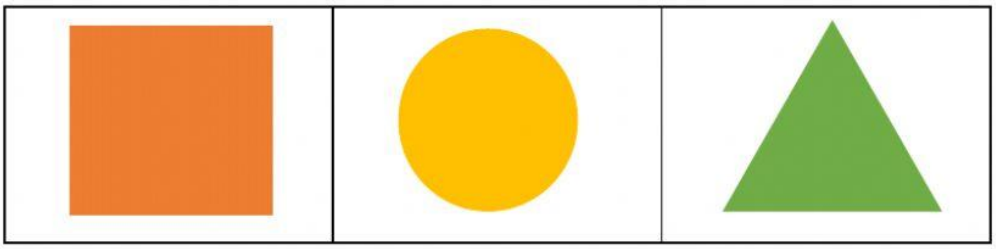

Which shape is a circle?

3.

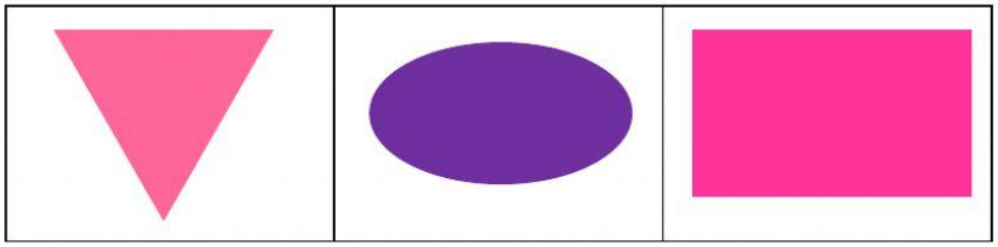

Which one is a pink triangle?

4.

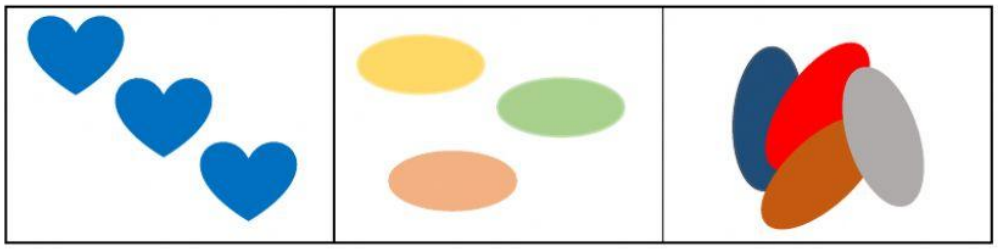

Which option has three ovals?

5.

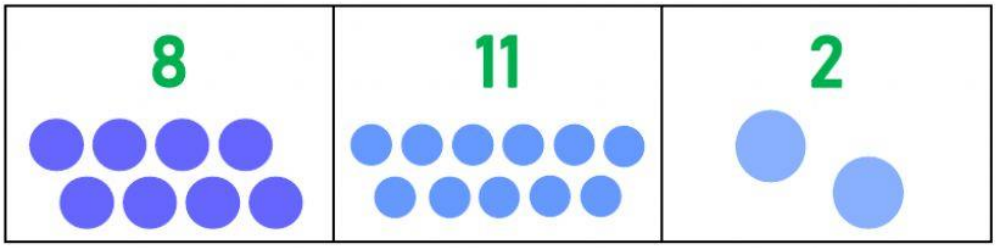

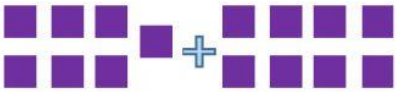

Which number is the smallest?

6. What is 7 + 8 ?

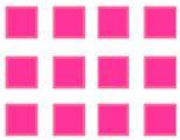 12	15	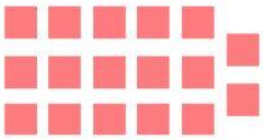 17

7. Which option has more shapes?

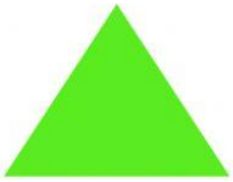	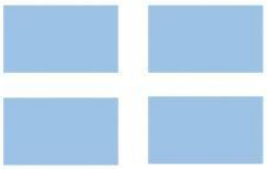	

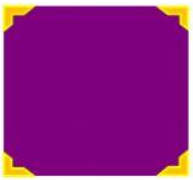

8.

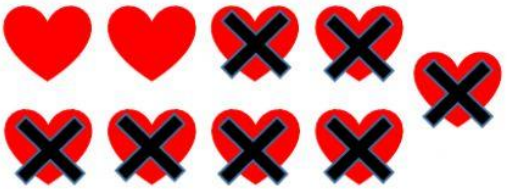

How many corners does a square have?

4	3	2

9. What is 9 - 7 ?

2	4	1

20 19 18 17 16 15 ... ?

10.

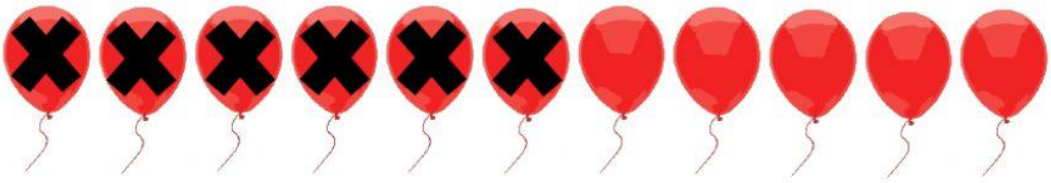

What comes next?

16	14	12

11.

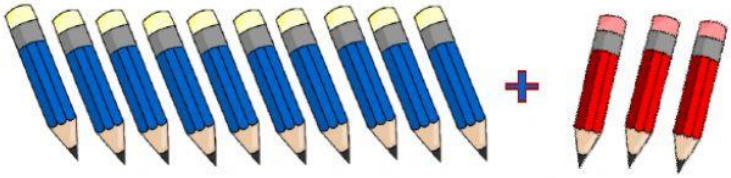

I have 11 balloons. Chris takes 6.
How many balloons do I have left?

7	5	3

12. Julie has 10 blue pencils and 3 red pencils.
How many pencils does she have?

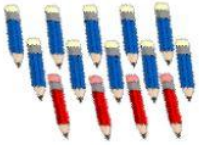 14	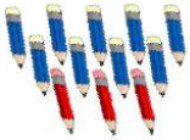 13	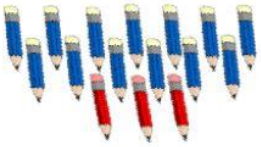 16

13.

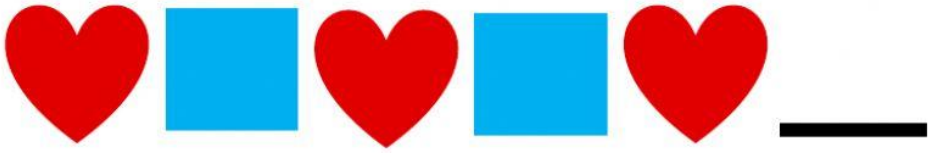

Which one is number twelve?

6	20	12

14.

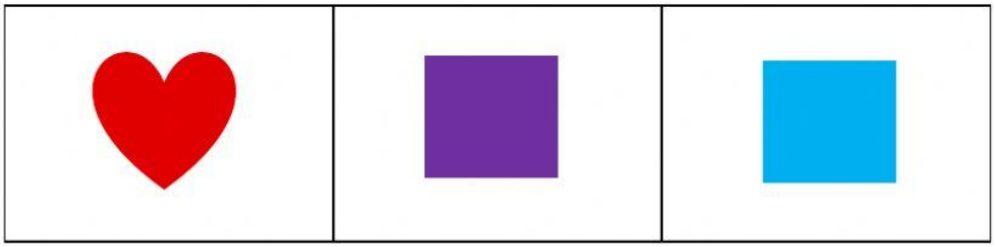

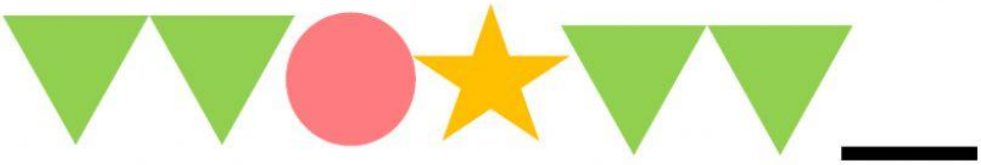

What comes next?

15.

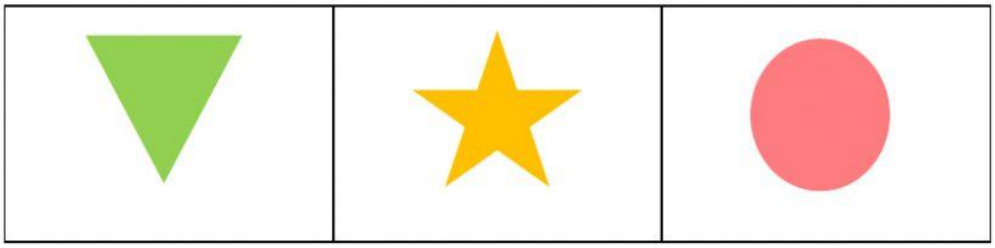

What comes next?