Music and Maths

Your task is to write the correct answer under each equation

1

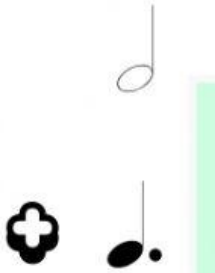

3'5❤

2

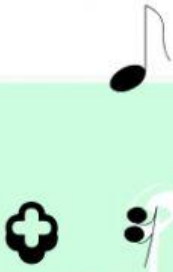

3

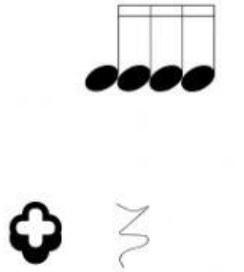

4

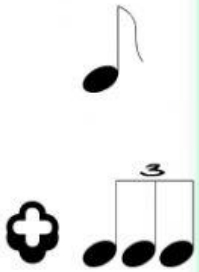

5

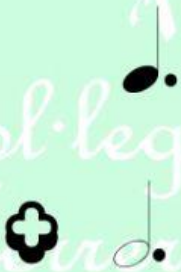

6

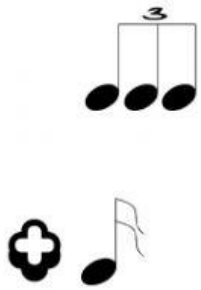

Col·legi Horeb

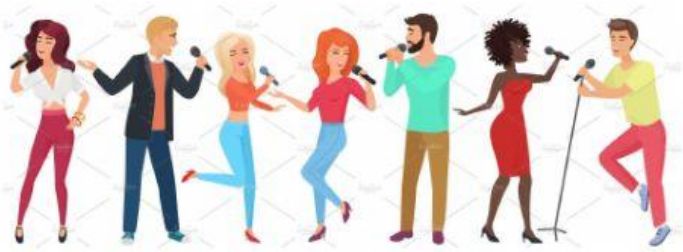