Music and Maths

Your task is to write the correct answer under each equation

1

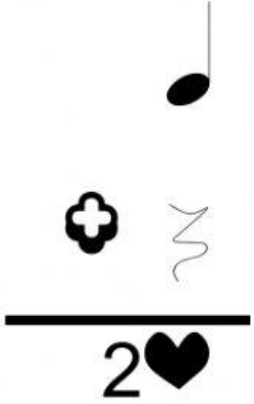

2

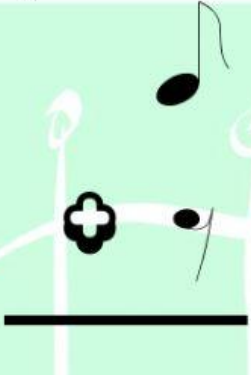

3

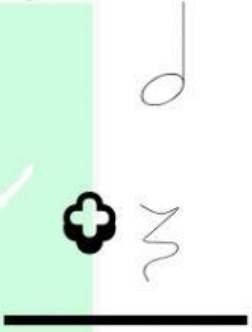

4

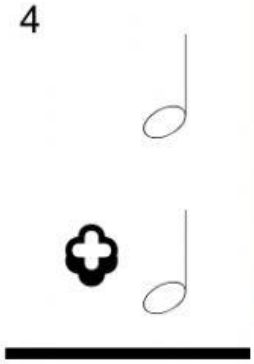

5

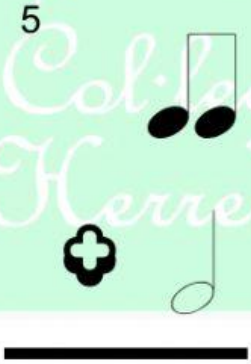

6

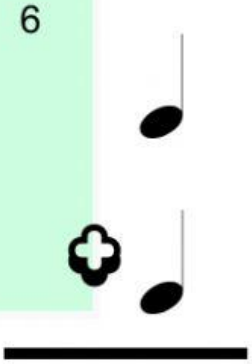

Colegi Herrero

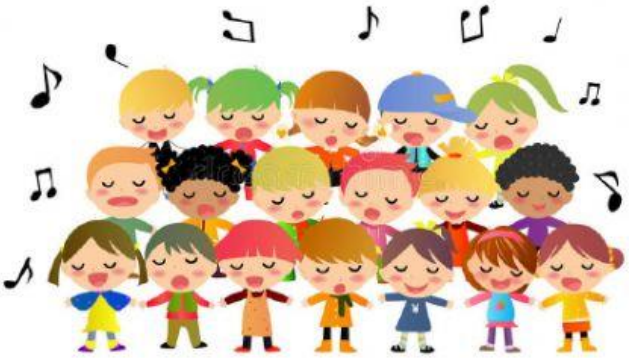