Music and Maths

Your task is to write the correct answer under each equation

1 2 3

2♥

4 5 6

Col·legi Herrero

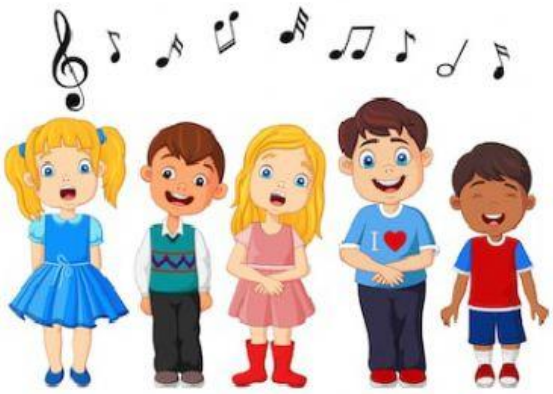