Symbol Sums 1

The total of the symbols in each row are given. Use the total of each row to find the value of each symbol.

♣	♠	♠	♣	18
♦	♥	♥	♦	18
♠	♥	♦	♣	18
♦	♦	♥	♦	21
21	16	16	22	

♥ =

♦ =

♣ =

♠ =

LIVEWORKSHEETS