COMPARACION DE NUMEROS

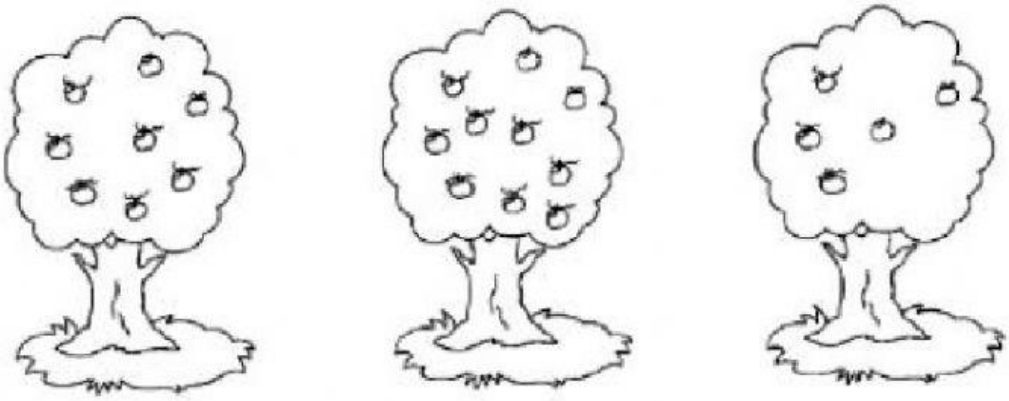

Cuenta las manzanas y escribe el número.

¿Dónde hay más? Señala el árbol con **mayor** número de manzanas.

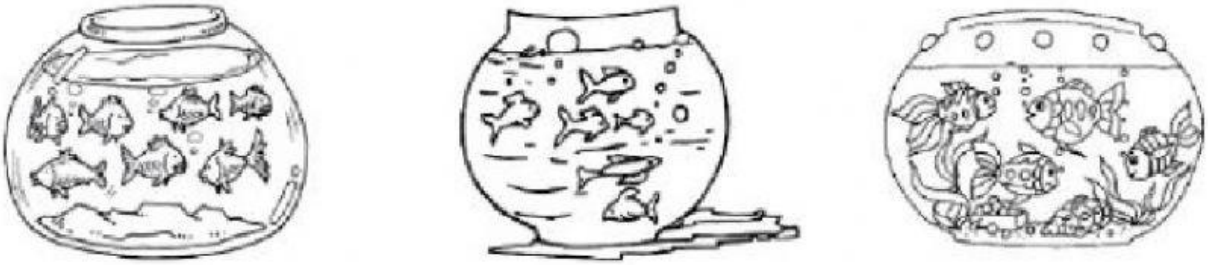

Cuenta los peces y escribe el número.

¿Dónde hay menos? Señala la pecera con **menor** número de peces.

LIVEWORKSHEETS

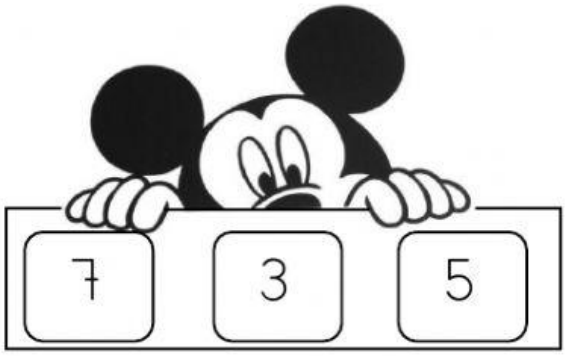

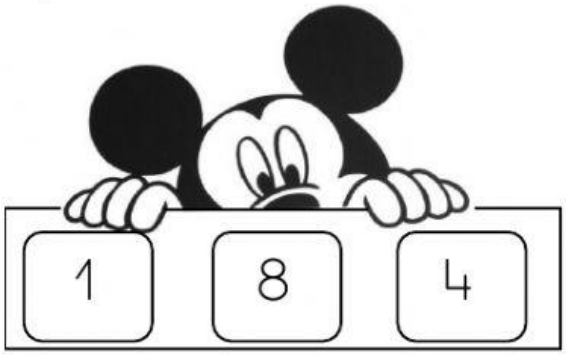

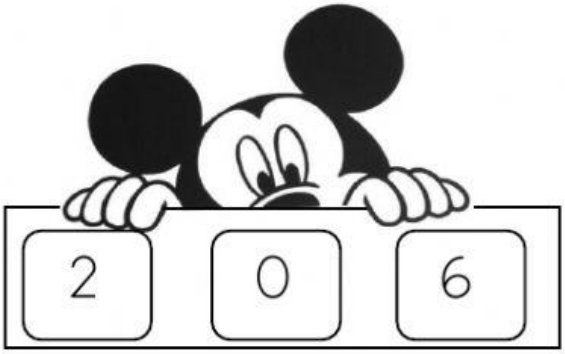

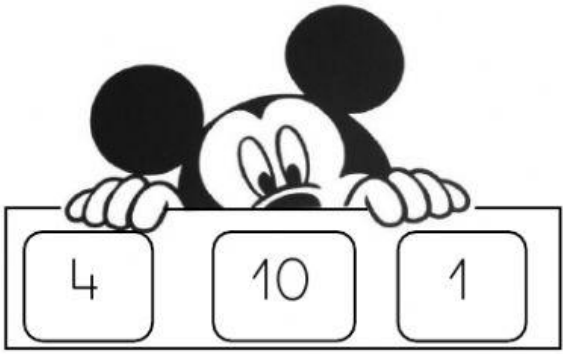

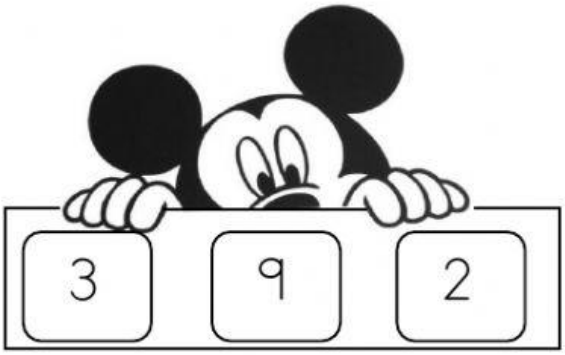

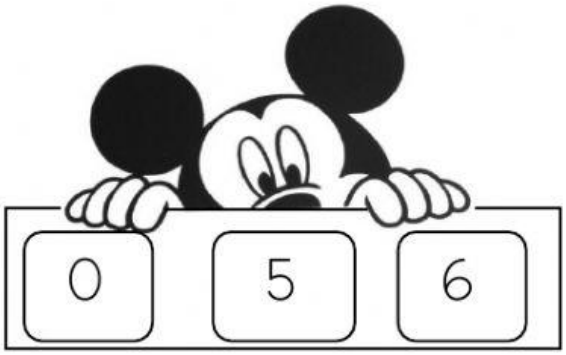

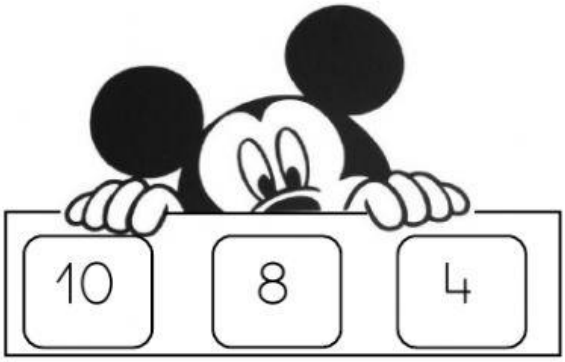

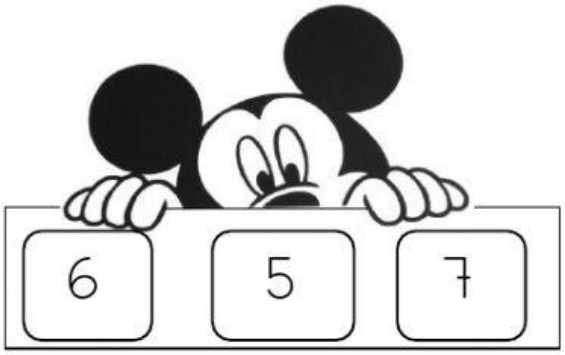

Señala el número **mayor** en cada uno de los grupos

LIVEWORKSHEETS

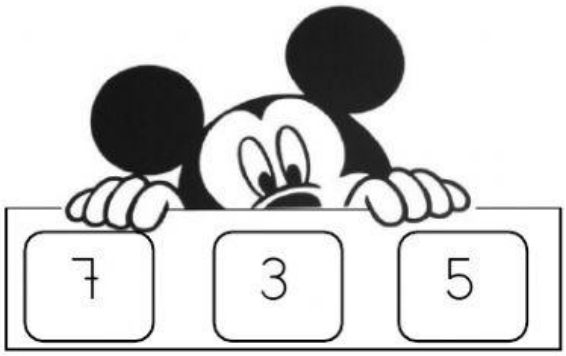

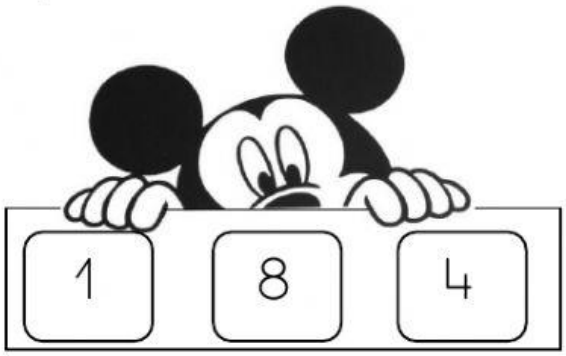

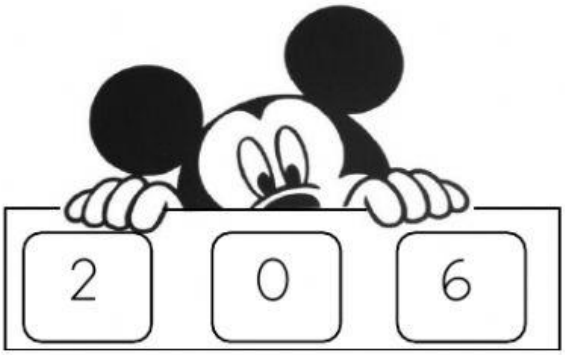

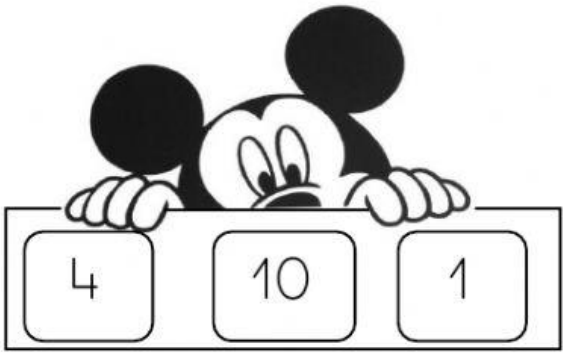

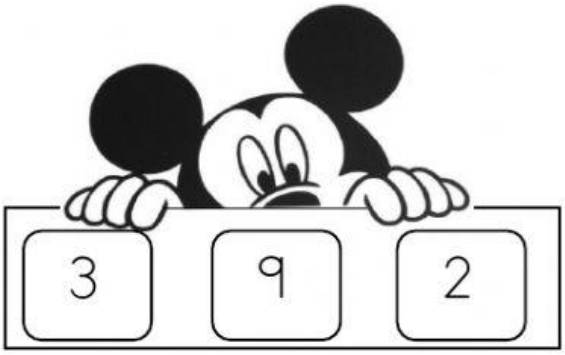

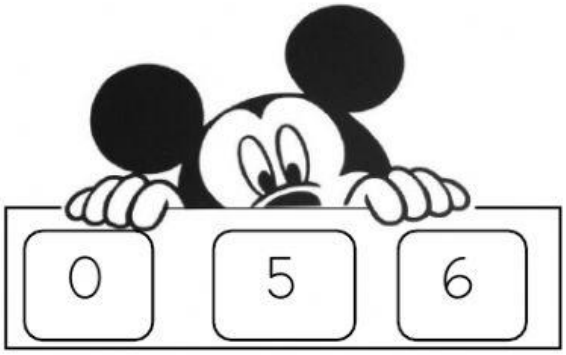

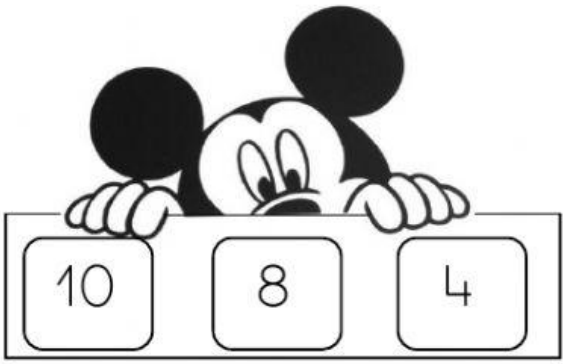

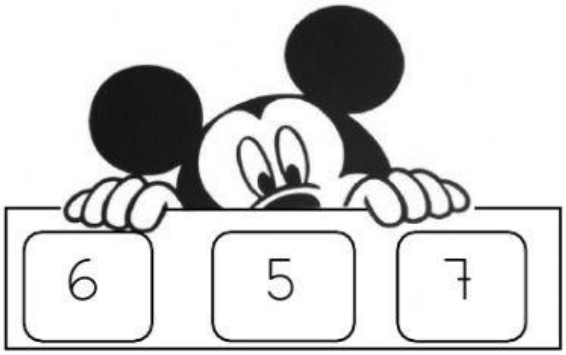

Señala el número **menor** en cada uno de los grupos

LIVEWORKSHEETS

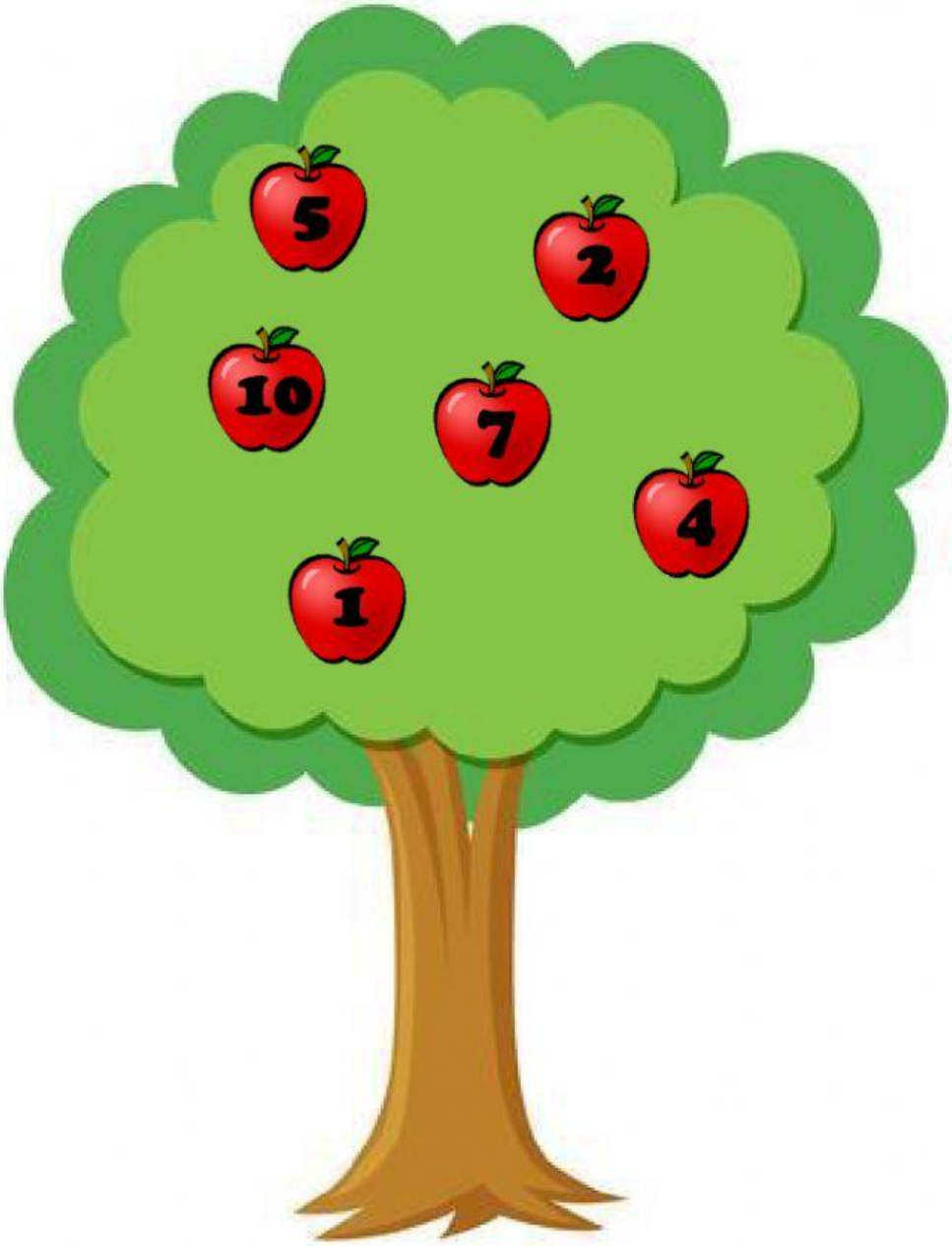

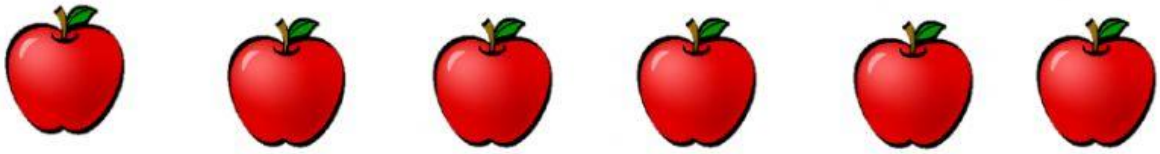

Ordena los números de las manzanas de

mayor a menor

LIVEWORKSHEETS