	UNIT EXAM				Code RE-OEV-009
	I	II	III	IV	Date:
				X	Page 1

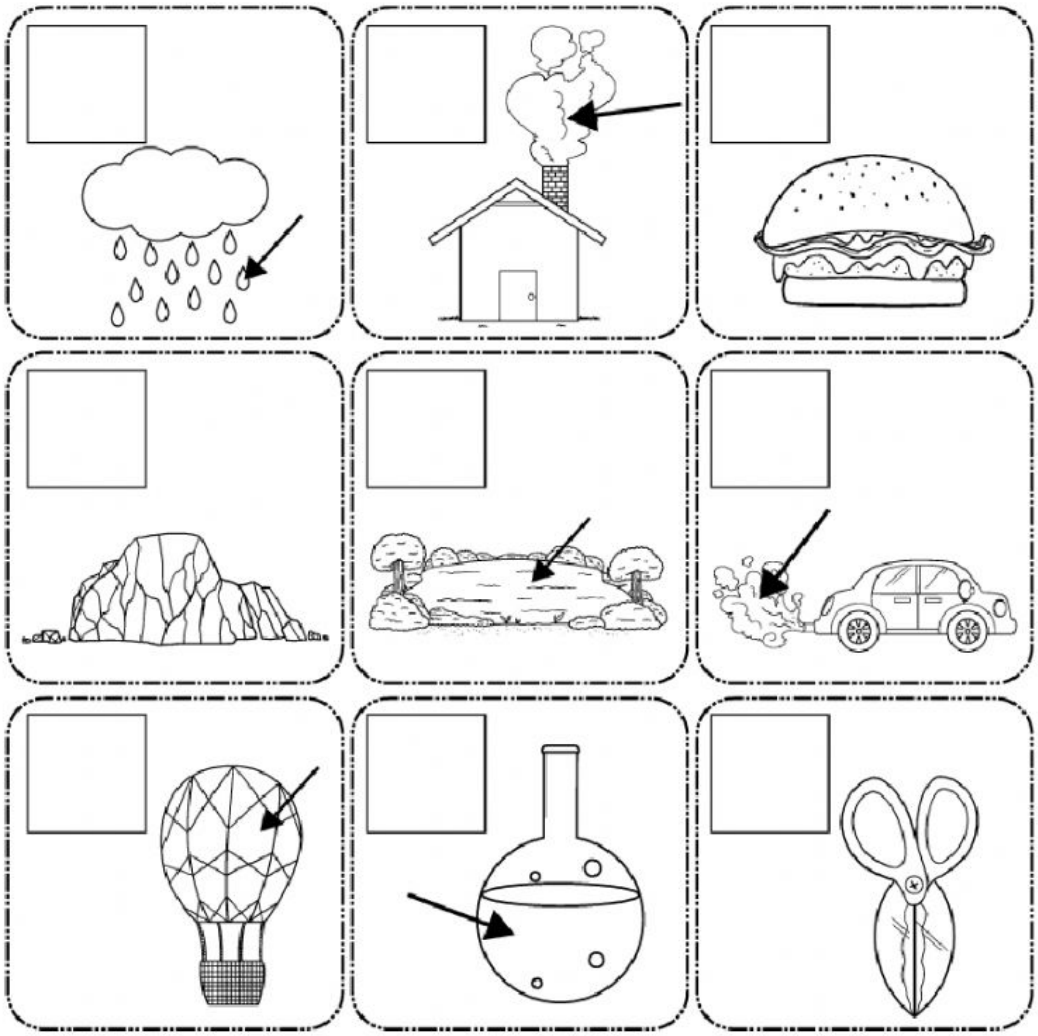

Series I

Instructions: Each picture shows a solid, liquid or gas. Write L for liquid, S for solid and G for gas inside the correct squares.

LIVEWORKSHEETS

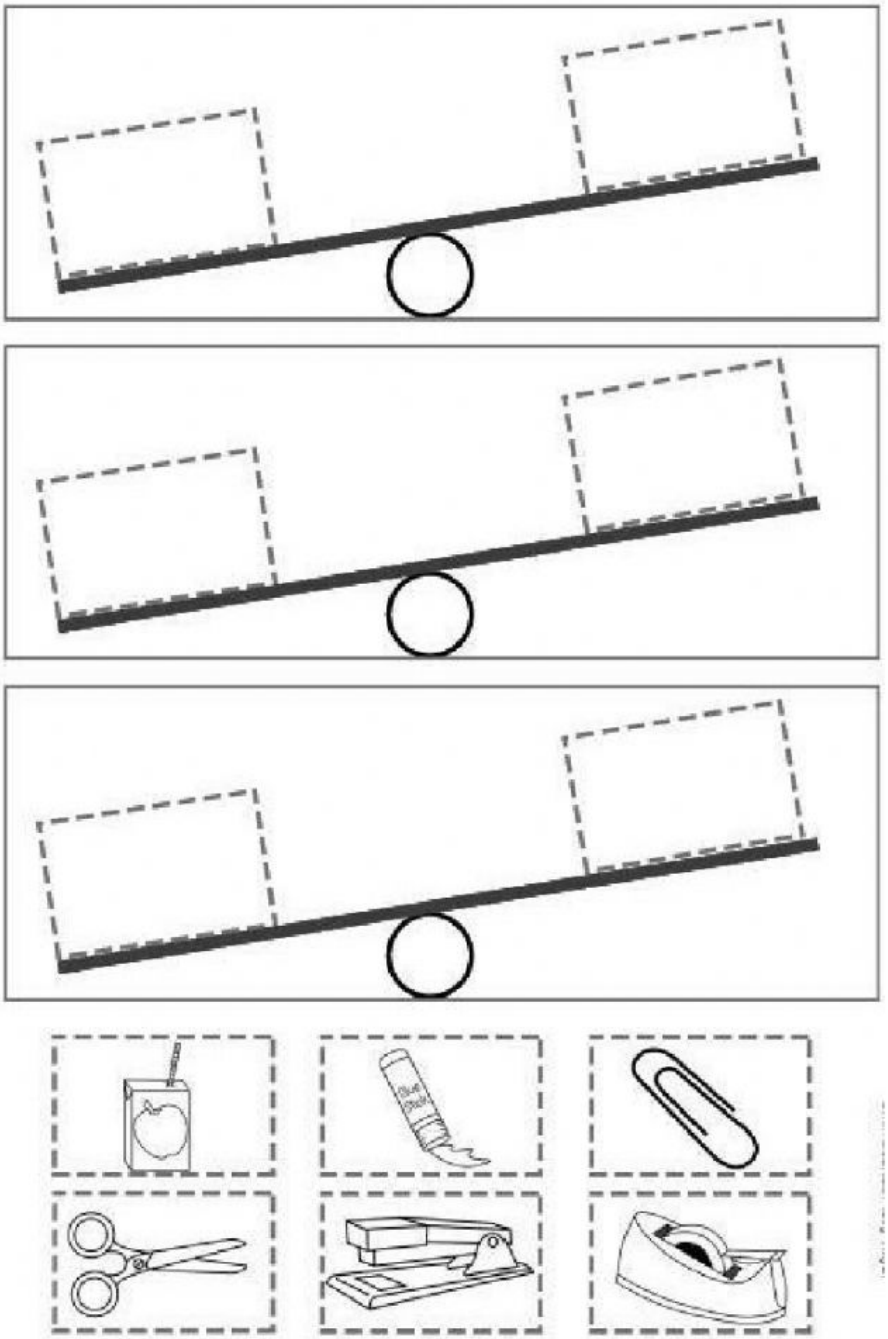

Series II

Instructions: Put the object in the correct spot.

LIVEWORKSHEETS

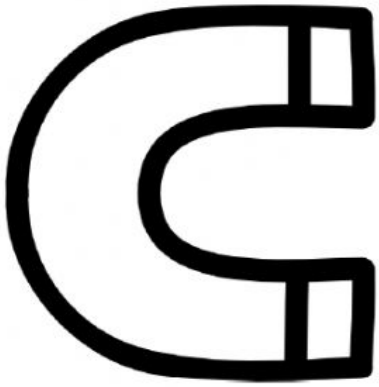

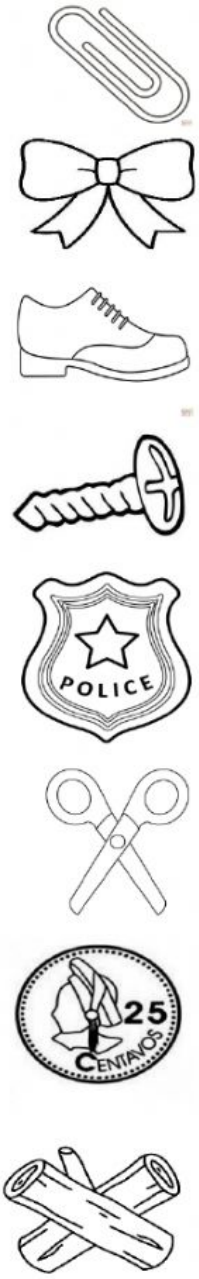

Series III

Instructions: Match the pictures that have magnetism to the magnet.

LIVEWORKSHEETS

Series IV

Instructions: Write the correct name to each force.

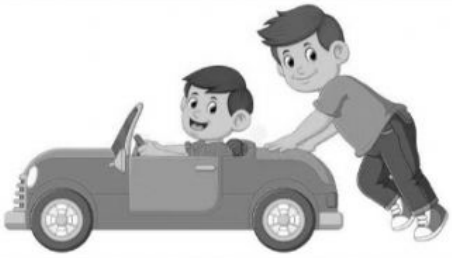	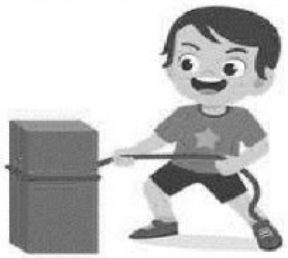

LIVEWORKSHEETS