5.1 Sumber Tenaga Elektrik

A Namakan sumber tenaga elektrik di bawah. TP 2

Sel kering	Jana kuasa hidroelektrik	Sel suria
Akumulator	Dinamo	Penjana

1.

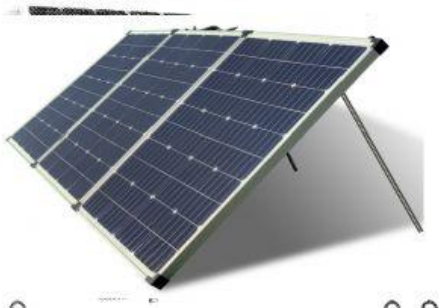

2.

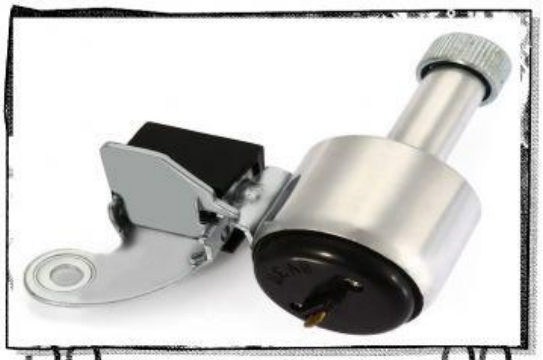

3.

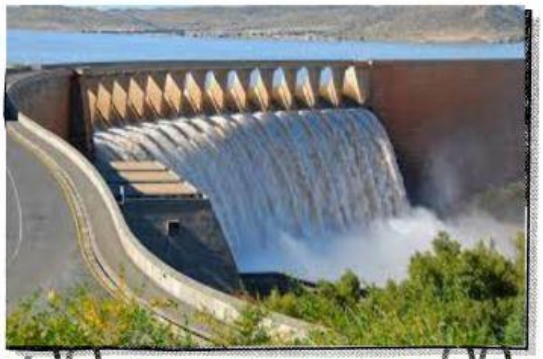

4.

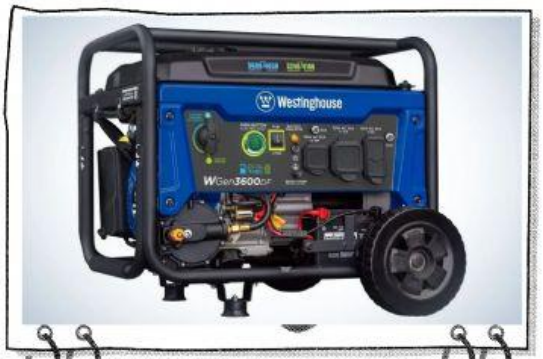

5.

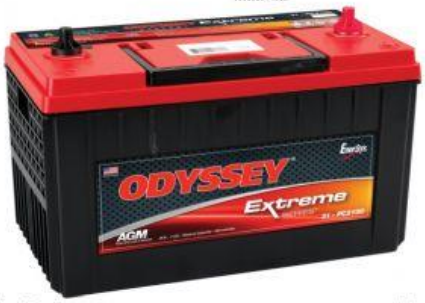

6.

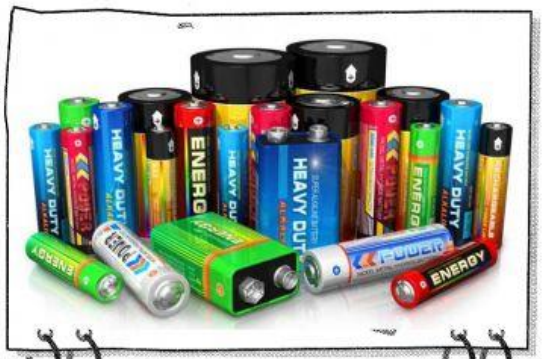

LIVEWORKSHEETS