LITTLE LEADERS
ESTD 2022
-Becoming one of the Greats

Little Leaders Tutoring Services

Name: _____ Date: _____

Standard One

Mathematics

Read ALL instructions carefully. You are to do ALL questions on this paper. Remember to CHECK OVER your work when finished.

Try your best and good luck.

No.	Test Questions
20.	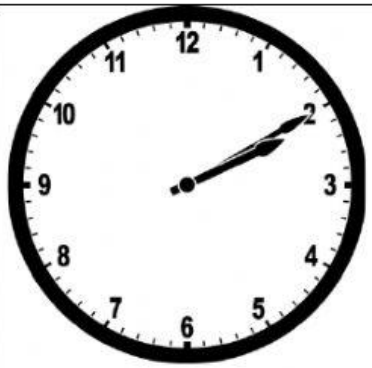 Write the correct time on each of the clocks. _____: _____pm

LIVEWORKSHEETS

	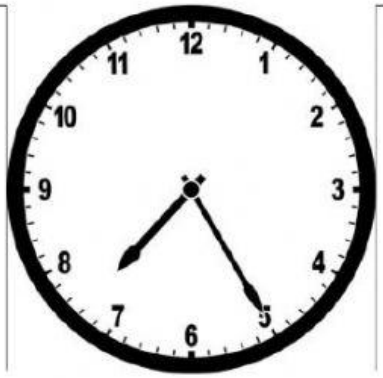 _____: _____pm
21.	Paw Patrol started at 8 o' clock. It took 30 minutes to finish. What time did Paw Patrol finish? Draw your answer on the clock below. 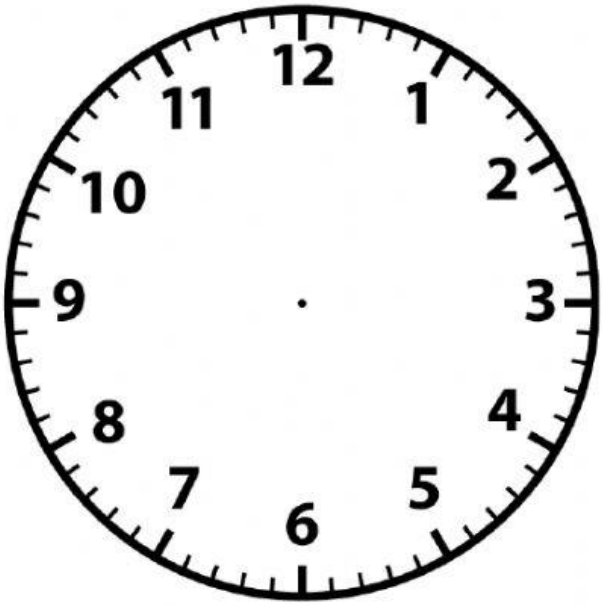
22.	Count the number of shapes and draw a tally for each one then write the total number.

LIVEWORKSHEETS

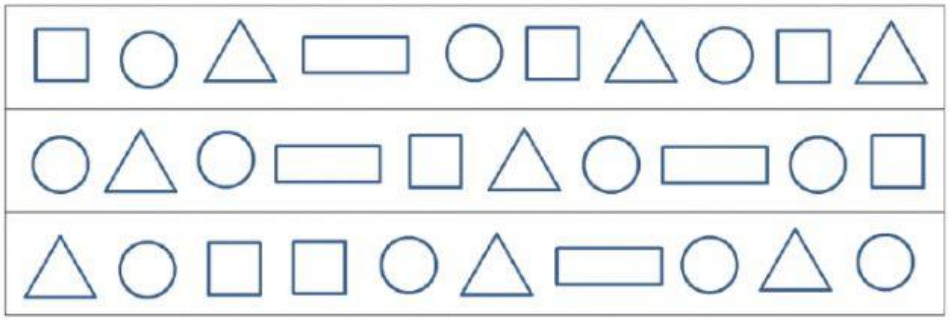

Shape	Tally Mark	Number
□		
△		
○		
▭		

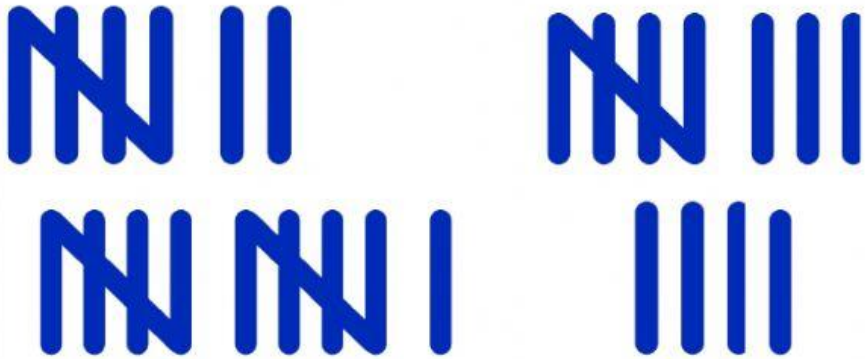

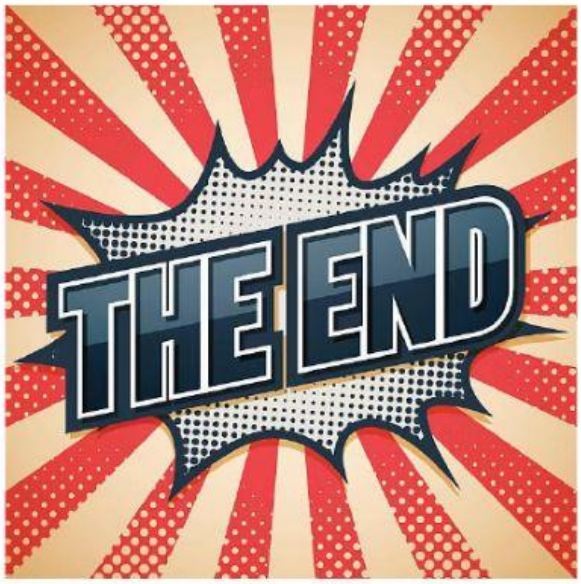

a) The shape with the most number is _____.

LIVEWORKSHEETS

	b) What is the total number of shapes? _____

LIVEWORKSHEETS