ΤΑΙΡΙΑΞΕ ΤΙΣ ΩΡΕΣ ΜΕ ΤΟ ΣΩΣΤΟ ΡΟΛΟΙ

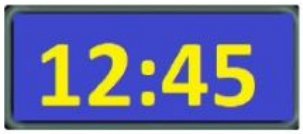	
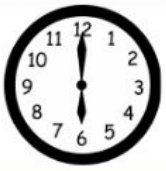	
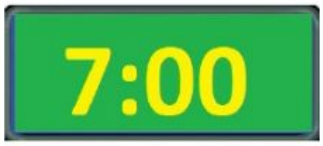	
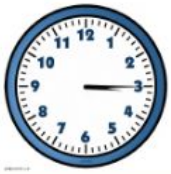	
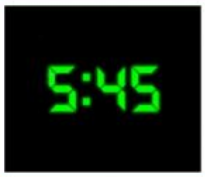	

It's a quarter to six	It's a quarter to one	It's a quarter past three	It's seven o'clock	It's six o'clock

ΔΙΑΛΕΞΕ ΤΗ ΣΩΣΤΗ ΩΡΑ

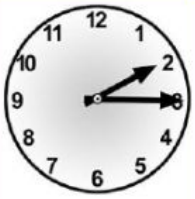	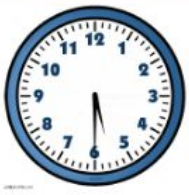	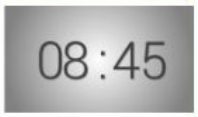	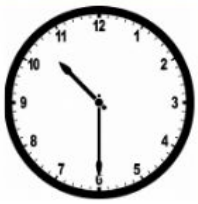	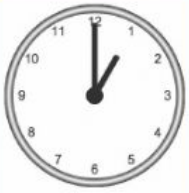
It's a quarter past three	It's half past five	It's a quarter to nine	It's half past six	It's one o'clock
It's a quarter past two	It's half past six	It's a quarter past nine	It's half past ten	It's twelve o'clock