Codeyoung

Advanced_Grade-6_Geometry

Polyhedrons, Pyramids, and Prisms

Tick the correct box to describe the number of faces.

	Shape	Question	0	1	2	3	>3
1)	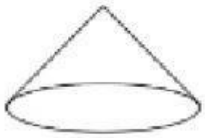	How many faces are circles?					
2)	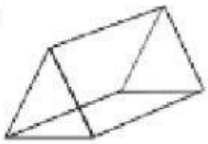	How many faces are triangles?					
3)	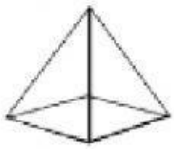	How many faces are squares?					
4)	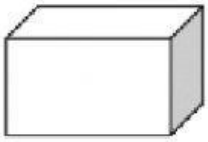	How many faces are triangles?					
5)	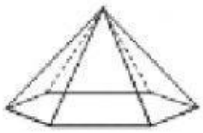	How many faces are triangles?					
6)	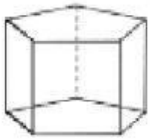	How many faces are pentagons?					
7)	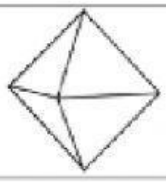	How many faces are triangles?					

LIVEWORKSHEETS