4.

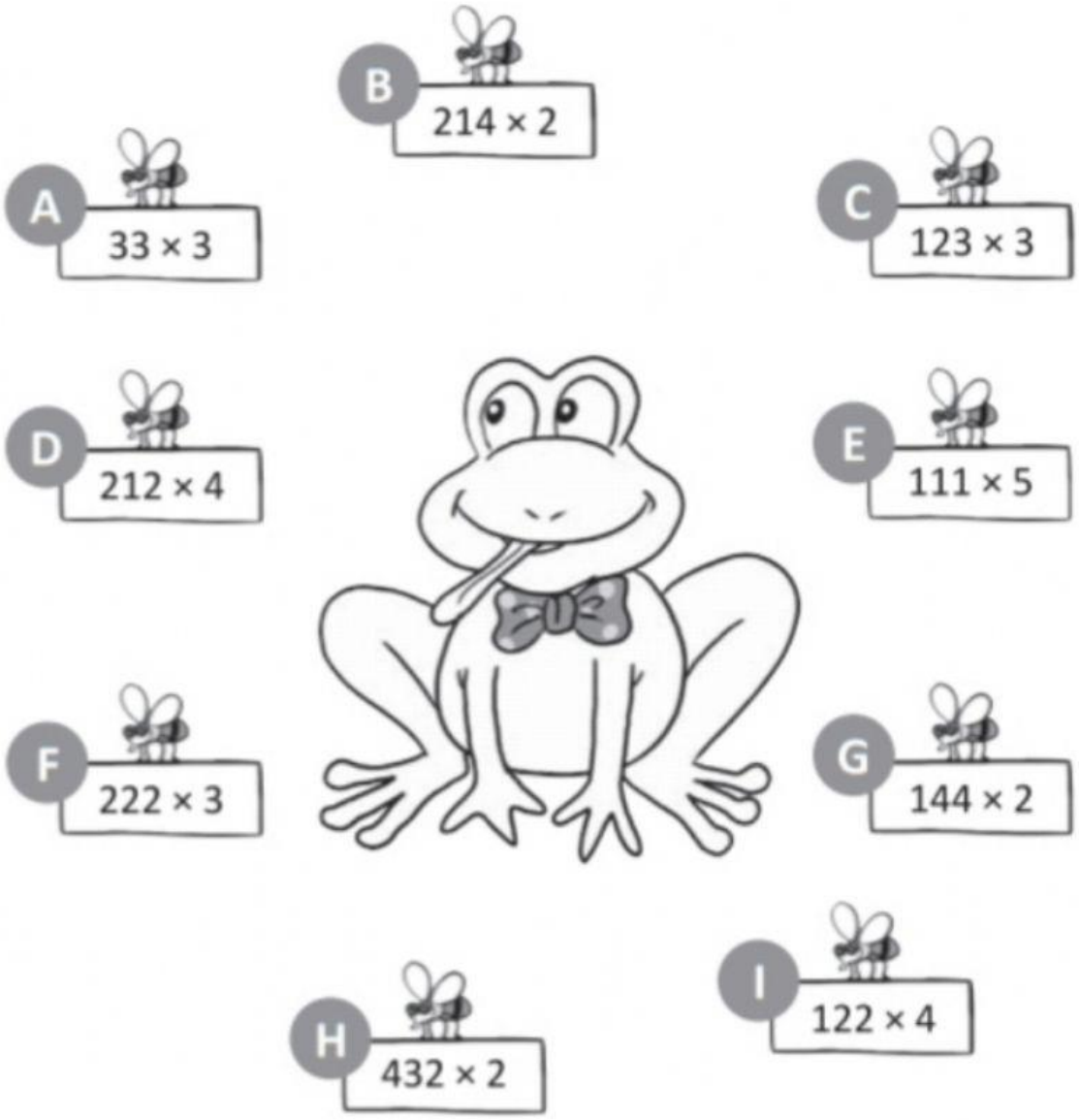

The frog can only eat flies that carry a product that is greater than 400. Which flies can the frog eat?

The frog can eat _____.

LIVEWORKSHEETS