TIPOS DE TRIANGULOS

1-

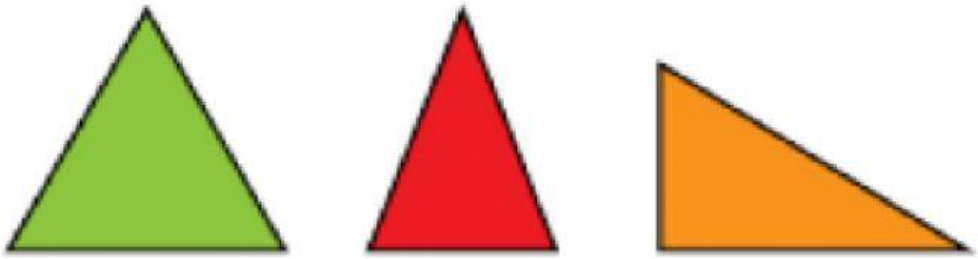

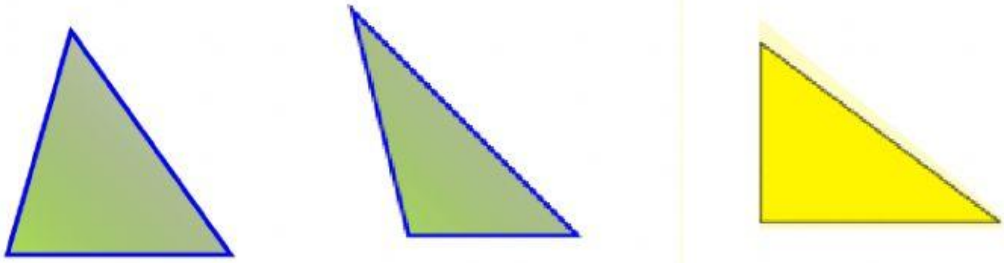

Escribe el nombre de cada triangulo.

2-

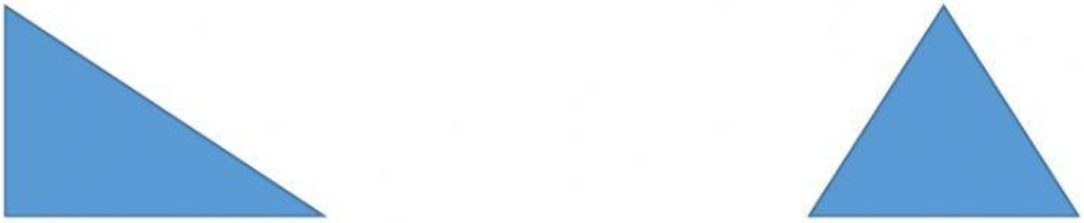

Cuenta los lados de los triángulos.

LIVEWORKSHEETS