Identify the following given pair of lines as **parallel, perpendicular** or **intersecting.**

1. 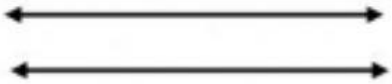

2. 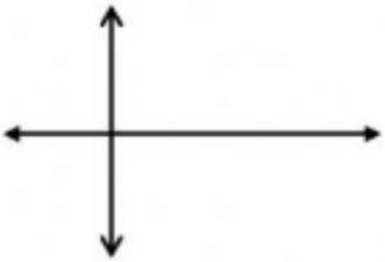

3. 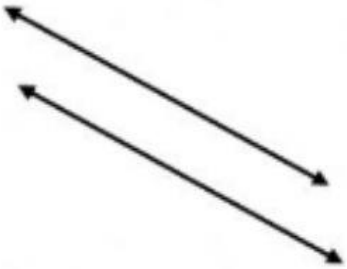

4. 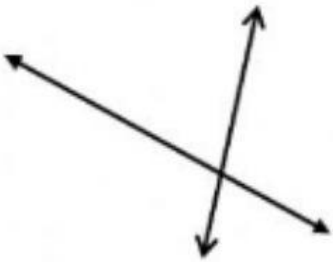

5. 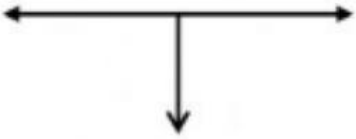

LIVEWORKSHEETS