O dinheiro

Quanto está em cada carteira?

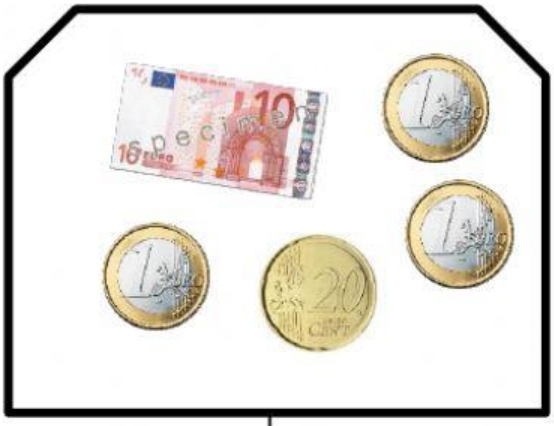

€

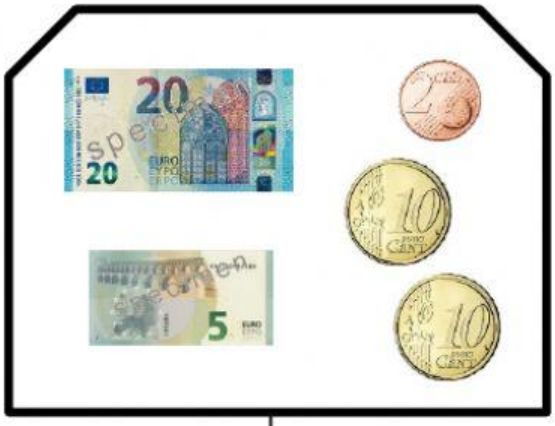

€

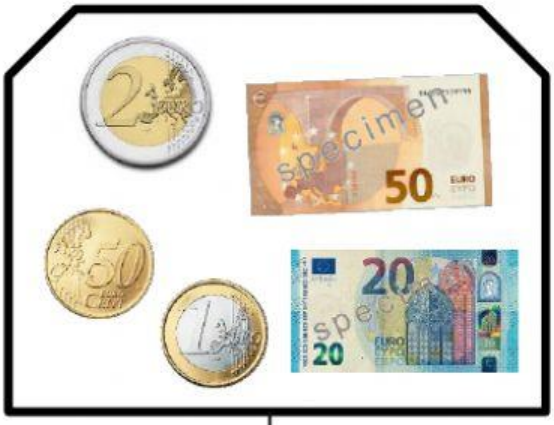

€

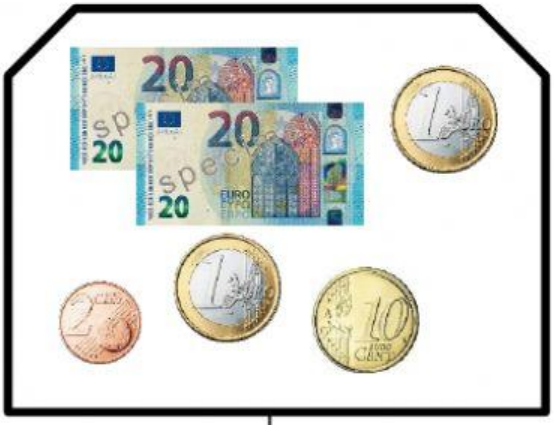

€

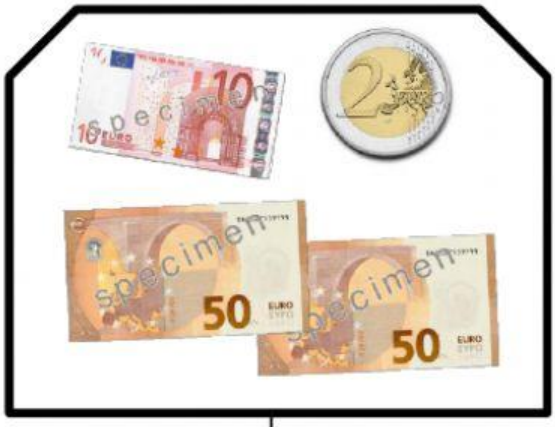

€

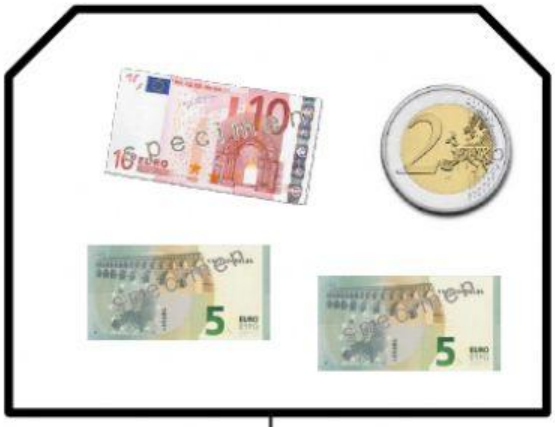

€

LIVEWORKSHEETS

LIVEWORKSHEETS

O dinheiro II

Quanto está em cada carteira?

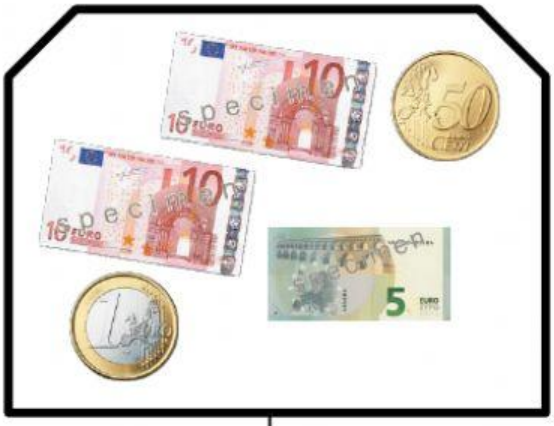

€

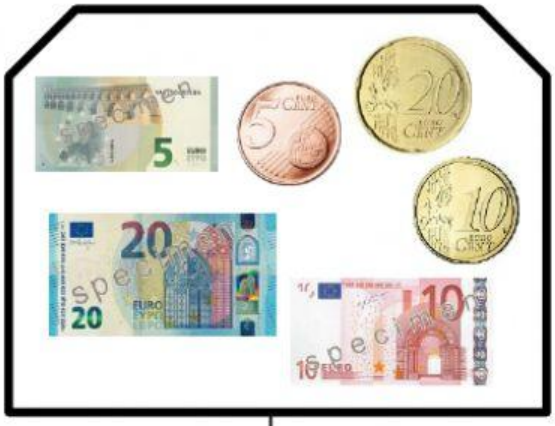

€

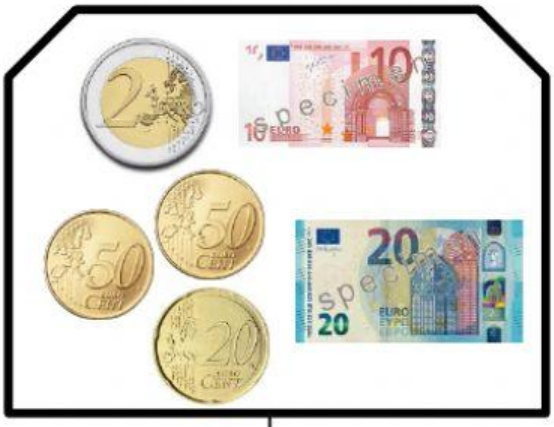

€

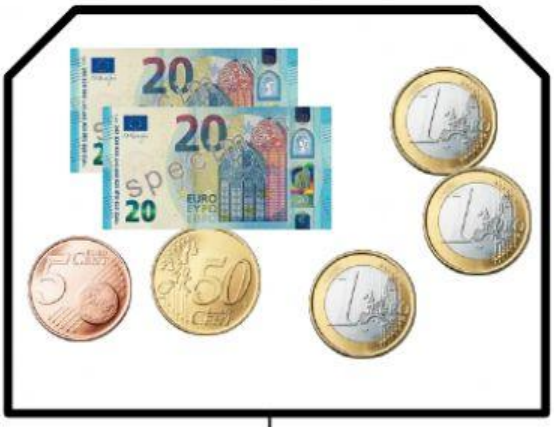

€

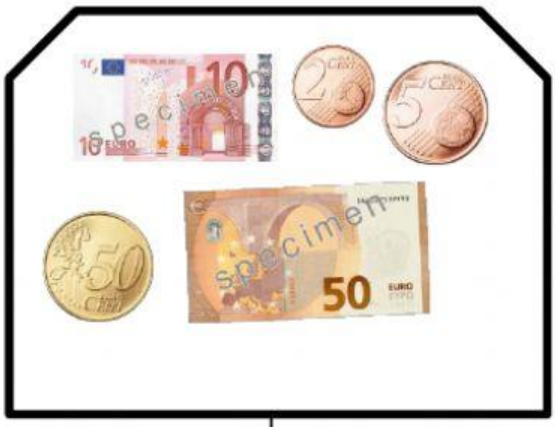

€

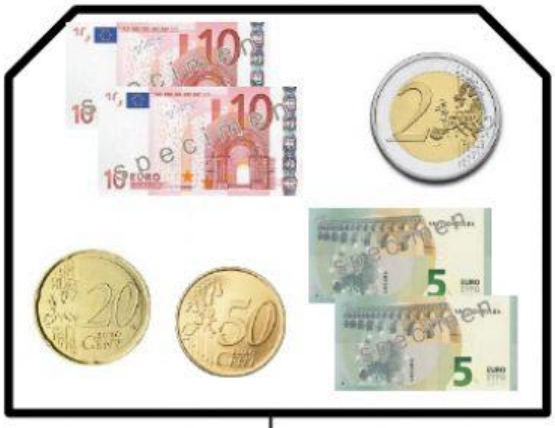

€

LIVEWORKSHEETS

LIVEWORKSHEETS